Based on Extra Question Pool
Third Public Release March 2016

Amateur Radio Extra Class License Class Syllabus

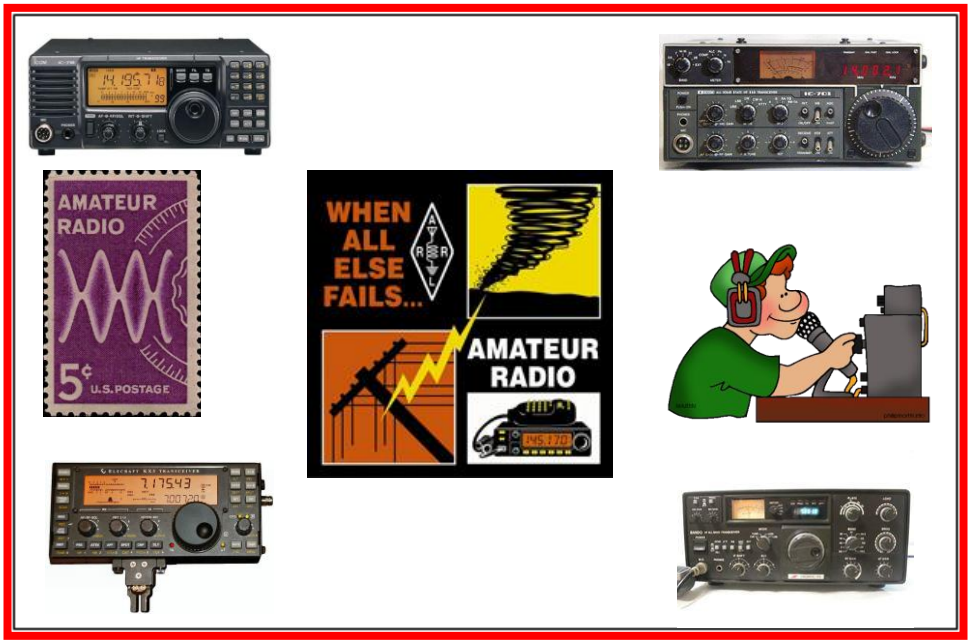

Based on July 1, 2016 to June 30, 2020 Question Pool
Jack Tiley AD7FO, Spokane Valley, WA

© Jack Tiley - July 2, 2016

Please email the Author at ad7fo@arrl.net before using this syllabus to insure you have the latest revision. The latest revision can be downloaded from the inland Empire VHF Club web page at www.vhfclub.org by clicking the training tab on the home page

Extra License Class Syllabus

Written by Jack Tiley AD7FO

All questions are shown exactly as they will appear in the License Test with only the correct answer shown **(in green bold text)**, which in the author's view makes it easier when you see the other choices in your exam to identify the correct answer. Question numbers have been included so you can go to the ARRL Extra Class License Manual, or the question pool itself at (**http://ncvec.org/page.php?id=364**), to see the additional choices in the exam for each question.

This material is based on the published 2016 Extra Class License question pool, effective July 1, 2016, with additional information added by the author ***(in bold italicized blue text).***

You do not need a copy of the current ARRL Extra Class License Manual. All of the questions that can be in the exam are contained in this syllabus. It is suggested you obtain a recent copy of the ARRL Handbook which will serve as a useful as a reference to help you understand the technical areas covered in this syllabus and for Ham Radio in general. You do not need the latest edition of the ARRL Handbook, any edition within the past 5-8 years is sufficient as the technical content changes very little.

Many of the illustrations used in this syllabus were copied from the ARRL Handbook CD-ROM, or scanned from the license manual with permission from the copyright owner (ARRL) , as well as other public sites on the web. This document has been written to assist students and instructors and may be distributed freely as long as no charge for the material is made (except for reproduction costs associated with delivering paper copies or electronic copies on CD-ROM's) and this note of copyright permission is not removed.

The electronic file of this syllabus is too large to be e-mailed so an alternate form of distribution such as color printed paper copies, CD-ROM, thumb drive or web posting will be required It is recommended if this Syllabus is posted on another web site that you link that site to the Inland Empire VHF club web site at www.vhfclub.org which will always have the latest revision.

While every effort was made to insure the accuracy of the material herein, this material was prepared by an ordinary human being and it is likely that a few typographical, spelling or other errors remain. The author can be contacted at ad7fo@arrl.net. Corrections are always welcome and appreciated.

Additional information and resources to help you study for the Extra Class License can be found on the ARRL web site (www.arrl.org). This site has articles and resources for reference materials on all aspects of the exam questions and Amateur Radio in general.

Authors class requirements when he is teaching an Extra License Class.

1. Each student should have a color printed copy of this Extra License syllabus to study from and to bring to class. The instructor will be teaching from the syllabus during the class. All the possible questions that could be in the exam are covered in this syllabus.

This Extra Class syllabus in addition to the General and Technician syllabuses may also be down loaded from the Inland Empire VHF Club web site www.vhfclub.org under the Training link on the home page.

2. A printed and bound copy of this syllabus can be purchased from The Spokane WA UPS Store located at 2910 East 57th Avenue #5, Spokane, WA 99223 Phone (509) 448-6368 (ask Richard- KE7DQC) for around $15. These can be picked up at the store or can be ordered and shipped to a student's home address.

3. Students will need a basic scientific calculator that they are familiar with operating that is capable of normal math functions plus square roots, trigonometry and Base 10 Log functions (all basic scientific calculators have these functions). Scientific calculators are available from office supply stores for around $15 if you do not already have one. The Texas Instrument 30 Series calculators meet these requirements. It is recommended you do not purchase a programmable calculator for this as it may not be allowed in the test session. **Cell phone calculators are never allowed in test sessions**.

4. Students need a desire to learn and to ask questions if they do not understand something that is being taught.

5. To obtain the Extra License upgrade students must have taken and passed the Technician license exam (Element 2), and General License exam (Element 3) exams and pass the Extra Class License written exam (element 4)

- There are 50 questions on the Extra Cass License exam,
  - All questions are multiple choices (4 choices). You must obtain a passing score of 74% (37 correct answers).
  - Questions come from a published pool of questions (all possible questions are covered in this syllabus).
  - The number of possible questions for each topic area is fixed and shown for each question group in the syllabus.

6. There are a number of on-line practice sites with practice exams you can take with real exam questions for practice. Listed below are some sites where you can find practice exams:

http://aa9pw.com/radio/
http://www.eham.net/exams
http://www.qrz.com/hamtest
http://www.hamstudy.org
http://www.arrl.org/exam-practice
http://www.hamradionation.com
http://www.hamexam.org
http://www.hamradiolicenseexam.com

OBTAINING A COPY OF YOUR NEW OR CURRENT LICENSE

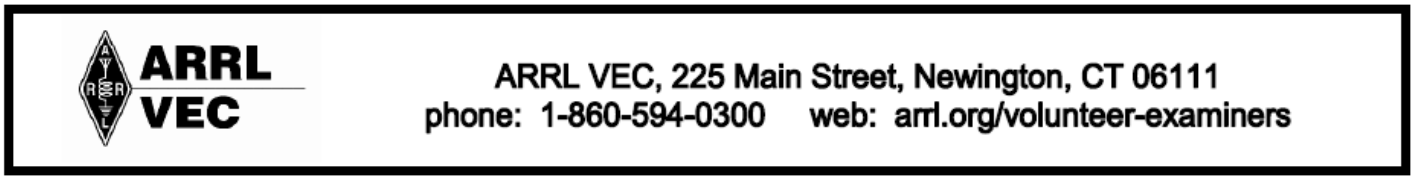

The FCC went paperless in February 2015. In order to streamline procedures and save money, the FCC stopped routinely printing and mailing licenses.

There are a number of ways a license holder can obtain an official copy of their license. The official license will display the FCC logo and the watermark "Official Copy" will be printed across each page of an official authorization from FCC.

1. Download and Print License: The licensee can log into the FCC ULS License Manager System **http://wireless.fcc.gov/uls/** with their FRN and password to 'Download the Electronic Authorization' of the official license. On the 'Download Authorizations' page the license holder will add their call sign to the 'Authorizations to Download' and then click download. The PDF of the license can be saved to a computer and printed later or the file can be opened and printed immediately.

2. Login and Set Paper Preferences: The licensee can log into the FCC ULS License Manager System **http://wireless.fcc.gov/uls/** with their FRN and password and choose 'Set Paper Authorization Preferences'. This option determines whether a user will receive paper authorizations (printed license and FRN information) from the FCC for future mailings.

On the 'Set Paper Authorization Preferences' page, the license holder would select either YES or NO and then click SAVE. By selecting YES, you will continue to receive paper authorizations printed and mailed by the FCC. By selecting NO, you will not receive authorizations printed and mailed from the FCC. This preference will affect all granted authorizations on this FRN.

3. Receive License via Email: When modifying, renewing or requesting a duplicate copy of the license, a licensee who already has an FCC Registration Number (FRN) and provides a valid e-mail address under "Applicant Information" while logged in to the ULS system will receive an official ULS-generated electronic authorization via e-mail.

The action of adding a valid e-mail address into the FCC system can also be performed by a VEC filing new, upgraded, modified or renewed licenses on behalf of applicants. All exam applicants should include a valid email address on their NCVEC 605 form, in order to receive their license electronically.

4. Contact FCC: Licensees may also contact FCC Support via the web, telephone or mail to request paper licenses. Please note that FCC stopped using distinctive paper stock to produce hard copy licenses and has been printing these on "standard, white recycled paper." The Bureau noted that the distinctive paper stock it had used was six times more expensive than the plain recycled paper it now uses.

An unofficial "reference copy" can always be printed from the FCC's ULS License database **http://wireless.fcc.gov/uls/**.

Licensees can also find these instructions on ARRL's Obtain a License Copy web page **www.arrl.org/obtain-license-copy.**

FCC Contact Information:

Mail: FCC -Attn: Amateur Manager, 1270 Fairfield Rd, Gettysburg, PA 17325

Web Support: **esupport.fcc.gov**

Telephone: 877-480-3201

About The Author

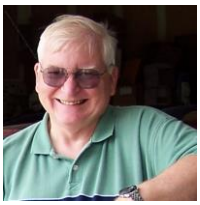

Education:

Electrical Engineering, Pennsylvania State University

Work Experience:

Hewlett Packard: Thirty four years filling various positions (retired in 2004)

RF Products Division in Spokane WA -1981 to 2004 - Regional Sales Support, Application Engineering, World Wide Sales Management, Systems Development and Product Management

Valley Forge PA - from 1969 until 1981 - Engineering Technical Support, Technical Customer Training and Field Sales Engineer

American Electronics Laboratories (AEL) in Colmar PA: Nine years working in and managing a Metrology (Calibration Standards) Laboratory responsible for maintaining test instruments and their calibration accuracy traceable to the National Bureau of Standards (***NBS)*** now the called National Institute of Standards and Technology ***(NIST***).

Jerrold Electronics: 2 years as a Technician in the thier R&D Laboratory in Hatboro PA working on Cable TV system products and RF test equipment.

Hobbies:

- Amateur Radio
- Test Equipment
- Electronics in general.

Amateur Radio Activities:

- Teaching amateur radio License classes with training materials the author has developed:
    - Technician (1 day class)
    - General (2 day class)
    - Extra (3 day class)
- Writing and presenting 30 to 60 minute technical talks on Amateur Radio topics for local clubs that are available for use by others (contact author for list of what is available). There are over twenty presentations currently available.
- Developed and presented a power point version class for the ARRL 4th Edition EMCOMM course. This class requires two 7 hour days and one 4 hour day followed with the ARRL EMCOM Exam. Contact the author for a copy.
- Author provides a radio and general purpose test table every year at the ARRL Washington state convention and Hamfest in Spokane WA for folks to test their radios and other electronic hamfest treasures.
- Attending as many hamfests as I can
    - Rickreall OR (both October and February Hamfests)
    - Mike and Key Hamfest, Puyallup WA (March)
    - Yakima Hamfest, Yakima WA (April)

- KARS Hamfest Post Falls ID (June)
- Spokane Hamfest, Spokane WA (September)

ARRL Appointments:

- ARRL VE (Volunteer Examiner)
- ARRL Technical Specialist for Spokane area
- ARRL Technical Coordinator for Eastern Washington (EWA)
- ARRL Registered Instructor
- ARRL Certified EMCOMM instructor

Other:

- Officer in the Inland Empire VHF Club
- Member of the Spokane County ARES/RACES (past AEC)

US Amateur Radio Bands

Effective Date March 5, 2012

Published by:
ARRL The national association for AMATEUR RADIO®
www.arrl.org
225 Main Street, Newington, CT USA 06111-1494

US AMATEUR POWER LIMITS

FCC 97.313 An amateur station must use the minimum transmitter power necessary to carry out the desired communications. (b) No station may transmit with a transmitter power exceeding 1.5 kW PEP.

160 Meters (1.8 MHz)

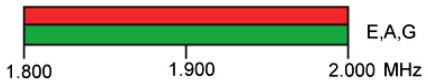

Avoid interference to radiolocation operations from 1.900 to 2.000 MHz

80 Meters (3.5 MHz)

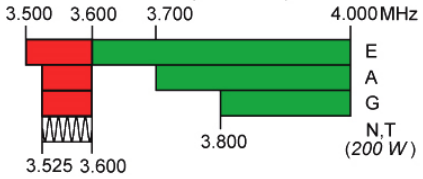

60 Meters (5.3 MHz)

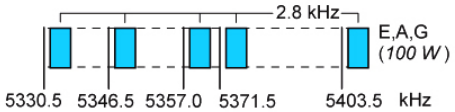

General, Advanced, and Amateur Extra licensees may operate on these five channels on a secondary basis with a maximum effective radiated output of 100 W PEP. Permitted operating modes include upper sideband voice (USB), CW, RTTY, PSK31 and other digital modes such as PACTOR III as defined by the FCC Report and Order of November 18, 2011. USB is limited to 2.8 kHz centered on 5332, 5348, 5358.5, 5373 and 5405 kHz. CW and digital emissions must be centered 1.5 kHz above the channel frequencies indicated above. Only one signal at a time is permitted on any channel.

40 Meters (7 MHz)

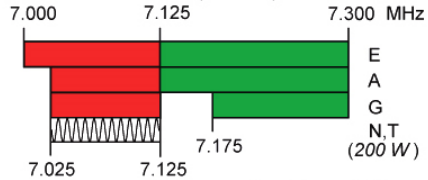

Phone and Image modes are permitted between 7.075 and 7.100 MHz for FCC licensed stations in ITU Regions 1 and 3 and by FCC licensed stations in ITU Region 2 West of 130 degrees West longitude or South of 20 degrees North latitude. See Sections 97.305(c) and 97.307(f)(11).
Novice and Technician licensees outside ITU Region 2 may use CW only between 7.025 and 7.075 MHz and between 7.100 and 7.125 MHz. 7.200 to 7.300 MHz is not available outside ITU Region 2. See Section 97.301(e). These exemptions do not apply to stations in the continental US.

30 Meters (10.1 MHz)

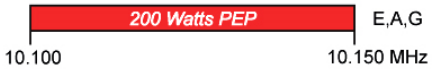

Avoid interference to fixed services outside the US.

20 Meters (14 MHz)

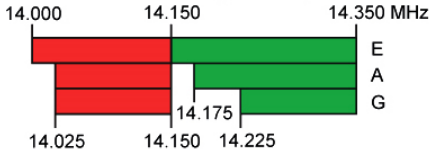

17 Meters (18 MHz)

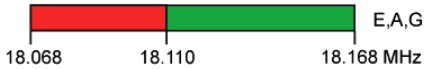

15 Meters (21 MHz)

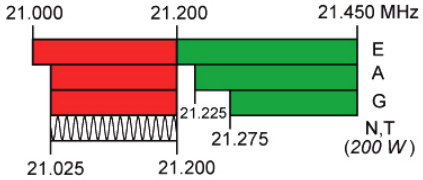

12 Meters (24 MHz)

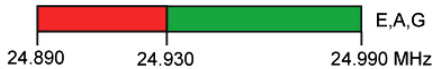

10 Meters (28 MHz)

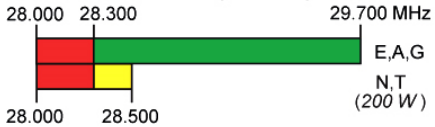

6 Meters (50 MHz)

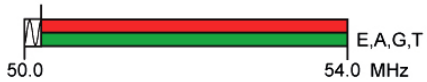

2 Meters (144 MHz)

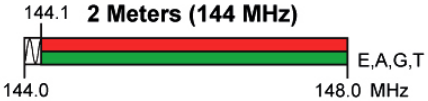

1.25 Meters (222 MHz)

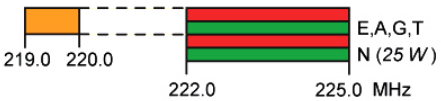

*Geographical and power restrictions may apply to all bands above 420 MHz. See *The ARRL Operating Manual* for information about your area.

70 cm (420 MHz)*

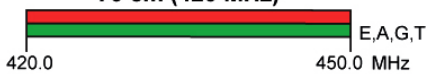

33 cm (902 MHz)*

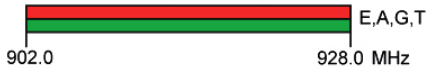

23 cm (1240 MHz)*

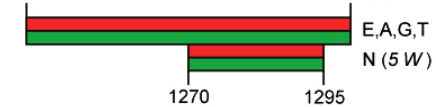

All licensees except Novices are authorized all modes on the following frequencies:

2300-2310 MHz	10.0-10.5 GHz *	122.25-123.0 GHz
2390-2450 MHz	24.0-24.25 GHz	134-141 GHz
3300-3500 MHz	47.0-47.2 GHz	241-250 GHz
5650-5925 MHz	76.0-81.0 GHz	All above 275 GHz

* No pulse emissions

KEY

Note:
CW operation is permitted throughout all amateur bands.
MCW is authorized above 50.1 MHz, except for 144.0-144.1 and 219-220 MHz.
Test transmissions are authorized above 51 MHz, except for 219-220 MHz

- = RTTY and data
- = phone and image
- = CW *only*
- = SSB phone
- = USB phone, CW, RTTY, and data
- = Fixed digital message forwarding systems *only*

E = Amateur Extra
A = Advanced
G = General
T = Technician
N = Novice

See *ARRLWeb at www.arrl.org* for detailed band plans.

ARRL
We're At Your Service

ARRL Headquarters:
860-594-0200 (Fax 860-594-0259)
email: hq@arrl.org

Publication Orders:
www.arrl.org/shop
Toll-Free 1-888-277-5289 (860-594-0355)
email: orders@arrl.org

Membership/Circulation Desk:
www.arrl.org/membership
Toll-Free 1-888-277-5289 (860-594-0338)
email: membership@arrl.org

Getting Started in Amateur Radio:
Toll-Free 1-800-326-3942 (860-594-0355)
email: newham@arrl.org

Exams: 860-594-0300 email: vec@arrl.org

Copyright © ARRL 2012 rev. 4/12/2012

ELECTRICAL AND ELECTRONIC BASICS

Metric system Basics

Giga XXXXX = 1,000,000,000 (one thousand million)
Mega XXXXX = 1,000,000 (one million) times
Micro XXXXX = 1/1,000,000 (one millionth)
Kilo XXXXX = 1,000 (one Thousand)
Mili XXXXX = 1/1,000 (one thousandth)
Nano XXXXX = 1/1,000,000,000 (one thousandth of a Micro)
Pico XXXXX = 1/1,000,000,000,000 (One millionth of a millionth)

Examples:

Megamiles	Millions of miles
Kilograms	Thousands of grams
Microinches	one millionth of an inch
Nanoinches	One millionth of a Microinch

Voltage, Resistance and Current Flow:

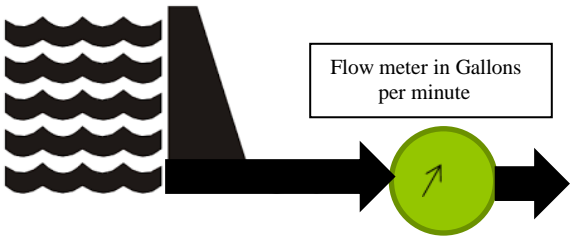

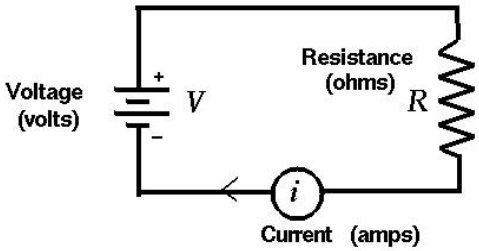

Everything we use in our amateur station requires a power source that delivers a specific voltage and current. ***Electro Motive Force*** *(EMF)* commonly referred to as ***Voltage (V)*** is similar to the water pressure in a dam. The flow of current is measured in ***amperes*** and is commonly represented by the letter **I** and is similar to the flow of water in a pipe at the bottom of the dam. The amount current flowing in a circuit is limited by the circuit resistance **R** measured in ohms. This is similar to changing the diameter of the pipe coming out of the dam to decrease or increase the flow of water.

If we know the voltage and the resistance we can calculate the current that would be flowing in amperes using the following expression:

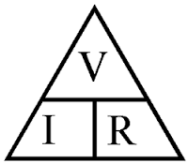

Current I (amperes) is equal to the Electro Motive Force E (volts) divided by Resistance R (ohms).

I (amperes) = E (voltage) ÷ R (resistance)

For example if you have a 12 volt battery across a 6 ohm resistor the current flowing would be 2 amperes.

Current = 12 volts ÷ 6 Ohms or Current = 2 amperes

Electronic Components and Values

Resistors are usually specified in Ohms, Kilohms or Megohms
Inductors are specified in Henrys, millihenrys and microhenrys
Capacitors are specified in Farads, or as a microfarads (which is a millionth of a Farad) or as a picofarads (which is a millionth of a microfarad.)

Powering our devices

There are two types of power available to power our devices, Direct Current (**DC**) and Alternating Current (**AC**).

1. Direct Current:

Direct Current (DC) is a voltage source that has two terminals one positive and one negative. Typically DC power is available from batteries, accessory jacks in vehicles, and plug in power supplies. Commonly used batteries for amateur radio applications include the following:

- **Alkaline and Zinc Carbon Batteries -They** produce 1.5 Volts - available in AAA, AA, C and D cells. **These batteries are not rechargeable**.
- **Lithium Batteries-** Lithium Batteries are long life batteries that produce1.5 or 3 volts. A typical example would be AAA, AA and coin cells. **These batteries are not rechargeable**.
- **Nickel Cadmium (NICAD) and Nickel Metal Hydride (NIMH)** -These batteries produce 1.2 volts, and are available in AAA, AA, C, D cells, and custom shapes. **These batteries are rechargeable**.
- **Saturated Lead Acid Batteries** that produce 12 volts. An example would be automotive batteries. These contain a liquid electrolyte (sulphuric acid) and cannot be tipped over or laid on their side or upside down. **These batteries are rechargeable**.
- **Deep Cycle Marine Batteries** These batteries are similar to Saturated Lead Acid Batteries with the same liquid electrolyte but are designed to handle a deep discharge better than the standard automotive type.
- Sealed Lead Acid batteries -Gel Cells and AGM (Absorbed Glass Mat) batteries that are available in 6 volt and 12 volt versions. They are sealed and use a "gelled" electrolyte and they can be operated in any position. They have high current ratings ranging from smaller ones with a 1 ampere hour rating up to 80 ampere hours and more. **These batteries are rechargeable**
- **Alternating Current**

Alternating Current (**AC**) is a voltage that alternates between equal positive and negative values. This is what is available from the wall outlet at home. The common 120 volt outlet at home delivers a voltage the goes from a positive peak of + 170 volts to a negative peak of -170 volts 60 times per second or 60 Hertz (Hz) rate. AC voltage is at the outlet is specified as the average value of the voltage over I cycle which is 120 volts. AC has the advantage that it can be easily converted to a higher or lower voltage.

The 120 Volts we normally associate with the outlets in our home is the equivalent to a DC voltage that would provide the same heating effect (or work) of a 120 volt DC voltage (known as the RMS value of the AC voltage). The heating effect of AC is less than the peak value because the voltage is continuously changing over the time for each cycle. The peak value of an AC voltage is **1.414 times the RMS value**. Therefore the peak voltage for a 120 Volt RMS coming from the outlet in our homes would be 1.414 times 120 or **170 volts Peak** or **340 volts peak to peak** (measured from the positive peak to the negative peak) .

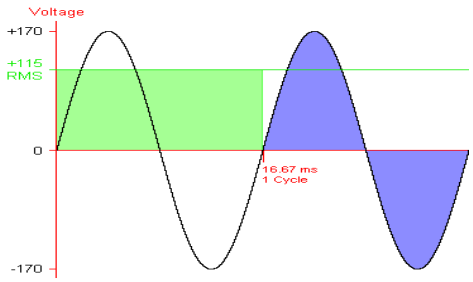

The difference between the work done by Direct Current vs Alternating Current can be seen in the illustration above. The black area shows the voltage vs time for an alternating waveform. Only when voltage is present will work be accomplished, which in the case of the sine wave which is less than 100% of the time. The light purple area is an alternating DC voltage with the same value as the peak voltages as the sine wave. Since voltage is present all the time work is done continuously. This means a sine wave with the same peak values as the alternating DC waveform will do less work such as powering a light bulb or hair dryer.

FREQUENCY:

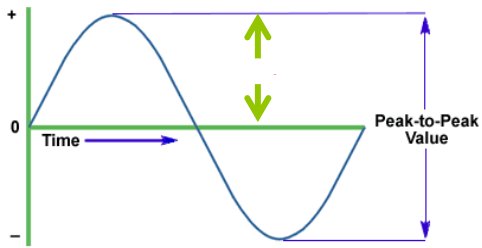

Frequency is the *number of times per second that an event occurs. Shown below is a single cycle of a sine wave, as* it would be displayed on an oscilloscope. To determine its frequency you would divide the time in seconds for one cycle into 1.00.

If we start at the wave rising through 0 volts the next time it passes through 0 volts in the positive direction we can measure the period (or time) for on cycle of the waveform.

For example: If he time it takes for one cycle of a sine wave is .01 Seconds (10 milliseconds) the frequency would be 100 times or second or 100 Hz.

Frequency = 1 ÷ .01 **or** Frequency = 1 ÷ .01 **or** Frequency = 100 Hz

Examples:
What is the frequency of a sine wave with a 20 ms (millisecond) period for one cycle?
F=1÷ time or F = 1÷ .020 or F=50 Hz
What is the frequency of a sine wave with a 1 µs (microsecond) period for one cycle?
F=1 ÷ time or F = 1 ÷ .000001 or F = 1,000,000 Hz or 1 MHz
What is the frequency of a sine wave with a 16.666 millisecond period for one cycle?
F=1 ÷ time ***or*** *F = 1 ÷.016.666* ***or F = 60.000 Hz***

Peak Voltage vs. RMS:
For a pure sine wave the equivalent RMS value is 0.707 times the peak value. Conversely the peak voltage can be calculated as 1.414 times the RMS Value.

Examples: The peak voltage at a standard 120V RMS AC line voltage outlet is 1.414 x 120V or approx. 170 volts peak. The peak to peak (maximum negative to maximum positive peaks) would be two times the peak voltage or approx. 340 V Peak to Peak.
Peak = RMS Voltage x 1.414 or Peak = 120 x 1.414 or Peak =169.7 Volts
PP = 2x Peak ***or*** *PP = 2 x (120 x 1.414)* ***o*** *PP = 2 x 169.7* ***or PP = 339.4 Volts***
An AC voltage that reads 65 volts on an RMS meter will have a peak to peak voltage of 184 Volts.
Peak to Peak voltage = 2 x RMS x 1.414 or PP= 2 x 65 x 1.414 or PP= ***183.8 Volts***

Wavelength:

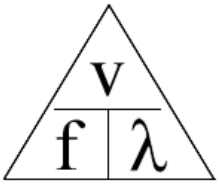

Wave length is the distance a wave will travel during one cycle usually expressed in meters. Light travels and approximately 300 million meters per second (actual speed is 299 792 458 meters every second) Wavelength is important in amateur radio when designing and building antennas.
We frequently refer to the frequency bands in amateur radio by their wavelength in meters. For instance 146 Megahertz (MHz) would be the 2 meter band. Wavelength is easily calculated as using the following equation by dividing 300,000,000 by the frequency in Hertz (**or** ***300divided by the frequency in Megahertz***).
WL = 300,000,000 ÷ 146,000,000 **or** WL= 300 ÷ 146 **or WL = 2.054 meters**
This is an important equation to remember since there are questions in the exam relating to wave length for a specific frequency or the frequency for a given wavelength.
Wavelength (in meters) = 300 ÷ Frequency (in megahertz)

Power or work done by electricity:

Power consumed by loads on the electrical system is expressed in Watts and is calculated by multiplying the DC voltage (or RMS voltage for AC) by the current.

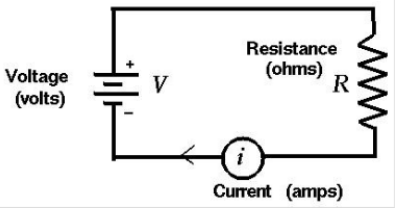

How much power is consumed by a 10 ampere load placed on a 12 volt DC power supply?
Power = 12 volts x 10 amperes or power = 120 watts

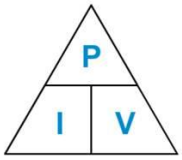

How much power would an electric Iron connected to a 120 RMS AC voltage dissipate if the current flow was 10 amperes?
Power= Current x the Voltage or Power = 10 x 120 or Power = 1200 Watts

RF Signals and Modulation

Radio frequencies are simply sine waves like we see coming out of the outlet at home except at a much higher frequency. Radio signals in the AM Broadcast band are operating from 500,000 hertz to 1,700,000 Hertz. This frequency range can be expressed in kilohertz (thousands of hertz) as 500 KHz to 1,700 KHz , or in megahertz (millions of hertz) as .500 MHz to 1.700 MHz. In the 2 meter band the frequency of the sine waves would be 146,000,000 Hertz or 146 megahertz.

The frequencies noted above are the just the carrier frequency, that is the frequency with no information applied. When we add voice or data to the carrier we are "modulating" the carrier frequency with that information. Modulation can be accomplished by varying the frequency of the carrier (Frequency Modulation or FM) or varying the amplitude of the carrier (Amplitude Modulation or AM) as shown below:

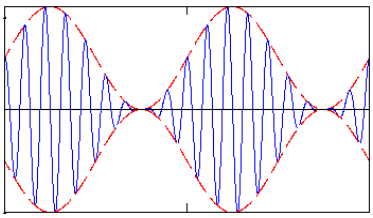

Amplitude Modulation (AM)

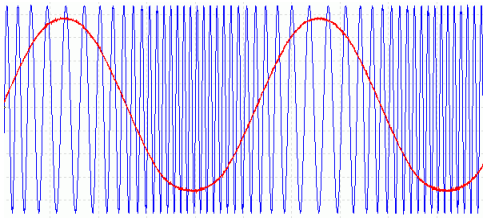

Frequency Modulation

RF Signals and wavelength

We can refer to an alternating waveform in terms of frequency (the number of times per second it repeats a full cycle) or the distance it will travel in one cycle. Radio frequencies travel at the speed of light which is approximately 300,000,000 meters in one second. For example a one Hertz (cycle) signal will travel 3000,000,000 meters during one complete cycle.

A frequency of 1Megahertz (1,000,000 Hertz) which is in the middle of the AM broadcast band will travel 300 meters in one complete cycle.

300,000,000 ÷ 1,000,000 or 300 ÷ 1 or 300 meters

In amateur radio we frequently refer to our frequencies in terms of approximate wavelength. Since we frequently operating in the megahertz and we can simplify our conversion to wavelength by dividing 300 by the frequency in megahertz (MHz). For example:

A 146 MHz signal would be in the 2 meter band --- ***300 ÷ 146 = 2.054 meters***

A 4.0 MHz signal would be in the 75 meter band --- ***300 ÷ 4 = 75 meters***

A 50 MHz Signal would be in the 6 meter band --- ***300 ÷ 50 = 6 meters***

The bands available to amateur radio operators are 160 meters, 80 meters, 40 meters, 30 meters, 20 meters, 17 meters, 12 meters, 10 meters, 6 meters, 2 meters, 1.25 meters, 70 centimeters, 33 centimeters and 23 centimeters. See the ARRL Band Plan band for the frequency limits for each band and license class required to use it.

SUBELEMENT E1 - COMMISSION'S RULES [6 Exam Questions - 6 Groups]

E1A Operating Standards: frequency privileges; emission standards; automatic message forwarding; frequency sharing; stations aboard ships or aircraft

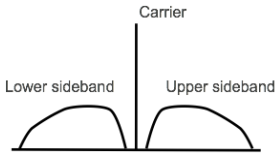

E1A01 (D) [97.301, 97.305]
When using a transceiver that displays the carrier frequency of phone signals, which of the following displayed frequencies represents the highest frequency at which a properly adjusted USB emission will be totally within the band? **3 kHz below the upper band edge**

E1A02 (D) [97.301, 97.305]
When using a transceiver that displays the carrier frequency of phone signals, which of the following displayed frequencies represents the lowest frequency at which a properly adjusted LSB emission will be totally within the band? **3 kHz above the lower band edge**

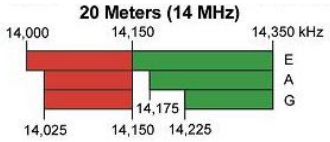

E1A03 (C) [97.301, 97.305]
With your transceiver displaying the carrier frequency of phone signals, you hear a station calling CQ on 14.349 MHz USB. Is it legal to return the call using upper sideband on the same frequency?
No, the sideband will extend beyond the band edge
The upper side band transmission will be between 14.349 and 14.352. The upper band limit for 20 meters is 14.350 MHz. You would be 2 KHz above the band edge.

E1A04 (C) [97.301, 97.305]
With your transceiver displaying the carrier frequency of phone signals, you hear a DX station calling CQ on 3.601 MHz LSB. Is it legal to return the call using lower sideband on the same frequency?
No, the sideband will extend beyond the edge of the phone band segment

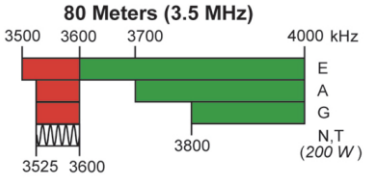

The 3.601 MHz LSB signal will go from 3.598 to 3.601MHz which will be 2 KHz into the CW, RTTY and data portion of the band.

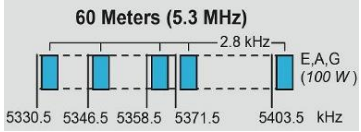

E1A05 (C) [97.313]
What is the maximum power output permitted on the 60 meter band?
100 watts PEP effective radiated power relative to the gain of a half-wave dipole

E1A06 (B) [97.15]
Where must the carrier frequency of a CW signal be set to comply with FCC rules for 60 meter operation?
At the center frequency of the channel
The channel center frequencies are: Channel 1: 5332.0 kHz, Channel 2: 5348.0 kHz, Channel 3: 5358.5 kHz, Channel 4: 5373.0 kHz, and Channel 5: 5405.0 kHz

E1A07 (D) [97.303]
Which amateur band requires transmission on specific channels rather than on a range of frequencies?
60 meter band

E1A08 (B) [97.219]
If a station in a message forwarding system inadvertently forwards a message that is in violation of FCC rules, who is primarily accountable for the rules violation? **The control operator of the originating station**

E1A09 (A) [97.219]
What is the first action you should take if your digital message forwarding station inadvertently forwards a communication that violates FCC rules? **Discontinue forwarding the communication as soon as you become aware of it**

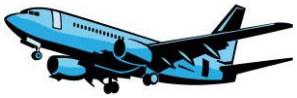

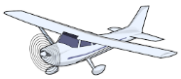

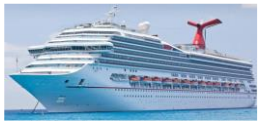

E1A10 (A) [97.11]
If an amateur station is installed aboard a ship or aircraft, what condition must be met before the station is operated? **Its operation must be approved by the master of the ship or the pilot in command of the aircraft**

E1A11 (B) [97.5]
Which of the following describes authorization or licensing required when operating an amateur station aboard a U.S.-registered vessel in international waters? **Any FCC-issued amateur license**

E1A12 (C) [97.301, 97.305]
With your transceiver displaying the carrier frequency of CW signals, you hear a DX station's CQ on 3.500 MHz. Is it legal to return the call using CW on the same frequency? **No, one of the sidebands of the CW signal will be out of the band**

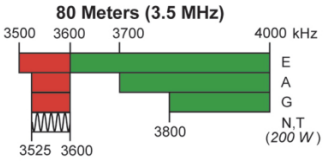

The 3.500 MHz CW signal will go above and below the 3.500 MHz carrier frequency. The lower sideband portion of the signal will be below 3.500 MHz will be out of band.

E1A13 (B) [97.5]
Who must be in physical control of the station apparatus of an amateur station aboard any vessel or craft that is documented or registered in the United States? **Any person holding an FCC issued amateur license or who is authorized for alien reciprocal operation**

E1A14 (D) [97.303]
What is the maximum bandwidth for a data emission on 60 meters? **2.8 kHz**

E1B Station restrictions and special operations: restrictions on station location; general operating restrictions, spurious emissions, control operator reimbursement; antenna structure restrictions; RACES operations; national quiet zone

E1B01 (D) [97.3]
Which of the following constitutes a spurious emission? **An emission outside its necessary bandwidth that can be reduced or eliminated without affecting the information transmitted**

E1B02 (D) [97.13]
Which of the following factors might cause the physical location of an amateur station apparatus or antenna structure to be restricted? **The location is of environmental importance or significant in American history, architecture, or culture**

E1B03 (A) [97.13]

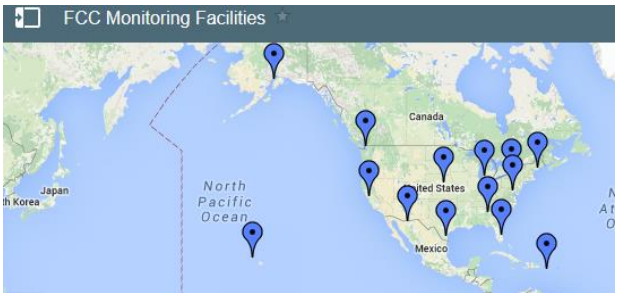

Within what distance must an amateur station protect an FCC monitoring facility from harmful interference? **1 mile**
(There is an FCC monitoring facility in Ferndale WA.)

E1B04 (C) [97.13, 1.1305-1.1319]
What must be done before placing an amateur station within an officially designated wilderness area or wildlife preserve, or an area listed in the National Register of Historical Places? **An Environmental Assessment must be submitted to the FCC**

E1B05 (C) [97.3]
What is the National Radio Quiet Zone? **An area surrounding the National Radio Astronomy**
The location the National Radio Astronomy is in Green Bank, West Virginia

E1B06 (A) [97.15]
Which of the following additional rules apply if you are installing an amateur station antenna at a site at or near a public use airport? **You may have to notify the Federal Aviation Administration and register it with the FCC as required by Part 17 of FCC rules**

E1B07 (B) [97.307]
What is the highest modulation index permitted at the highest modulation frequency for angle modulation below 29.0 MHz? **1.0**
The modulation index indicates by how much the modulated variable varies around its unmodulated level. It relates to variations in the carrier frequency:

Modulation Index = ΔFrequency /Frequency of modulation

E1B08 (D) [97.121]
What limitations may the FCC place on an amateur station if its signal causes interference to domestic broadcast reception, assuming that the receivers involved are of good engineering design?
The amateur station must avoid transmitting during certain hours on frequencies that cause the interference

E1B09 (C) [97.407]
Which amateur stations may be operated under RACES rules? **Any FCC-licensed amateur station certified by the responsible civil defense organization for the area served**

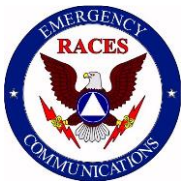

E1B10 (A) [97.407]
What frequencies are authorized to an amateur station operating under RACES rules? **All amateur service frequencies authorized to the control operator**

E1B11 (A) [97.307]
What is the permitted mean power of any spurious emission relative to the mean power of the fundamental emission from a station transmitter or external RF amplifier installed after January 1, 2003 and transmitting on a frequency below 30 MHZ? **At least 43 dB below**

E1C Definitions and restrictions pertaining to local, automatic and remote control operation; control operator responsibilities for remote and automatically controlled stations; IARP and CEPT licenses; third party communications over automatically controlled stations

E1C01 (D) [97.3]
What is a remotely controlled station? **A station controlled indirectly through a control link**

E1C02 (A) [97.3, 97.109]
What is meant by automatic control of a station? **The use of devices and procedures for control so that the control operator does not have to be present at a control point**

E1C03 (B) [97.3, 97.109]
How do the control operator responsibilities of a station under automatic control differ from one under local control? **Under automatic control the control operator is not required to be present at the control point**

E1C04 (A)
What is meant by IARP? **An international amateur radio permit that allows U.S. amateurs to operate in certain countries of the Americas**

E1C05 (A) [97.221(c)(1),97.115(c)]
When may an automatically controlled station originate third party communications? **Never**

E1C06 (C) [97.109]
Which of the following statements concerning remotely controlled amateur stations is true? **A control operator must be present at the control point**

E1C07 (C) [97.3]
What is meant by local control? **Direct manipulation of the transmitter by a control operator**

E1C08 (B) [97.213]
What is the maximum permissible duration of a remotely controlled station's transmissions if its control link malfunctions? **3 minutes**

E1C09 (D) [97.205]
Which of these ranges of frequencies is available for an automatically controlled repeater operating below 30 MHz? **29.500 MHz - 29.700 MHz**

E1C10 (B) [97.113]
What types of amateur stations may automatically retransmit the radio signals of other amateur stations?
Only auxiliary, repeater or space stations

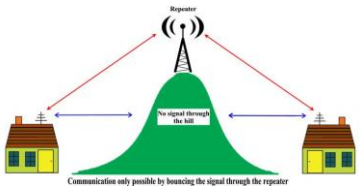

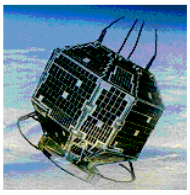

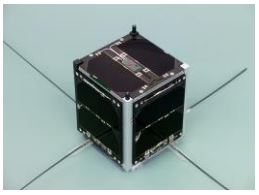

E1C11 (A) [97.5]
Which of the following operating arrangements allows an FCC-licensed U.S. citizen to operate in many European countries, and alien amateurs from many European countries to operate in the U.S.?
CEPT agreement
European Conference of Postal and Telecommunications Administrations (CEPT)

E1C12 (C) [97.117]
What types of communications may be transmitted to amateur stations in foreign countries?
Communications incidental to the purpose of the amateur service and remarks of a personal nature

E1C13 (C)
Which of the following is required in order to operate in accordance with CEPT rules in foreign countries where permitted? **You must bring a copy of FCC Public Notice DA 11-221**

E1D Amateur satellites: definitions and purpose; license requirements for space stations; available frequencies and bands; telecommand and telemetry operations; restrictions, and special provisions; notification requirements

E1D01 (A) [97.3]
What is the definition of the term telemetry? **One-way transmission of measurements at a distance from the measuring instrument**

E1D02 (C) [97.3]
What is the amateur satellite service? **A radio communications service using amateur radio stations on satellites**

E1D03 (B) [97.3]
What is a telecommand station in the amateur satellite service? **An amateur station that transmits communications to initiate, modify or terminate functions of a space station**

E1D04 (A) [97.3]
What is an Earth station in the amateur satellite service? **An amateur station within 50 km of the Earth's surface intended for communications with amateur stations by means of objects in space**

E1D05 (C) [97.207]
What class of licensee is authorized to be the control operator of a space station? **Any class with appropriate operator privileges**

E1D06 (A) [97.207]
Which of the following is a requirement of a space station? **The space station must be capable of terminating transmissions by telecommand when directed by the FCC**

E1D07 (A) [97.207]
Which amateur service HF bands have frequencies authorized for space stations? **Only the 40 m, 20 m, 17 m, 15 m, 12 m and 10 m bands**

E1D08 (D) [97.207]
Which VHF amateur service bands have frequencies available for space stations? **2 meters**

E1D09 (B) [97.207]
Which UHF amateur service bands have frequencies available for a space station? **70 cm and 13 cm**

E1D10 (B) [97.211]
Which amateur stations are eligible to be telecommand stations? **Any amateur station so designated by the space station licensee, subject to the privileges of the class of operator license held by the control operator**

E1D11 (D) [97.209]
Which amateur stations are eligible to operate as Earth stations? **Any amateur station, subject to the privileges of the class of operator license held by the control operator**

E1E Volunteer examiner program: definitions; qualifications; preparation and administration of exams; accreditation; question pools; documentation requirements

E1E01 (D) [97.509]
What is the minimum number of qualified VEs required to administer an Element 4 amateur operator license examination? **3**

E1E02 (C) [97.523]
Where are the questions for all written U.S. amateur license examinations listed? **In a question pool maintained by all the VECs**

E1E03 (C) [97.521]
What is a Volunteer Examiner Coordinator? **An organization that has entered into an agreement with the FCC to coordinate amateur operator license examinations**

E1E04 (D) [97.509, 97.525]
Which of the following best describes the Volunteer Examiner accreditation process? **The procedure by which a VEC confirms that the VE applicant meets FCC requirements to serve as an examiner**

E1E05 (B) [97.503]
What is the minimum passing score on amateur operator license examinations? **Minimum passing score of 74%**
You must get 37 correct on the 50 question Extra Exam to pass.

E1E06 (C) [97.509]
Who is responsible for the proper conduct and necessary supervision during an amateur operator license examination session? **Each administering VE**

E1E07 (B) [97.509]
What should a VE do if a candidate fails to comply with the examiner's instructions during an amateur operator license examination? **Immediately terminate the candidate's examination**

E1E08 (C) [97.509]
To which of the following examinees may a VE **not** administer an examination**?** **Relatives of the VE as listed in the FCC rules**

E1E09 (A) [97.509]
What may be the penalty for a VE who fraudulently administers or certifies an examination?
Revocation of the VE's amateur station license grant and the suspension of the VE's amateur operator license grant

E1E10 (C) [97.509]
What must the administering VEs do after the administration of a successful examination for an amateur operator license**?** **They must submit the application document to the coordinating VEC according to the coordinating VEC instructions**

E1E11 (B) [97.509]
What must the VE team do if an examinee scores a passing grade on all examination elements needed for an upgrade or new license? **Three VEs must certify that the examinee is qualified for the license grant and that they have complied with the administering VE requirements**

E1E12 (A) [97.509]
What must the VE team do with the application form if the examinee does not pass the exam? **Return the application document to the examinee**

E1E13 (B) [97.509]
Which of these choices is an acceptable method for monitoring the applicants if a VEC opts to conduct an exam session remotely**?** **Use a real-time video link and the Internet to connect the exam session to the observing VEs**

E1E14 (A) [97.527]
For which types of out-of-pocket expenses do the Part 97 rules state that VEs and VECs may be reimbursed?
Preparing, processing, administering and coordinating an examination for an amateur radio license

E1F Miscellaneous rules: external RF power amplifiers; business communications; compensated communications; spread spectrum; auxiliary stations; reciprocal operating privileges; special temporary authority

E1F01 (B) [97.305]
On what frequencies are spread spectrum transmissions permitted? **Only on amateur frequencies above 222 MHz**

E1F02 (C) [97.107]
What privileges are authorized in the U.S. to persons holding an amateur service license granted by the Government of Canada? **The operating terms and conditions of the Canadian amateur service license, not to exceed U.S. Extra Class privileges**

E1F03 (A) [97.315]
Under what circumstances may a dealer sell an external RF power amplifier capable of operation below 144 MHz if it has not been granted FCC certification? **It was purchased in used condition from an amateur operator and is sold to another amateur operator for use at that operator's station**

E1F04 (A) [97.3]

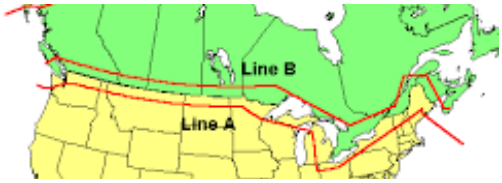

Which of the following geographic descriptions approximately describes "Line A"? **A line roughly parallel to and south of the U.S.-Canadian border**
No amateur station shall transmit from north of Line A in the 420-430 MHz segment. See §97.3(a) for the definition of Line A.

E1F05 (D) [97.303]
Amateur stations may not transmit in which of the following frequency segments if they are located in the contiguous 48 states and north of Line A? **420 MHz - 430 MHz**

E1F06 (A) [1.931]
Under what circumstances might the FCC issue a Special Temporary Authority (STA) to an amateur station? **To provide for experimental amateur communications**

E1F07 (D) [97.113]
When may an amateur station send a message to a business? **When neither the amateur nor his or her employer has a pecuniary (monetary) interest in the communications**

E1F08 (A) [97.113]
Which of the following types of amateur station communications are prohibited? **Communications transmitted for hire or material compensation, except as otherwise provided in the rules**

E1F09 (D) [97.311]
Which of the following conditions apply when transmitting spread spectrum emission?
A. A station transmitting SS emission must not cause harmful interference to other stations employing other authorized emissions
B. The transmitting station must be in an area regulated by the FCC or in a country that permits SS emissions
C. The transmission must not be used to obscure the meaning of any communication
D. All of these choices are correct

E1F10 (C) [97.313]
What is the maximum permitted transmitter peak envelope power for an amateur station transmitting spread spectrum communications? **10 Watts**

E1F11 (D) [97.317]
Which of the following best describes one of the standards that must be met by an external RF power amplifier if it is to qualify for a grant of FCC certification**? It must satisfy the FCC's spurious emission standards when operated at the lesser of 1500 watts or its full output power**

E1F12 (B) [97.201]
Who may be the control operator of an auxiliary station? **Only Technician, General, Advanced or Amateur Extra Class operators**

SUBELEMENT E2 - OPERATING PROCEDURES [5 Exam Questions - 5 Groups]

E2A Amateur radio in space: amateur satellites; orbital mechanics; frequencies and modes; satellite hardware; satellite operations; experimental telemetry applications

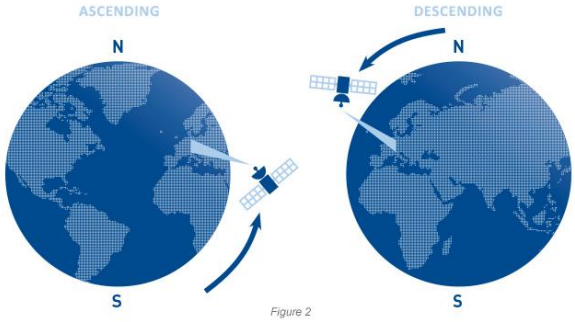

E2A01 (C)
What is the direction of an ascending pass for an amateur satellite? **From south to north**

E2A02 (A)
What is the direction of a descending pass for an amateur satellite? **From north to south**

E2A03 (C)
What is the orbital period of an Earth satellite? **The time it takes for a satellite to complete one revolution around the Earth**

E2A04 (B)
What is meant by the term mode as applied to an amateur radio satellite? **The satellite's uplink and downlink frequency bands**

E2A05 (D)
What do the letters in a satellite's mode designator specify? **The uplink and downlink frequency ranges**
U/V mode = UHF uplink and VHF downlink
V/U mode = VHF uplink and UHF Downlink

E2A06 (A)
On what band would a satellite receive signals if it were operating in mode U/V? **435 MHz - 438 MHz**

E2A07 (D)
Which of the following types of signals can be relayed through a linear transponder?
A. FM and CW
B. SSB and SSTV
C. PSK and Packet
D. All of these choices are correct

E2A08 (B)
Why should effective radiated power to a satellite which uses a linear transponder be limited?
To avoid reducing the downlink power to all other users

E2A09 (A)
What do the terms L band and S band specify with regard to satellite communications? **The 23 centimeter and 13 centimeter bands**

L Band	1 - 2 GHz
S Band	2-4 GHz
C Band	4- 8 GHz
X Band	8-12 GHz
Ku Band	12-18 GHz
K Band	18-27 GHz

E2A10 (A)
Why may the received signal from an amateur satellite exhibit a rapidly repeating fading effect? **Because the satellite is spinning**
This means the antenna polarization is changing vs time as the satellite and antenna rotate

E2A11 (B)
What type of antenna can be used to minimize the effects of spin modulation and Faraday rotation?
A circularly polarized antenna

E2A12 (D)
What is one way to predict the location of a satellite at a given time? **By calculations using the Keplerian elements for the specified satellite**
Sample Keplerian elements for AO-07 Amateur Satellite:
1 7530U 74089B 16039.93794353 -.00000053 +00000-0 -58321-4 0 9998
2 7530 101.5575 013.9321 0011807 201.1018 226.0052 12.53619447886696

E2A13 (B)
What type of satellite appears to stay in one position in the sky? **Geostationary**

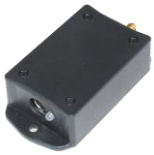

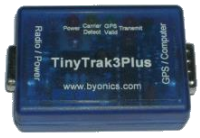

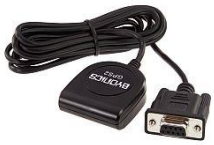

E2A14 (C)
What technology is used to track, in real time, balloons carrying amateur radio transmitters? **APRS**
Automatic Packet Reporting System - Reporting real time position and Altitude from a GPS Receiver. The APRS System can also exchange messages between stations.

E2B Television practices: fast scan television standards and techniques; slow scan television standards and techniques

E2B01 (A)
How many times per second is a new frame transmitted in a fast-scan (NTSC) television system? **30**
NTSC is the National Television Standards Committee/. This is the US standard for the old analog TV System.

E2B02 (C)
How many horizontal lines make up a fast-scan (NTSC) television frame? **525**

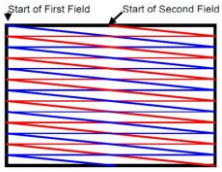

E2B03 (D)
How is an interlaced scanning pattern generated in a fast-scan (NTSC) television system? **By scanning odd numbered lines in one field and even numbered lines in the next**

E2B04 (B)
What is blanking in a video signal? **Turning off the scanning beam while it is traveling from right to left or from bottom to top**

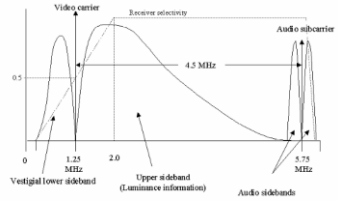

E2B05 (C)
Which of the following is an advantage of using vestigial sideband for standard fast- scan TV transmissions?
Vestigial sideband reduces bandwidth while allowing for simple video detector circuitry

E2B06 (A)
What is vestigial sideband modulation? **Amplitude modulation in which one complete sideband and a portion of the other are transmitted**

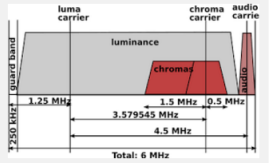

E2B07 (B)
What is the name of the signal component that carries color information in NTSC video? **Chroma**

E2B08 (D)
Which of the following is a common method of transmitting accompanying audio with amateur fast-scan television?
A. Frequency-modulated sub-carrier
B. A separate VHF or UHF audio link
C. Frequency modulation of the video carrier
D. All of these choices are correct

E2B09 (D)
What hardware, other than a receiver with SSB capability and a suitable computer, is needed to decode SSTV using Digital Radio Mondiale (DRM)? **No other hardware is needed**
Digital Radio Mondiale (abbreviated DRM) is a set of digital audio broadcasting technologies designed to work over the bands currently used for analogue radio broadcasting including AM broadcasting, particularly shortwave, and FM broadcasting. The principle of DRM is that bandwidth is the limited element, and computer processing power is cheap; modern CPU-intensive audio compression techniques enable more efficient use of available bandwidth, at the expense of processing resources.

E2B10 (A)
Which of the following is an acceptable bandwidth for Digital Radio Mondiale (DRM) based voice or SSTV digital transmissions made on the HF amateur bands? **3 KHz**

E2B11 (B)
What is the function of the Vertical Interval Signaling (VIS) code sent as part of an SSTV transmission?
To identify the SSTV mode being used
Around 80% of images sent in North America are Scottie S1. You will also hear a few S2, Martin M1, Robot 36 and 72. Others are extremely rare.

E2B12 (D)
How are analog SSTV images typically transmitted on the HF bands? **Varying tone frequencies representing the video are transmitted using single sideband**

E2B13 (C)
How many lines are commonly used in each frame of an amateur slow-scan color television picture?
128 or 256

E2B14 (A)
What aspect of an amateur slow-scan television signal encodes the brightness of the picture?
Tone frequency

E2B15 (A)
What signals SSTV receiving equipment to begin a new picture line? **Specific tone frequencies**

E2B16 (D)
Which is a video standard used by North American Fast Scan ATV stations? **NTSC**
National Television Standards Committee

E2B17 (B)
What is the approximate bandwidth of a slow-scan TV signal? **3 kHz**

E2B18 (D)
On which of the following frequencies is one likely to find FM ATV transmissions? **1255 MHz**

E2B19 (C)
What special operating frequency restrictions are imposed on slow scan TV transmissions? **They are restricted to phone band segments and their bandwidth can be no greater than that of a voice signal of the same modulation type**

E2C Operating methods: contest and DX operating; remote operation techniques; Cabrillo format; QSLing; RF network connected systems

E2C01 (A)
Which of the following is true about contest operating? **Operators are permitted to make contacts even if they do not submit a log**

E2C02 (A)
Which of the following best describes the term self-spotting in regards to HF contest operating? **The generally prohibited practice of posting one's own call sign and frequency on a spotting network**

E2C03 (A)
From which of the following bands is amateur radio contesting generally excluded? **30 meters**
30 meters - Maximum power, 200 watts PEP. Amateurs must avoid interference to the fixed service outside the US. General, Advanced, Amateur Extra class operators. Frequencies from 10.100-10.150 MHz using CW, RTTY and Data

E2C04 (A)
What type of transmission is most often used for a ham radio mesh network? **Spread spectrum in the 2.4 GHz band**
Broadband-Hamnet™ (formerly called HSMM-Mesh™) is a high speed, self- discovering, self-configuring, fault tolerant, wireless computer network that can run for days from a fully charged car battery, or indefinitely with the addition of a modest solar array or other supplemental power source. The focus is on emergency communications. In order to gain benefit from this system you must be fluent in TCP/IP networking or be a highly motivated self-starter who can independently acquire that fluency.

E2C05 (B)
What is the function of a DX QSL Manager? **To handle the receiving and sending of confirmation cards for a DX station**

E2C06 (C)
During a VHF/UHF contest, in which band segment would you expect to find the highest level of activity?
In the weak signal segment of the band, with most of the activity near the calling frequency

E2C07 (A)
What is the Cabrillo format? **A standard for submission of electronic contest logs**

```
QSO: freq  mo date       time call          rst exch   call          rst exch   t
QSO: ***** ** yyyy-mm-dd nnnn ************* nnn ****** ************* nnn ****** n
QSO:  3799 PH 2000-11-26 0711 N6TW          59  03     JT1Z          59  23     0
```

E2C08 (B)
Which of the following contacts may be confirmed through the U.S. QSL bureau system?
Contacts between a U.S. station and a non-U.S. station

E2C09 (C)
What type of equipment is commonly used to implement a ham radio mesh network? **A standard wireless router running custom software**

E2C10 (D)
Why might a DX station state that they are listening on another frequency?
A. Because the DX station may be transmitting on a frequency that is prohibited to some responding stations
B. To separate the calling stations from the DX station
C. To improve operating efficiency by reducing interference
D. All of these choices are correct

E2C11 (A)
How should you generally identify your station when attempting to contact a DX station during a contest or in a pileup? **Send your full call sign once or twice**

E2C12 (B)
What might help to restore contact when DX signals become too weak to copy across an entire HF band a few hours after sunset? **Switch to a lower frequency HF band**

E2C13 (D)
What indicator is required to be used by U.S.-licensed operators when operating a station via remote control where the transmitter is located in the U.S.? **No additional indicator is required**

E2D Operating methods: VHF and UHF digital modes and procedures; APRS; EME procedures, meteor scatter procedures

E2D01 (B)
Which of the following digital modes is especially designed for use for meteor scatter signals? **FSK441**

E2D02 (D)
Which of the following is a good technique for making meteor scatter contacts?
A.15 second timed transmission sequences with stations alternating based on location
B. Use of high speed CW or digital modes
C. Short transmission with rapidly repeated call signs and signal reports
D. All of these choices are correct

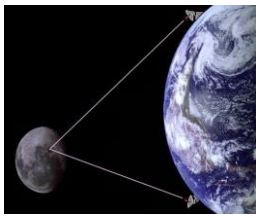

E2D03 (D)
Which of the following digital modes is especially useful for EME communications? **JT65**

E2D04 (C)
What is the purpose of digital store-and-forward functions on an Amateur Radio satellite? **To store digital messages in the satellite for later download by other stations**

E2D05 (B)
Which of the following techniques is normally used by low Earth orbiting digital satellites to relay messages around the world? **Store-and-forward**

E2D06 (A)
Which of the following describes a method of establishing EME contacts? **Time synchronous transmissions alternately from each station**
All EME communication occurs on specific timed cycles, and as such it is critical that the PC's time is synchronized very accurately (to within less than a second).

E2D07 (C)
What digital protocol is used by APRS? **AX.25**
AX.25 is a data link layer protocol derived from the X.25 protocol suite and designed for use by amateur radio operators.[1] It is used extensively on amateur packet radio networks.

E2D08 (A)
What type of packet frame is used to transmit APRS beacon data? **Unnumbered Information**

E2D09 (D)
Which of these digital modes has the fastest data throughput under clear communication conditions?
300 baud packet

E2D10 (C)
How can an APRS station be used to help support a public service communications activity?
An APRS station with a GPS unit can automatically transmit information to show a mobile station's position during the event

E2D11 (D)
Which of the following data are used by the APRS network to communicate your location**? Latitude and longitude**

E2D12 (A)
How does JT65 improve EME communications?
A. It can decode signals many dB below the noise floor using FEC
B. It controls the receiver to track Doppler shift
C. It supplies signals to guide the antenna to track the Moon
D. All of these choices are correct

E2D13 (A)
What type of modulation is used for JT65 contacts? **Multi-tone AFSK**
Amplitude Frequency Shift Keying

E2D14 (B)
What is one advantage of using JT65 coding? **The ability to decode signals which have a very low signal to noise ratio**

E2E Operating methods: operating HF digital modes

E2E01 (B)
Which type of modulation is common for data emissions below 30 MHz? FSK
Frequency-shift keying (FSK) is a frequency modulation scheme in which digital information is transmitted through discrete frequency changes of a carrier signal. The technology is used for communication systems such as amateur radio, caller ID and emergency broadcasts. The simplest FSK is binary FSK (BFSK).

E2E02 (A)
What do the letters FEC mean as they relate to digital operation? **Forward Error Correction**
Forward error correction (FEC) or channel coding is a technique used for controlling errors in data transmission over unreliable or noisy communication channels.

E2E03 (C)
How is the timing of JT65 contacts organized? **Alternating transmissions at 1 minute intervals**

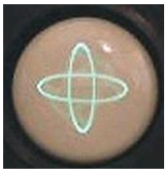

E2E04 (A)
What is indicated when one of the ellipses in an FSK crossed-ellipse display suddenly disappears? **Selective fading has occurred**

E2E05 (A)
Which type of digital mode does not support keyboard-to-keyboard operation? **Winlink**

E2E06 (C)
What is the most common data rate used for HF packet? **300 baud**

E2E07 (B)
What is the typical bandwidth of a properly modulated MFSK16 signal? **316 Hz**

E2E08 (B)
Which of the following HF digital modes can be used to transfer binary files? **PACTOR**
PACTOR is a radio modulation mode used by amateur radio operators, marine radio stations, and radio stations in isolated areas to send and receive digital information via radio. A robust network of PACTOR stations has been established to relay data between radio stations and the Internet, extending Internet access to sea based and other isolated users.https://en.wikipedia.org/wiki/PACTOR - cite_note-winlink-1
PACTOR utilizes a combination of simple FSK modulation, and the ARQ protocol for robust error detection and data throughput. Generational improvements to PACTOR include PACTOR II, PACTOR III, and PACTOR IV which are capable of higher speed transmission. PACTOR modes subsequent level 1 (P1) are not open source and therefore cannot be decoded by anyone who hasn't invested in a proprietary modem.

E2E09 (D)
Which of the following HF digital modes uses variable-length coding for bandwidth efficiency? **PSK31**

E2E10 (C)
Which of these digital modes has the narrowest bandwidth? **PSK31**

E2E11 (A)
What is the difference between direct FSK and audio FSK? **Direct FSK applies the data signal to the transmitter VFO**

E2E12 (C)
Which type of control is used by stations using the Automatic Link Enable (ALE) protocol?
Automatic

E2E13 (D)
Which of the following is a possible reason that attempts to initiate contact with a digital station on a clear frequency are unsuccessful?
A. Your transmit frequency is incorrect
B. The protocol version you are using is not the supported by the digital station
C. Another station you are unable to hear is using the frequency
D. All of these choices are correct

Radio Wave Propagation Tutorial

In order to communicate over long distances Amateur Radio Operators take advantage of the reflective characteristics of the earth's Ionosphere.

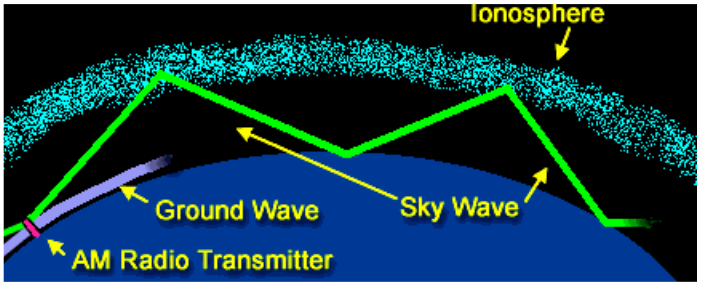

Radio waves can travel along the surface of the earth a little beyond line of site. This mode of propagation is called Ground Wave. For greater distances the signal can also be directed at the ionosphere and be reflected (bent) back to earth. Based on the takeoff angle and frequency of the transmission and the height of the ionospheric layer the signal is reflected from it can travel very long distances of up to 2500 miles in one hop. The signal can then be reflected back from the earth's surface to be reflected back again for another 2500 miles. This mode of propagation is called Sky Wave propagation.

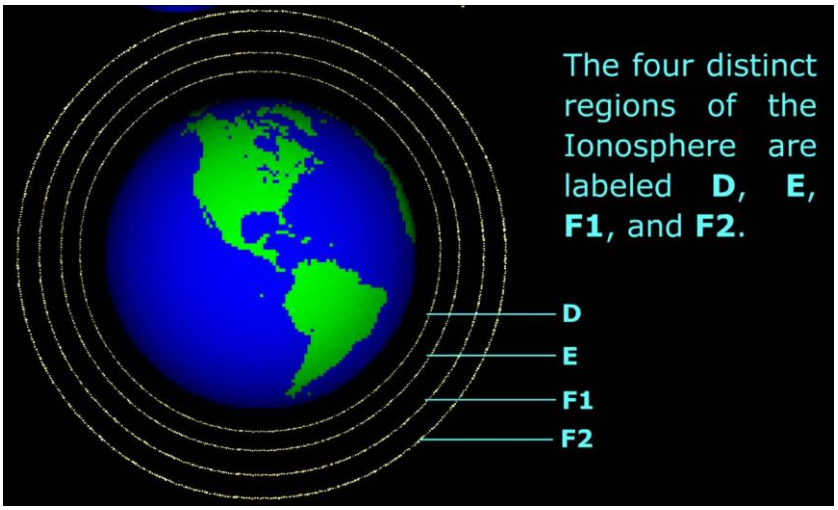

The ionosphere is comprised of 4 distinct layers that change characteristics based on the time of day and solar activity. These are the D, E, F1 and F2 layers.

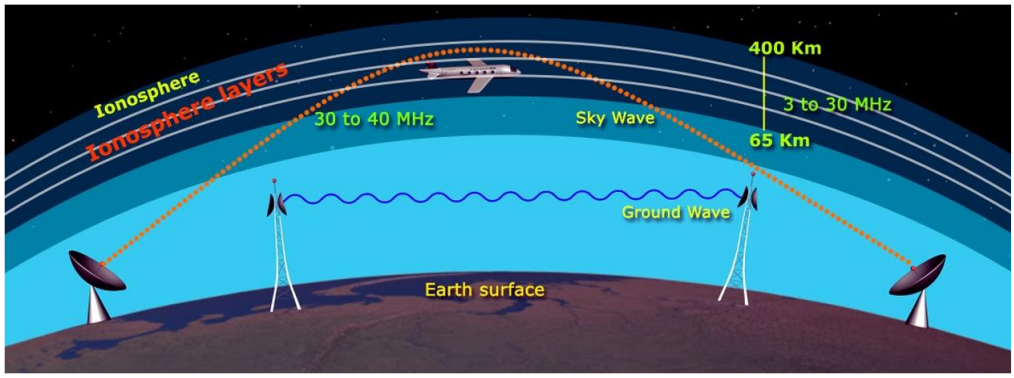

During daylight hours four layers are present. The lowest is the D layer at 30 to 60 miles above the earth surface that, during the daylight hours, absorbs the lower frequencies and does not allow them to get to the E and F layers to be reflected.

The D layer disappears shortly after sunset allowing the lower frequencies to reach the E and F layer(s) and enabling longer Sky Wave propagation.

The second layer is the E layer at 60 to 90 miles and is also a daytime layer. It enables higher angle Sky Wave propagation with somewhat limited range for lower HF frequencies, while enabling some long range single and multi-hop distance propagation for higher HF frequencies.
Note that the E layer also enables a variety of other propagation modes for higher HF through VHF frequencies. These other modes are called Sporadic E, Auroral E, and Meteor Scatter. Each has unique characteristics, varying with frequency, time of day, time of year and hemispheric location, and may enable sporadic communication of a hundred miles to multi-hop extremes of over 6000 miles.
The last layer is the F layer and is most important for long distance HF communication. During the day the F layer is composed of two sub-layers; F1at 90 to 160 miles, and F2 at 160 to over 250 miles. The daytime F1 layer is useful for long range communication for mid-HF frequencies (roughly 10-20MHz), out to distances of 1900 miles or so especially in summer. The F2 layer's characteristics (ionization) vary considerably with time of day, season and the solar cycle. The daytime F2 layer being higher allows longer range HF single hop distances out to 2500 miles. Multi-hop F layer communication is frequently possible. At night the F layer collapses into one broad layer at 190 to 250 miles. As the D and E layers dissipate at night longer range communication for the lower HF frequencies occurs. Specialized topics related to the F layer(s) are worthy of further reading; Multi-hop F layer propagation, F layer long path, and F layer gray-line propagation, and others.

Unlike Skywave, propagation in the lowest part of the atmosphere is called Tropospheric propagation and is very useful for long distance VHF and UHF and microwave communication. Radio waves in this lower region of the atmosphere are subject to scattering and refraction just as are signals in the ionosphere. But, instead of being affected by solar activity and the geomagnetics of ionospheric layers, weather conditions are more important for Tropospheric scatter and Tropospheric ducting propagation.
Tropospheric scatter at and above 50 MHz relies on refraction of the atmosphere due to temperature, pressure and moisture content and extends signal ranges farther than the visible horizon. Contacts from 60 to 310 miles are possible depending on the frequency, antenna height and gain, and on the local geography. As a special case, two stations may use rain scatter as a reflector by aiming each antenna at a common area of rain rather than aiming at each other. This may yield communication to 120 miles.

Tropospheric ducting occurs when conditions are just right to create an elevated inversion which acts similar to a waveguide and can enable long distance VHF and UHF communication out to about 900 miles or more.

Obviously, Tropospheric propagation is affected by more extreme weather events such as high pressure systems, warm and cold fronts, Chinook conditions and cyclonic conditions, each offering unique opportunities for exciting contacts.

SUBELEMENT E3 - RADIO WAVE PROPAGATION [3 Exam Questions - 3 Groups]

E3A Electromagnetic waves; Earth-Moon-Earth communications; meteor scatter; microwave tropospheric and scatter propagation; aurora propagation

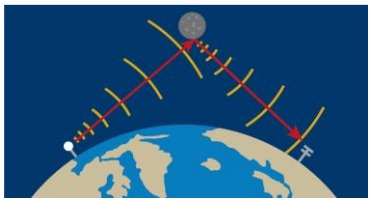

E3A01 (D)
What is the approximate maximum separation measured along the surface of the Earth between two stations communicating by Moon bounce? **12,000 miles, if the Moon is visible by both**

E3A02 (B)
What characterizes libration fading of an EME signal? **A fluttery irregular fading**
Libration fading caused by multipath effects of rough lunar surface and relative motion between the earth and the moon, It is a rapid, deep and irregular Fading of 20 dB or more

E3A03 (A)
When scheduling EME contacts, which of these conditions will generally result in the least path loss?
When the Moon is at perigee
Perigee is when the moon is closest to earth during its monthly orbit

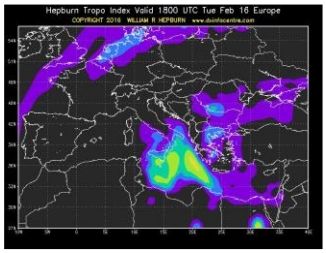

E3A04 (D)
What do Hepburn maps predict? **Probability of tropospheric propagation**

Worldwide Tropospheric Ducting Forecast

E3A05 (C)
Tropospheric propagation of microwave signals often occurs along what weather related structure?
Warm and cold fronts

E3A06 (C)
Which of the following is required for microwave propagation via rain scatter?
The rain must be within radio range of both stations
Rain scattering is purely a microwave propagation mode and is best observed around 10 GHz, but extends down to a few gigahertz; the limit being the size of the scattering particle size vs. wavelength. This mode scatters signals mostly forwards and backwards when using horizontal polarization and side-scattering with vertical polarization. Forward-scattering typically yields propagation ranges of 800 km (approx.500 miles).

E3A07 (C)
Atmospheric ducts capable of propagating microwave signals often form over what geographic feature?
Bodies of water
an atmospheric duct is a horizontal layer in the lower atmosphere in which the vertical refractive index gradients are such that radio signals are guided or ducted, tend to follow the curvature of the Earth, and experience less attenuation in the ducts than they would if the ducts were not present. The duct acts as an atmospheric dielectric waveguide.

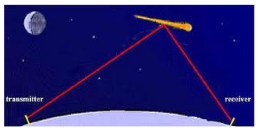

E3A08 (A)
When a meteor strikes the Earth's atmosphere, a cylindrical region of free electrons is formed at what layer of the ionosphere? **The E layer**

E3A09 (C)
Which of the following frequency range is most suited for meteor scatter communications?
28 MHz - 148 MHz

E3A10 (B)
Which type of atmospheric structure can create a path for microwave propagation?
Temperature inversion

E3A11 (B)
What is a typical range for tropospheric propagation of microwave signals? **100 miles to 300 miles**

E3A12 (C)
What is the cause of auroral activity? **The interaction in the E layer of charged particles from the Sun with the Earth's magnetic field**

E3A13 (A)
Which emission mode is best for aurora propagation? **CW**

E3A14 (B)
From the contiguous 48 states, in which approximate direction should an antenna be pointed to take maximum advantage of aurora propagation? **North**

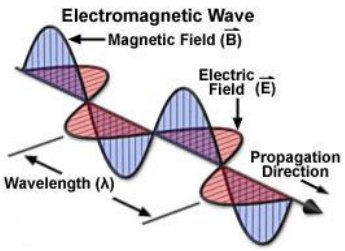

E3A15 (C)
What is an electromagnetic wave? **A wave consisting of an electric field and a magnetic field oscillating at right angles to each other**

E3A16 (D)
Which of the following best describes electromagnetic waves traveling in free space? **Changing electric and magnetic fields propagate the energy**

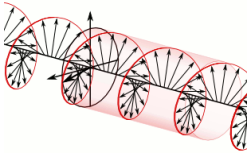

E3A17 (B)
What is meant by circularly polarized electromagnetic waves? **Waves with a rotating electric field**

E3B Transequatorial propagation; long path; gray-line; multi-path; ordinary and extraordinary waves; chordal hop, sporadic E mechanisms

E3B01 (A)
What is transequatorial propagation? **Propagation between two mid-latitude points at approximately the same distance north and south of the magnetic equator**
There were two distinctly different types of TEP that can occur:

1. ***The first type occurs during the late afternoon and early evening hours and is generally limited to distances of 5,000- 6,000 miles. Signals propagated by this mode are limited to the low VHF band (<60 MHz), are of high signal strength and suffer moderate distortion (due to multipath). Single sideband voice communications are possible with this mode.***
2. ***The second type of TEP occurs from around 1900 to 2300 hours local time. Contacts can be made at 144 MHz, and even very rarely on 432 MHz.. The signal strength is moderately high, but subject to intense rapid fading, making Morse Code the only possible communication mode.***

E3B02 (C)
What is the approximate maximum range for signals using transequatorial propagation? **5000 miles**

E3B03 (C)
What is the best time of day for transequatorial propagation? **Afternoon or early evening**

E3B04 (B)
What is meant by the terms extraordinary and ordinary waves? **Independent waves created in the ionosphere that are elliptically polarized**
Elliptical polarization is the polarization of electromagnetic radiation such that the tip of the electric field vector describes an ellipse in any fixed plane intersecting, and normal to, the direction of propagation.

E3B05 (C)
Which amateur bands typically support long-path propagation? **160 meters to 10 meters**

E3B06 (B)
Which of the following amateur bands most frequently provides long-path propagation? **20 meters**

E3B07 (D)
Which of the following could account for hearing an echo on the received signal of a distant station?
Receipt of a signal by more than one path
This could be a long path signal traveling around the world or a reflected signal

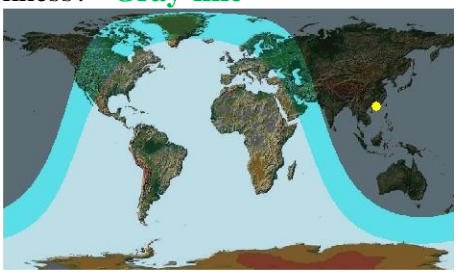

E3B08 (D)
What type of HF propagation is probably occurring if radio signals travel along the terminator between daylight and darkness? **Gray-line**

E3B09 (A)
At what time of year is Sporadic E propagation most likely to occur? **Around the solstices, especially the summer solstice**
The summer solstice occurs when the tilt of a planet's semi-axis, in either northern or southern hemispheres, is most inclined toward the star that it orbits. Earth's maximum axial tilt toward the Sun is 23° 26'.

E3B10 (B)
What is the cause of gray-line propagation? **At twilight and sunrise, D-layer absorption is low while E-layer and F-layer propagation remains high**

E3B11 (D)
At what time of day is Sporadic-E propagation most likely to occur? **Any time**

E3B12 (B)
What is the primary characteristic of chordal hop propagation? **Successive ionospheric reflections without an intermediate reflection from the ground**

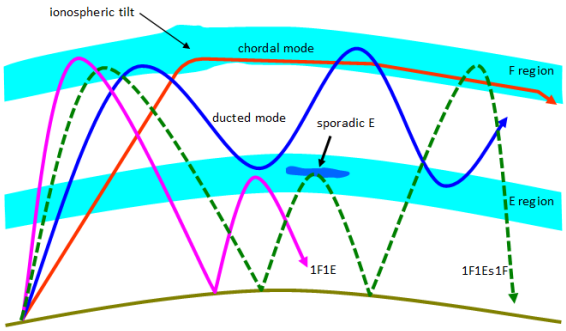

CHORDAL HOP is where the signal bounces from the upper ionosphere without sufficient strength to return to earth. The signal becomes 'trapped' between the lower and upper levels of the ionosphere and bounces, or hops, within the ionosphere. Eventually, the signal strikes the upper layers at an angle sufficient to allow it penetrate the lower levels of the ionosphere and return to earth.

E3B13 (A)
Why is chordal hop propagation desirable? **The signal experiences less loss along the path compared to normal skip propagation**
The advantage of chordal hopping is that the signal suffers much less attenuation than if it were to return to earth each time before bouncing to the higher ionospheric levels.

E3B14 (C)
What happens to linearly polarized radio waves that split into ordinary and extraordinary waves in the ionosphere? **They become elliptically polarized**
For the ordinary wave, the E-field accelerates electrons parallel to the magnetic field, which means that the magnetic field has no influence - a magnetic field only imposes a force on charged particles moving perpendicular to the field.

For the extraordinary wave, the E-field of the incident radiation accelerates the free electrons normal to the magnetic field, which then exerts a force on the electrons and so modifies the electronic motion. This causes the ionospheric refractive index for the extraordinary wave to be different from that of the ordinary wave, and also to vary according to the magnetic field.

The different refractive indices of the two component waves, meaning different propagation velocities, causes a progressive phase shift between the two components. If this phase shift becomes 90 degrees, then the initial 100% linearly polarized wave have been turned into a 100% circularly polarized wave. For smaller - or larger - differential phase shift, the wave in general becomes elliptically polarized.

E3C Radio-path horizon; less common propagation modes; propagation prediction techniques and modeling; space weather parameters and amateur radio

E3C01 (B)
What does the term ray tracing describe in regard to radio communications? **Modeling a radio wave's path through the ionosphere**

E3C02 (A)
What is indicated by a rising A or K index? **Increasing disruption of the geomagnetic field**

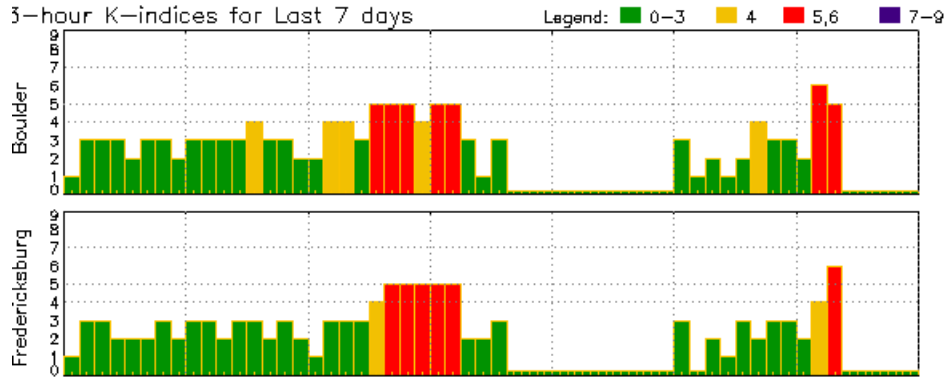

The Station A and K indices show the fluctuations in the magnetic field, tied to specific geographic locations. The indices have a range from 0 to 9 and are directly related to the maximum amount of fluctuation (relative to a quiet day) in the geomagnetic field over a three-hour interval.

E3C03 (B)
Which of the following signal paths is most likely to experience high levels of absorption when the A index or K index is elevated? **Polar paths**

E3C04 (C)
What does the value of Bz (B sub Z) represent? **Direction and strength of the interplanetary magnetic field**
When B_z is south, that is, opposite Earth's magnetic field, the two fields link up," Southward B_z's often herald widespread auroras, triggered by solar wind gusts or coronal mass ejections that are able to inject energy into our planet's magnetosphere.

E3C05 (A)
What orientation of Bz (B sub z) increases the likelihood that incoming particles from the Sun will cause disturbed conditions? **Southward**

E3C06 (A)
By how much does the VHF/UHF radio horizon distance exceed the geometric horizon?
By approximately 15 percent of the distance

E3C07 (D)
Which of the following descriptors indicates the greatest solar flare intensity? **Class X**
Solar flares are giant explosions on the sun that send energy, light and high speed particles into space. These flares are often associated with solar magnetic storms known as coronal mass ejections (CMEs). The biggest flares are known as "X-class flares" based on a classification system that divides solar flares according to their strength. The smallest ones are A-class (near background levels), followed by B, C, M and X. Similar to the Richter scale for earthquakes, each letter represents a 10-fold increase in energy output. So an X is ten times an M and 100 times a C. Within each letter class there is a finer scale from 1 to 9. The biggest X-class flares are by far the largest explosions in the solar system. Loops tens of times the size of Earth leap up off the sun's surface when the sun's magnetic fields cross over each other and reconnect. In the biggest events, this reconnection process can produce as much energy as a billion hydrogen bombs.

E3C08 (A)
What does the space weather term G5 mean? **An extreme geomagnetic storm**

E3C09 (C)
How does the intensity of an X3 flare compare to that of an X2 flare? **Twice as great**

E3C10 (B)
What does the 304A solar parameter measure? **UV emissions at 304 angstroms, correlated to solar flux index**
The angstrom is a unit of length equal to 10−10 m or 0.1 nm. This is a light wavelength in the infrared region.

E3C11 (C)
What does VOACAP software model? **HF propagation**

E3C12 (C)
How does the maximum distance of ground-wave propagation change when the signal frequency is increased? **It decreases**

E3C13 (A)
What type of polarization is best for ground-wave propagation? **Vertical**

E3C14 (D)
Why does the radio-path horizon distance exceed the geometric horizon? **Downward bending due to density variations in the atmosphere**

E3C15 (B)
What might a sudden rise in radio background noise indicate? **A solar flare has occurred**

SUBELEMENT E4 - AMATEUR PRACTICES [5 Exam Questions - 5 Groups]

E4A Test equipment: analog and digital instruments; spectrum and network analyzers, antenna analyzers; oscilloscopes; RF measurements; computer aided measurements

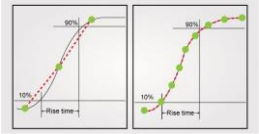

E4A01 (C)
Which of the following parameter determines the bandwidth of a digital or computer-based oscilloscope?
Sampling rate

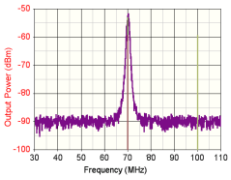

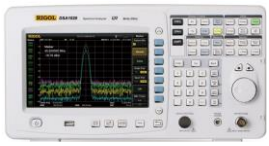

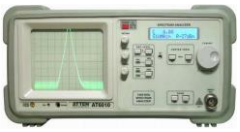

E4A02 (B)
Which of the following parameters would a spectrum analyzer display on the vertical and horizontal axes?
RF amplitude and frequency

E4A03 (B)
Which of the following test instrument is used to display spurious signals and/or intermodulation distortion products in an SSB transmitter? **A spectrum analyzer**

E4A04 (A)
What determines the upper frequency limit for a computer soundcard-based oscilloscope program?
Analog-to-digital conversion speed of the soundcard

E4A05 (D)
What might be an advantage of a digital vs an analog oscilloscope?
A. Automatic amplitude and frequency numerical readout
B. Storage of traces for future reference
C. Manipulation of time base after trace capture
D. All of these choices are correct

E4A06 (A)
What is the effect of aliasing in a digital or computer-based oscilloscope? **False signals are displayed**
Aliasing is a signal processing term. Aliasing occurs when a system is measured at an insufficient sampling rate. Aliasing occurs when you sample a signal (anything which repeats a cycle over time) too slowly and obtain an incorrect frequency and/or amplitude as a result.

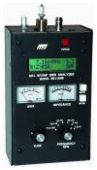

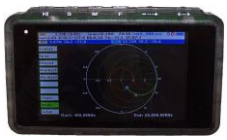

E4A07 (B)
Which of the following is an advantage of using an antenna analyzer compared to an SWR bridge to measure antenna SWR? **Antenna analyzers do not need an external RF source**

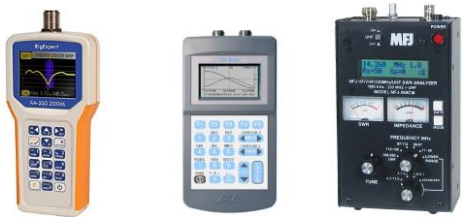

E4A08 (D)
Which of the following instrument would be best for measuring the SWR of a beam antenna?
An antenna analyzer

E4A09 (B)
When using a computer's soundcard input to digitize signals, what is the highest frequency signal that can be digitized without aliasing? **One-half the sample rate**

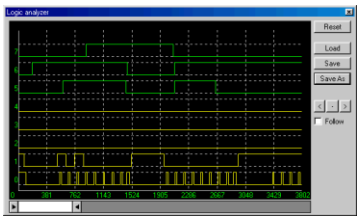

E4A10 (D)
Which of the following displays multiple digital signal states simultaneously? **Logic analyzer**

E4A11 (A)
Which of the following is good practice when using an oscilloscope probe? **Keep the signal ground connection of the probe as short as possible**
Extended leads look like inductance and can cause measurement errors of RF signals.

E4A12 (B)
Which of the following procedures is an important precaution to follow when connecting a spectrum analyzer to a transmitter output? **Attenuate the transmitter output going to the spectrum analyzer**

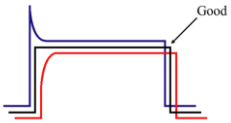

E4A13 (A)
How is the compensation of an oscilloscope probe typically adjusted? **A square wave is displayed and the probe is adjusted until the horizontal portions of the displayed wave are as nearly flat as possible**

E4A14 (D)
What is the purpose of the prescaler function on a frequency counter? **It divides a higher frequency signal so a low-frequency counter can display the input frequency**

E4A15 (C)
What is an advantage of a period-measuring frequency counter over a direct-count type?
It provides improved resolution of low-frequency signals within a comparable time period
In the period measurement mode the incoming signal becomes the gate control and the time base is counted for the period of time the gate is open. For a one hertz signal and a one MHz time base the one hertz signal can be measures with one micro hertz resolution.

E4B Measurement technique and limitations: instrument accuracy and performance limitations; probes; techniques to minimize errors; measurement of "Q"; instrument calibration; S parameters; vector network analyzers

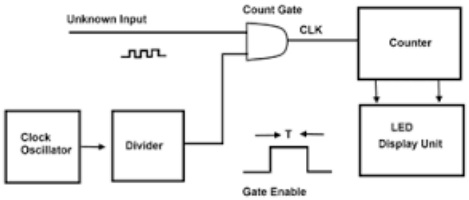

E4B01 (B)
Which of the following factors most affects the accuracy of a frequency counter? **Time base accuracy**

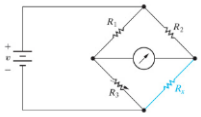

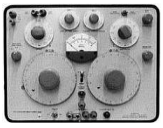

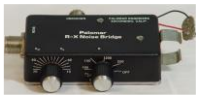

E4B02 (C)
What is an advantage of using a bridge circuit to measure impedance? **It is very precise in obtaining a signal null**

E4B03 (C)
If a frequencies counter with a specified accuracy of **+/- 1.0 ppm** reads 146,520,000 Hz, what is the most the actual frequency being measured could differ from the reading? **146.52 Hz**

0.000,001 x 146,520,000 Hz or 146.52 Hz

E4B04 (A)
If a frequency counter with a specified accuracy of **+/- 0.1 ppm** reads 146,520,000 Hz, what is the most the actual frequency being measured could differ from the reading? **14.652 Hz**

0.000,000,1 x 146,520,000 Hz or 14.652Hz

E4B05 (D)
If a frequency counter with a specified accuracy of **+/- 10 ppm** reads 146,520,000 Hz, what is the most the actual frequency being measured could differ from the reading? **1465.20 Hz**

0.000,01 x 146,520,000 Hz or 1465.20 Hz

E4B06 (D)
How much power is being absorbed by the load when a directional power meter connected between a transmitter and a terminating load reads 100 watts forward power and 25 watts reflected power? **75 watts**

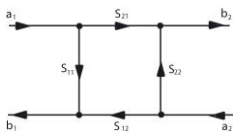

E4B07 (A)
What do the subscripts of S parameters represent? **The port or ports at which measurements are made**

S11 = Input VSWR or impedance
S12 = Gain/Loss from input to output port
S22 = Output VSWR or Impedance
S21 = Gain/loss from the output to the input

E4B08 (C)
Which of the following is a characteristic of a good DC voltmeter? **High impedance input**
A voltmeter with high input impedance will not load the circuit being measured and will provide a more accurate representation of circuit performance.

E4B09 (D)
What is indicated if the current reading on an RF ammeter placed in series with the antenna feed line of a transmitter increases as the transmitter is tuned to resonance? **There is more power going into the antenna**

E4B10 (B)
Which of the following describes a method to measure intermodulation distortion in an SSB transmitter?
Modulate the transmitter with two non-harmonically related audio frequencies and observe the RF output with a spectrum analyzer

E4B11 (D)
How should an antenna analyzer be connected when measuring antenna resonance and feed point impedance?
Connect the antenna feed line directly to the analyzer's connector
When measuring antennas with an antenna analyzer make sure you short the antenna feedline center conductor to the ground side of the antenna connector to prevent static charges from damaging the antenna analyzer.

E4B12 (A)
What is the significance of voltmeter sensitivity expressed in ohms per volt? **The full scale reading of the voltmeter multiplied by its ohms per volt rating will indicate the input impedance of the voltmeter**
A 20,000 ohm per volt voltmeter will present a 200k Ohm circuit load on the measured circuit when on its 10 volt Full scale range.

E4B13 (C)
Which S parameter is equivalent to forward gain? **S21**

E4B14 (B)
What happens if a dip meter is too tightly coupled to a tuned circuit being checked?
A less accurate reading result
Because the close proximity of the grid dip meter coil to the circuit being measured will change the inductance in the circuit being measured and create a resonant frequency error.

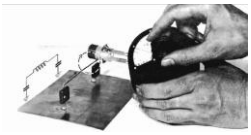
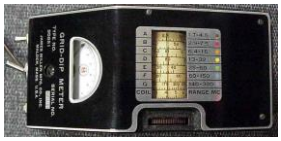
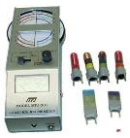

E4B15 (C)
Which of the following can be used as a relative measurement of the Q for a series-tuned circuit?
The bandwidth of the circuit's frequency response

E4B16 (A)
Which S parameter represents return loss or SWR? **S11**
See answer to E4B07.

E4B17 (B)
What three test loads are used to calibrate a standard RF vector network analyzer?
Short circuit, open circuit, and 50 ohms

E4C Receiver performance characteristics, phase noise, noise floor, image rejection, MDS, signal-to-noise-ratio; selectivity; effects of SDR receiver non-linearity

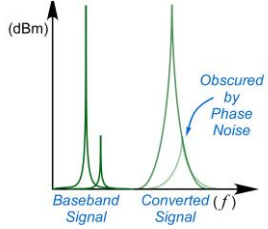

E4C01 (D)
What is an effect of excessive phase noise in the local oscillator section of a receiver?
It can cause strong signals on nearby frequencies to interfere with reception of weak signals

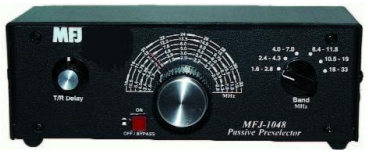

E4C02 (A)
Which of the following portions of a receiver can be effective in eliminating image signal interference?
A front-end filter or pre-selector

E4C03 (C)
What is the term for the blocking of one FM phone signal by another, stronger FM phone signal?
Capture effect

E4C04 (D)
How is the noise figure of a receiver defined? **The ratio in dB of the noise added by the receiver or amplifier to the theoretical minimum noise**
Noise figure (NF) and noise factor (F) are measures of degradation of the signal-to-noise ratio (SNR), caused by components in a radio frequency (RF) signal chain. It is a number by which the performance of an amplifier or a radio receiver can be specified, with lower values indicating better performance.

E4C05 (B)
What does a value of -174 dBm / Hz represent with regard to the noise floor of a receiver? **The theoretical noise at the input of a perfect receiver at room temperature**

E4C06 (D)
A CW receiver with the AGC off has an equivalent input noise power density of -174 dBm/Hz. What would be the level of an unmodulated carrier input to this receiver that would yield an audio output SNR of 0 dB in a 400 Hz noise bandwidth? **-148 dBm**
The level with a 400 Hz receiver bandwidth is the dB differences between a one hertz bandwidth and the 400 Hz bandwidth:
dB=10 log 400/1 or 26 dB higher than the noise in a 1 HZ bandwidth or -174 +26 or -148dBm .

E4C07 (B)
What does the MDS of a receiver represent? **The minimum discernible signal**
The smallest signal you can pick out of the background / thermal noise.

E4C08 (C)
An SDR receiver is overloaded when input signals exceed what level? **The maximum count value of the analog-to-digital converter**

E4C09 (C)
Which of the following choices is a good reason for selecting a high frequency for the design of the IF in a conventional HF or VHF communications receiver? **Easier for front-end circuitry to eliminate image responses**

E4C10 (B)
Which of the following is a desirable amount of selectivity for an amateur RTTY HF receiver?
300 Hz

E4C11 (B)
Which of the following is a desirable amount of selectivity for an amateur SSB phone receiver?
2.4 kHz

E4C12 (D)
What is an undesirable effect of using too wide a filter bandwidth in the IF section of a receiver?
Undesired signals may be heard
And the signal to noise of the received signal has a lower signal to noise ratio

E4C13 (C)
How does a narrow-band roofing filter affect receiver performance? **It improves dynamic range by attenuating strong signals near the receive frequency**
A roofing filter is a filter inserted just before the IF amplifier stages or just after the first IF amplifier stage to reduce IF amplifier overloading from undesired signals.

E4C14 (D)
What transmit frequency might generate an image response signal in a receiver tuned to 14.300 MHz and which uses a 455 kHz IF frequency? **15.210 MHz**
The Local Oscillator signal would be 455 KHz higher than the receive frequency, or 13,755 Mhz. A signal 455 KHz above this LO Frequency would also produce a 455 KHz if output or 13.755MHz + .455KHz or 15.210 MHz

E4C15 (D)
What is usually the primary source of noise that is heard from an HF receiver with an antenna connected?
Atmospheric noise

E4C16 (A)
Which of the following is caused by missing codes in an SDR receiver's analog-to-digital converter?
Distortion

E4C17 (D)
Which of the following has the largest effect on an SDR receiver's linearity? **Analog-to-digital converter sample width in bits**

E4D Receiver performance characteristics: blocking dynamic range; intermodulation and cross-modulation interference; 3rd order intercept; desensitization; preselector

E4D01 (A)
What is meant by the blocking dynamic range of a receiver? **The difference in dB between the noise floor and the level of an incoming signal which will cause 1 dB of gain compression**

E4D02 (A)
Which of the following describes two problems caused by poor dynamic range in a communications receiver? **Cross-modulation of the desired signal and desensitization from strong adjacent signals**

E4D03 (B)
How can intermodulation interference between two repeaters occur? **When the repeaters are in close proximity and the signals mix in the final amplifier of one or both transmitters**
This is why circulators are recommended in repeater antenna lines. Circulators block signals from getting back to the transmitter circuits from the antenna.

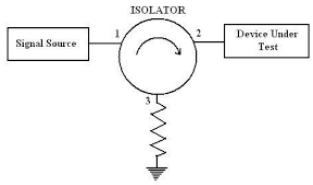

E4D04 (B)
Which of the following may reduce or eliminate intermodulation interference in a repeater caused by another transmitter operating in close proximity? **A properly terminated circulator at the output of the transmitter**

E4D05 (A)
What transmitter frequencies would cause an intermodulation-product signal in a receiver tuned to 146.70 MHz when a nearby station transmits on 146.52 MHz? **146.34 MHz and 146.61 MHz**
1. First intermodulation product is: $I_{mod} = 2F_1 - f_2$
$146.70 = 2(146.52) - f_2$ *or* $146.70 - f_2$ *or* $146.7 - 293.04 = - f_2$ *or* $-146.34 = - f_2$ *or* $f_2 = 146.34$ MHz
2. Second intermodulation product is: $I_{mod} = F_1 - 2f_2$
$146.70 = 146.52 - 2 f_2$ *or* $146.70 + 145.52 = 2 f_2$ *or* $293.22 = 2 f_2$ *or* $f_2 = 146.61$ MHz

E4D06 (D)
What is the term for unwanted signals generated by the mixing of two or more signals?
Intermodulation interference
Frequently reffered to as intermodulation products

E4D07 (D)
Which describes the most significant effect of an off-frequency signal when it is causing cross-modulation interference to a desired signal? **The off-frequency unwanted signal is heard in addition to the desired signal**

E4D08 (C)
What causes intermodulation in an electronic circuit?
Nonlinear circuits or devices
This can be a diode or a rusty joint on an antenna or antenna support structure or any other poor connection acting like a diode.

E4D09 (C)
What is the purpose of the preselector in a communications receiver? **To increase rejection of unwanted signals**

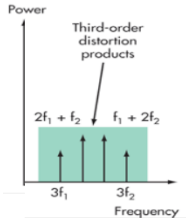

E4D10 (C)
What does a third-order intercept level of 40 dBm mean with respect to receiver performance?
A pair of 40 dBm signals will theoretically generate a third-order intermodulation product with the same level as the input signals
.A pair of signals as they are increased together will produce a third order intercept products. The third order signal increases at faster rate (3:1) than when the two test signals are increased. When the third order signal rises to the level of the test signals this is considered the third order intercept point and is expressed in dBm.

Table 1 – Intermodulation Products

1st Order	f1,	f2	100 kHz	101 kHz
2nd Order	f1+f2,	f2-f1	201 kHz	1 kHz
3rd Order	2f1-f2,	2f2-f1	99 kHz	102 kHz
	2f1+f2,	2f2+f1	301 kHz	302 kHz
4th Order	2f2+2f1,	2f2-2f1	402 kHz	2 kHz
5th Order	3f1-2f2,	3f2-2f1	98 kHz	103 kHz
	3f1+2f2,	3f2+2f1	502 kHz	503 kHz
Etc.				

E4D11 (A)
Why are third-order intermodulation products created within a receiver of particular interest compared to other products? **The third-order product of two signals which are in the band of interest is also likely to be within the band**

E4D12 (A)
What is the term for the reduction in receiver sensitivity caused by a strong signal near the received frequency? **Desensitization**
Desensitization is the loss of sensitivity of a receiver caused by a strong nearby signal(s) that overload the receiver input.

E4D13 (B)
Which of the following can cause receiver desensitization? **Strong adjacent channel signals**
*Adjacent**-channel interference (ACI) is interference caused by extraneous power from a** signal **in an** adjacent **channel.***

E4D14 (A)
Which of the following is a way to reduce the likelihood of receiver desensitization?
Decrease the RF bandwidth of the receiver
This means at the RF input stage not the IF which is where Band Width reduction filters are normally placed. This can be accomplished with an RF Preselector.

E4E Noise suppression: system noise; electrical appliance noise; line noise; locating noise sources; DSP noise reduction; noise blankers; grounding for signals

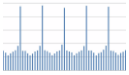

E4E01 (A)
Which of the following types of receiver noise can often be reduced by use of a receiver noise blanker?
Ignition noise

E4E02 (D)
Which of the following types of receiver noise can often be reduced with a DSP noise filter?
A. Broadband white noise
B. Ignition noise
C. Power line noise
D. All of these choices are correct
DSP is Digital Signal Processing.

E4E03 (B)
Which of the following signals might a receiver noise blanker be able to remove from desired signals?
Signals which appear across a wide bandwidth
A noise blanker is a device that detects pulses and blocks the signal during the time of each pulse. A noise blanker becomes more effective at larger bandwidths.

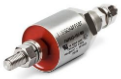

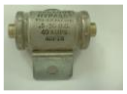

E4E04 (D)
How can conducted and radiated noise caused by an automobile alternator be suppressed?
By connecting the radio's power leads directly to the battery and by installing coaxial capacitors in line with the alternator leads

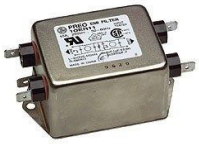

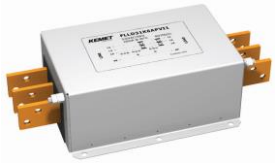

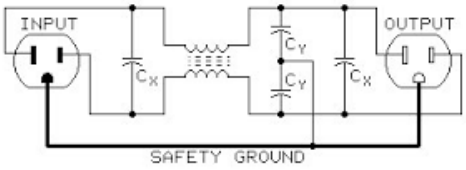

E4E05 (B)
How can noise from an electric motor be suppressed? **By installing a brute-force AC-line filter in series with the motor leads**

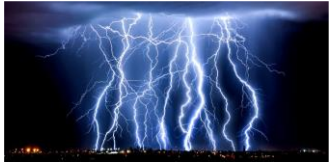

E4E06 (B)
What is a major cause of atmospheric static? **Thunderstorms**

E4E07 (C)
How can you determine if line noise interference is being generated within your home**?** **By turning off the AC power line main circuit breaker and listening on a battery operated radio**

E4E08 (A)
What type of signal is picked up by electrical wiring near a radio antenna? **A common-mode signal at the frequency of the radio transmitter**

E4E09 (C)
What undesirable effect can occur when using an IF noise blanker? **Nearby signals may appear to be excessively wide even if they meet emission standards**

E4E10 (D)
What is a common characteristic of interference caused by a touch controlled electrical device?
A. The interfering signal sounds like AC hum on an AM receiver or a carrier modulated by 60 Hz hum on a SSB or CW receiver
B. The interfering signal may drift slowly across the HF spectrum
C. The interfering signal can be several kHz in width and usually repeats at regular intervals across a HF band
D. All of these choices are correct

E4E11 (B)
Which is the most likely cause if you are hearing combinations of local AM broadcast signals within one or more of the MF or HF ham bands? **Nearby corroded metal joints are mixing and re-radiating the broadcast signals**

E4E12 (A)
What is one disadvantage of using some types of automatic DSP notch-filters when attempting to copy CW signals? **A DSP filter can remove the desired signal at the same time as it removes interfering signals**

E4E13 (D)
What might be the cause of a loud roaring or buzzing AC line interference that comes and goes at intervals?
A. Arcing contacts in a thermostatically controlled device
B. A defective doorbell or doorbell transformer inside a nearby residence
C. A malfunctioning illuminated advertising display
D. All of these choices are correct

E4E14 (C)
What is one type of electrical interference that might be caused by the operation of a nearby personal computer? **The appearance of unstable modulated or unmodulated signals at specific frequencies**

E4E15 (B)
Which of the following can cause shielded cables to radiate or receive interference?
Common mode currents on the shield and conductors

E4E16 (B)
What current flows equally on all conductors of an unshielded multi-conductor cable?
Common-mode current

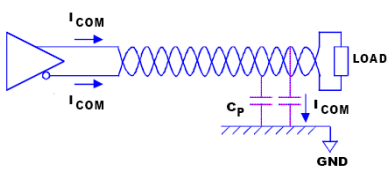

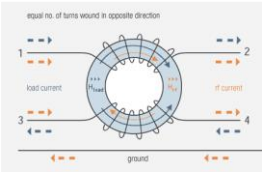

Common mode currents can be reduced with shielded cables or by twisting the wires or with toroids.

SUBELEMENT E5 - ELECTRICAL PRINCIPLES [4 Exam Questions - 4 Groups]

E5A Resonance and Q: characteristics of resonant circuits: series and parallel resonance; definitions and effects of Q; half-power bandwidth; phase relationships in reactive circuits

E5A01 (A)
What can cause the voltage across reactances in series to be larger than the voltage applied to them?
Resonance

E5A02 (C)
What is resonance in an electrical circuit? **The frequency at which the capacitive reactance equals the inductive reactance**
Resonance is when the inductive reactance and capacitive reactance are equal. In this condition the current flowing in the circuit is limited only by the circuit resistance.

E5A03 (D)
What is the magnitude of the impedance of a series RLC circuit at resonance?
Approximately equal to circuit resistance

E5A04 (A)
What is the magnitude of the impedance of a circuit with a resistor, an inductor and a capacitor all in parallel, at resonance? **Approximately equal to circuit resistance**

E5A05 (B)
What is the magnitude of the current at the input of a series RLC circuit as the frequency goes through resonance? **Maximum**
Because at resonance the current flowing in the circuit is limited only by the circuit resistance.

E5A06 (B)
What is the magnitude of the circulating current within the components of a parallel LC circuit at resonance?
It is at a maximum

E5A07 (A)
What is the magnitude of the current at the input of a parallel RLC circuit at resonance? **Minimum**
At resonance the current from the inductor charges the capacitor on on half of the cycle and the capacitor charges the inductor on the othe half cycle.

E5A08 (C)
What is the phase relationship between the current through and the voltage across a series resonant circuit at resonance? **The voltage and current are in phase**

E5A09 (C)
How is the Q of an RLC parallel resonant circuit calculated? **Resistance divided by the reactance of either the inductance or capacitance**

E5A10 (A)
How is the Q of an RLC series resonant circuit calculated? **Reactance of either the inductance or capacitance divided by the resistance**

$Q = X_L / R$ *or* $Q = X_C / R$

E5A11 (C)
What is the half-power bandwidth of a parallel resonant circuit that has a resonant frequency of 7.1 MHz and a Q of 150? **47.3 kHz**

BW= Frequency / Q or 7100 KHz/150 or 47.3 KHz

E5A12 (C)
What is the half-power bandwidth of a parallel resonant circuit that has a resonant frequency of 3.7 MHz and a Q of 118? **31.4 kHz**

BW= Frequency / Q or 3700 KHz/118 or 31.356

E5A13 (C)
What is an effect of increasing Q in a resonant circuit? **Internal voltages and circulating currents increase**

E5A14 (C)
What is the resonant frequency of a series RLC circuit if R is 22 ohms, L is 50 microhenrys and C is 40 picofarads? **3.56 MHz**

$F_{(resonance\ in\ MHz)} = 1{,}000 / (2\pi\sqrt{(L \times C)})$ *where Inductance is in micro-henries and capacitance is in picofarads:*

$F_{(resonance)} = 1{,}000 / (2\pi\sqrt{(L \times C)})$ *or* $1{,}000 / (6.28\sqrt{(50 \times 40)})$ *or 3.56 MHz*

E5A15 (A)
Which of the following can increase Q for inductors and capacitors? **Lower losses**

E5A16 (D)
What is the resonant frequency of a parallel RLC circuit if R is 33 ohms, L is 50 microhenrys and C is 10 picofarads? **7.12 MHz**

$F_{(resonance)} = 1{,}000 / (2\pi\sqrt{(L \times C)}) = 1{,}000 / (6.28'\sqrt{(50 \times 10)}) = 7.121$ *MHz*

E5A17 (A)
What is the result of increasing the Q of an impedance-matching circuit? **Matching bandwidth is decreased**

E5B Time constants and phase relationships: RLC time constants; definition; time constants in RL and RC circuits; phase angle between voltage and current; phase angles of series RLC; phase angle of inductance vs susceptance; admittance and susceptance

Time Constant Tutorial

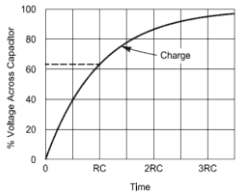

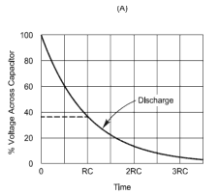

When a voltage is applied to a capacitor through a resistance (all circuits have resistance) it takes time for the voltage across the capacitor to reach the applied voltage. At the instant the voltage is applied the current in the circuit is at a maximum limited only by the circuit resistance. As time passes the voltage across the capacitor rises and the current decreases until the capacitor charge reaches the applied voltage at which point the current goes to zero.

The voltage across the capacitor will rise to 63.2 % of the applied voltage in one time constant. The time constant in seconds is calculated by multiplying the resistance in megohms by the capacitance in microfarads.

TC= R(ohms) x C(farads) or in terms of more common values --TC= R (megohms) x C(microfarads)

For example, 100 volts applied to 1µF capacitor with a series one megohm resistor will charge to 63.2 volts in one second. Remember that TC= R (megohms) x C(microfarads) or TC= 1x1 or 1 second and the charge after 1 time constant will be 63.2% of the applied 100 volts, or 63.2 volts

E5B01 (B)

What is the term for the time required for the capacitor in an RC circuit to be charged to 63.2% of the applied voltage? **One time constant**

Time Constants	*Charge % of applied voltage*	*Discharge % of starting voltage*
1	*63.2%*	*36.8%*
2	*86.5%*	*13.5 %*
3	*95.0%*	*5%*
4	*98.2%*	*1.8%*
5	*99.3%*	*.7%*

E5B02 (D)

What is the term for the time it takes for a charged capacitor in an RC circuit to discharge to 36.8% of its initial voltage? **One time constant**

One time constant discharge would be 100% - 63.2% or 36.8%

E5B03 (B)

What happens to the phase angle of a reactance when it is converted to a susceptance? **The sign is reversed**

Therefore the phase angle for inductive admittance will be negative and the phase angle for capacitive admittance will be positive

E5B04 (D)

What is the time constant of a circuit having two 220 microfarad capacitors and two 1 megohm resistors, all in parallel? **220 seconds**

TC (seconds) = R (megohms) x C (microfarads) TC =(1/2) x (220 x 2)
TC= 0.5 x 440
TC= 220 seconds

Remember that capacitors in parallel add and resistors of equal value in parallel are equal to one resistor divided by the number of resistors.

E5B05 (D)
What happens to the magnitude of a reactance when it is converted to a susceptance? **The magnitude of the susceptance is the reciprocal of the magnitude of the reactance**

E5B06 (C)
What is susceptance? **The inverse of reactance**

Y (admittance) = 1/Z
G (conductance) = 1/R
B_L (Inductive Susceptance) = 1/(2πFL)
B_C (Capacitive Susceptance) = 2πFC

Trigonometry Tutorial

For a number of problems associated with electronics involving series circuits of resistance and reactance in the Extra class Exam you will need a basic understanding of trigonometry. The problems center on a right triangle (that is a triangle that has one angle that is 90° and the sum of the remaining two angles is equal to 90°). Using trigonometric functions if we know two sides, or an angle (other than the 90°angle) and one side of the triangle we can calculate the remaining angles and dimensions.

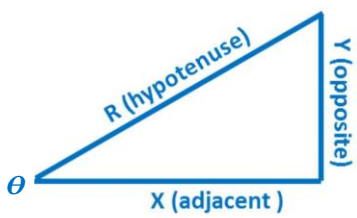

The sides of the triangle are given names from the rectangular coordinate system with the horizontal side called X (also called the Adjacent side) and the vertical side is called Y (also called the opposite side) and the side connecting the X and Y sides is called the Hypotenuse called R in this example If two of the three sides are known the third side can be found using the following equation:

$$\text{Hypotenuse} = \sqrt{(X^2+Y^2)}$$

Examples:

If X=3 and Y=4 then R=5 $H = \sqrt{(3^2 + 4^2)}$ *or* $H = \sqrt{25}$ *or Hypotenuse = 5*
If X=5 and Y=10 then R=11.18 $H = \sqrt{(5^2 + 10^2)}$ *or* $H = \sqrt{125}$ *or Hypotenuse = 11.18*
If X=153 and Y=52 then R=161.6 $H = \sqrt{(153^2 + 52^2)}$ *or* $H = \sqrt{26{,}113}$ *or Hypotenuse = 161.6*
If X=50 and Y=100 then R=111.80 $H = \sqrt{(50^2 + 100^2)}$ *or* $H = \sqrt{12{,}500}$ *or Hypotenuse = 111.8*

There are three trigonometric functions that can be used to calculate the angle θ between X and R and between Y and R. They are Sine, Cosine and Tangent to solve for the angle between the X side and the R side.

Sine of θ = Y / R
Cosine of θ = X / R
Tangent of θ = Y / X

Example 1:
To find the angle, θ for a triangle with side X value of 3 and a side Y value of 6:

Tangent of θ = 6 / 3 or 2.00. To find the angle enter 2 into your calculator and press the Arc Tan key which will show you the angle represented by the tangent value, in this case 2.00. The Arc Tan of 2 is 63.43°.

Example 2:
To find the angle, Θ for a triangle with a side X value of 3 and a side Y value of 4:

Tangent of Θ = 4 / 3 or 1.333 To find the angle enter 1.333 into your calculator and press the Arc Tan(or Tan^-1 on some calculators) key which will show you 53.13•

Example 3:
To find the angle, Θ for a triangle with a side X value of 12 and a side Y value of 12

Tangent of Θ = 12/12 or 1 To find the angle enter 1 into your calculator and press the Arc Tan key which will show you 45.0•

Inductive and Capacitive Reactance Tutorial

Reactance (AC resistance of capacitors and inductors)
Capacitors and inductors exhibit a resistance to current flow much like a resistor but with values that change with the frequency of the applied circuit.

The AC resistance of a capacitor is called capacitive reactance (Xc) and is calculated using the formula:

$$X_C = 1/(2\pi \times F \times C) \text{ with C in } \mu F \text{ and F in MHz}$$

Examples:
1. Find the capacitive reactance of a 1 µf capacitor at 200 Hz
$X_C = 1/(2\pi \times F \times C)$ *or* $X_C = 1/(6.28 \times .0002 \times 1)$ *or* $X_C = 796\ \Omega$

2. Find the Capacitive reactance of a 10 PF capacitor at 7 MHz
$X_C = 1/(2\pi \times F \times C)$ *or* $X_C = 1/(6.28 \times 7.0 \times 10^{-6})$ *or* $X_C = 2{,}275\ \Omega$

The AC resistance of an Inductor is called Inductive reactance (X_L) and is calculated using the formula: $X_L = 2\pi \times F \times L$ ***with L in µH and F in MHz***
Examples:
1. Find the inductive reactance of a 1 µH inductor at 100 MHz
$X_L = 2\pi \times F \times L$ *or* $X_L = 6.28 \times 100 \times 1$ *or* $X_L = 628\ \Omega$

2. Find the inductive reactance of a 100 µH inductor at 7 MHz
$X_L = 2\pi \times F \times L$ *or* $X_L = 6.28 \times 7 \times 100$ *or* $X_L = 4{,}398\Omega$

Circuit Impedance
The term Impedance refers to the equivalent circuit resistance in ohms for a circuit consisting of resistance and capacitive reactance and / or inductive reactance. To solve these problems for series circuits we use a rectangular coordinate graph and basic algebra and trigonometry. When working with complex circuits containing resistance and reactance, the reactive components are shown with a lower case j prefix. Inductive reactance is shown with a +j prefix and capacitive reactance with a -j prefix.

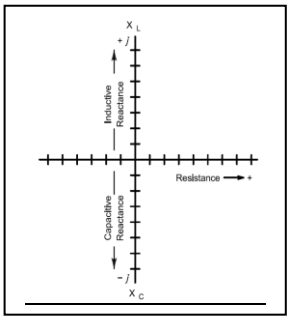

Rectangular Coordinate System

When solving problems involving impedance and phase angle of AC series circuits we show the circuit element values in a rectangular format. The rectangular format consists of a horizontal line intersected at 90• by a vertical line. Values on the horizontal or X axis are positive to the right of the vertical line and negative to the left. Values on the vertical or Y axis are positive above the X axis and Negative below the X axis.

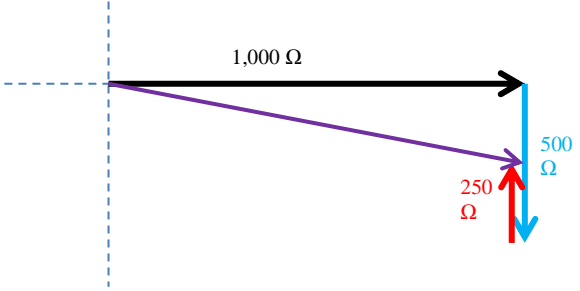

E5B07 (C)
What is the phase angle between the voltage across and the current through a series RLC circuit if XC is 500 ohms, R is 1 kilohm, and XL is 250 ohms? **14.0 degrees with the voltage lagging the current**

Tangent of Θ = Y ÷ X or Tangent of Θ = -250 ÷ 1000 or arc Tangent of Θ = -0 .25 or Θ = -14.04°

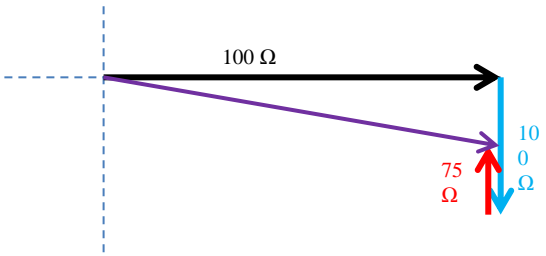

E5B08 (A)
What is the phase angle between the voltage across and the current through a series RLC circuit if XC is 100 ohms, R is 100 ohms, and XL is 75 ohms? **14 degrees with the voltage lagging the current**

Tangent of Θ = Y ÷ X or Tangent of Θ = -100 +75÷ 100 or arc Tangent of Θ = -0 .25 or Θ = -14.04°

==========

Rules for calculating impedances and phase angles

1. ***Impedances in series add together***
2. ***Admittance is the reciprocal of Impedance (admittance = 1 ÷ impedance)***
3. ***Admittances in parallel add together***
4. ***Inductive and capacitive reactance in series cancel***
5. ***1/j is equal to - j***

E5B09 (D)
What is the relationship between the current through a capacitor and the voltage across a capacitor?
Current leads voltage by 90 degrees

E5B10 (A)
What is the relationship between the current through an inductor and the voltage across an inductor?
Voltage leads current by 90 degrees

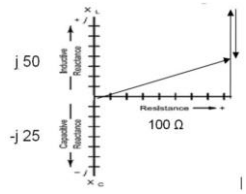

E5B11 (B)
What is the phase angle between the voltage across and the current through a series RLC circuit if XC is 25 ohms, R is 100 ohms, and XL is 50 ohms? **14 degrees with the voltage leading the current**

Tangent of Θ = Y ÷ X or Tangent of Θ = (50-25) ÷100 or Tangent of Θ= -.25 or Θ = +14.04°

Parallel circuit solutions Tutorial

Solving for parallel circuits for ac circuits is similar to the way we solved resistance parallel circuits. Remember the Equation:

$$R_{(total)} = 1 / ((1/R_1) + (1/R_2) + (1/R_3))$$

The solution involved finding the conductance (G) of each leg by dividing the resistances into 1 and summing them. This gave the total circuit conductance in Siemens. The Mho was the term previously used for Seimen.

$$G_{(total)} = (1/R_1) + (1/R_2) + (1/R_3)$$

To find the resistance we divided the conductance into 1 and ended up with the parallel circuit resistance.

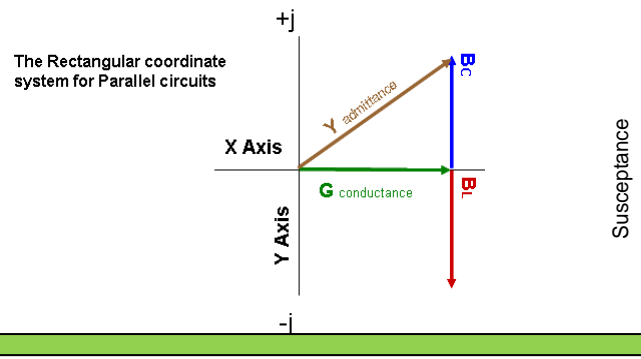

We do the same thing to find the impedance of parallel ac circuits. The names of the circuit references change- Impedance becomes admittance, "Y", (1/impedance). Resistance becomes conductance, "G", (1/resistance) and susceptance , "B" (1/reactance) We start by finding the "conductance of the resistive and reactive components and just add them as we did in the resistance solution (remember we will be summing resistive (real) and reactive (imaginary) conductance. The rectangular coordinates for parallel circuit solutions are shown below. Note that the reactive axis direction is opposite that of the series circuit solutions in that that reactive conductance is + for capacity and - for inductance.

E5B12 (A)
What is admittance? **The inverse of impedance**
The admittance of 50 Ω = 1 ÷50 or 0.02.
The admittance of 2 Ω = 1 ÷ 2 or 0.5

E5B13 (D)
What letter is commonly used to represent susceptance? **B**
B_L (Inductive Susceptance) = 1÷ (2πFL)
B_C (Capacitive Susceptance) = 2πFC

E5C Coordinate systems and phasors in electronics: Rectangular Coordinates; Polar Coordinates; Phasors

E5C01 (A)
Which of the following represents a capacitive reactance in rectangular notation? **–jX**

E5C02 (C)
How are impedances described in polar coordinates? **By phase angle and amplitude**
Examples:
47Ω, j7
35Ω, - j12

E5C03 (C)
Which of the following represents an inductive reactance in polar coordinates? **A positive phase angle**

E5C04 (D)
Which of the following represents a capacitive reactance in polar coordinates? **A negative phase angle**

E5C05 (C)
What is the name of the diagram used to show the phase relationship between impedances at a given frequency? **Phasor diagram**

E5C06 (B)
What does the impedance 50 –j25 represent? **50 ohms resistance in series with 25 ohms of capacitive reactance**

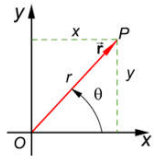

E5C07 (B)
What is a vector? **A quantity with both magnitude and an angular component**

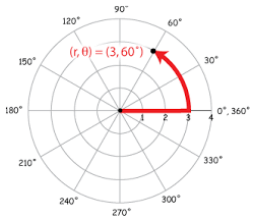

E5C08 (D)
What coordinate system is often used to display the phase angle of a circuit containing resistance, inductive and/or capacitive reactance? **Polar coordinates**

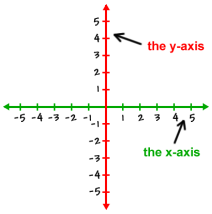

E5C09 (A)
When using rectangular coordinates to graph the impedance of a circuit, what does the horizontal axis represent? **Resistive component**

E5C10 (B)
When using rectangular coordinates to graph the impedance of a circuit, what does the vertical axis represent? **Reactive component**

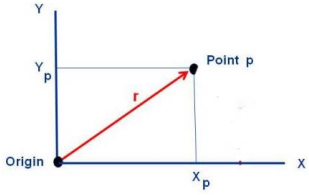

E5C11 (C)
What do the two numbers that are used to define a point on a graph using rectangular coordinates represent? **The coordinate values along the horizontal and vertical axes**

E5C12 (D)
If you plot the impedance of a circuit using the rectangular coordinate system and find the impedance point falls on the right side of the graph on the horizontal axis, what do you know about the circuit?
It is equivalent to a pure resistance

E5C13 (D)
What coordinate system is often used to display the resistive, inductive, and/or capacitive reactance components of impedance? **Rectangular coordinates**

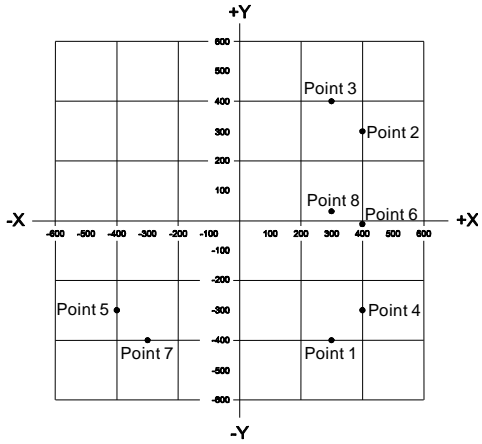

Figure E5-2

E5C14 (B)
Which point on Figure E5-2 best represents the impedance of a series circuit consisting of a 400 ohm resistor and a 38 picofarad capacitor at 14 MHz? **Point 4**
Xc = 2 / 2πFC or Xc = 1 / (6.28 x 14 x 0.000038) or Xc = -299 Ω
In rectangular coordinates 400Ω (X Axis) and -299 Ω (Y axis)

E5C15 (B)
Which point in Figure E5-2 best represents the impedance of a series circuit consisting of a 300 ohm resistor and an 18 microhenry inductor at 3.505 MHz? **Point 3**
X_L = 2πFL or X_L = 6.28 x 3.505 x 18 or X_L = +396.4 Ω
In rectangular coordinates 300Ω (X Axis) and -+396Ω (Y axis)

E5C16 (A)
Which point on Figure E5-2 best represents the impedance of a series circuit consisting of a 300 ohm resistor and a 19 picofarad capacitor at 21.200 MHz? **Point 1**
Xc = 2 / 2πFC or Xc = 1 / (6.28 x 21.2 x 0.000019) or Xc = -395 Ω
In rectangular coordinates 300Ω (X Axis) and -395 Ω (Y axis)

E5C17 (D)
Which point on Figure E5-2 best represents the impedance of a series circuit consisting of a 300 ohm resistor, a 0.64-microhenry inductor and an 85-picofarad capacitor at 24.900 MHz? **Point 8**
Total Reactance R_t = (Inductive reactance) -(Capacitive reactance)
R_t = (2πFL) -(1/2πFC) or 6.28 x 24.9 x .64) -(1/6.28 x 29.4 x 0.000085) or 100 -75.2 or +24.8 Ω
In rectangular coordinates 300Ω (X Axis) and +24.8Ω (Y axis)

E5D AC and RF energy in real circuits: skin effect; electrostatic and electromagnetic fields; reactive power; power factor; electrical length of conductors at UHF and microwave frequencies

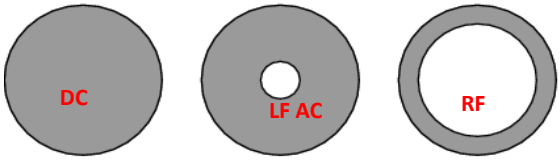

E5D01 (A)
What is the result of skin effect? **As frequency increases, RF current flows in a thinner layer of the conductor, closer to the surface**

E5D02 (B)
Why is it important to keep lead lengths short for components used in circuits for VHF and above?
To avoid unwanted inductive reactance

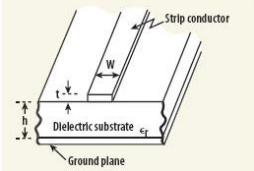

E5D03 (D)
What is microstrip? **Precision printed circuit conductors above a ground plane that provide constant impedance interconnects at microwave frequencies**

E5D04 (B)
Why are short connections necessary at microwave frequencies? **To reduce phase shift along the connection**

E5D05 (A)
Which parasitic characteristic increases with conductor length? **Inductance**

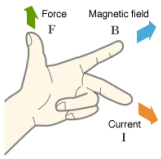

E5D06 (D)
In what direction is the magnetic field oriented about a conductor in relation to the direction of electron flow? **In a direction determined by the left-hand rule**

E5D07 (D)
What determines the strength of the magnetic field around a conductor? **The amount of current flowing through the conductor**

E5D08 (B)
What type of energy is stored in an electromagnetic or electrostatic field? **Potential energy**

E5D09 (B)
What happens to reactive power in an AC circuit that has both ideal inductors and ideal capacitors?
It is repeatedly exchanged between the associated magnetic and electric fields, but is not dissipated

Power Factor Tutorial

The power factor of an AC electrical power system is defined as the ratio of the real power flowing to the load to the apparent power in the circuit, and is a dimensionless number in the closed interval of -1 to 1. A power factor of less than one means that the voltage and current waveforms are not in phase, reducing the instantaneous product of the two waveforms (V x I). Real power is the capacity of the circuit for performing work in a particular time. Apparent power is the product of the current and voltage of the circuit. Due to energy stored in the load and returned to the source, or due to a non-linear load that distorts the wave shape of the current drawn from the source, the apparent power will be greater than the real power. A negative power factor occurs when the device (which is normally the load) generates power, which then flows back towards the source, which is normally considered the generator.

In an electric power system, a load with a low power factor draws more current than a load with a high power factor for the same amount of useful power transferred. The higher currents increase the energy lost in the distribution system, and require larger wires and other equipment. Because of the costs of larger equipment and wasted energy, electrical utilities will usually charge a higher cost to industrial or commercial customers where there is a low power factor.

Linear loads with low power factor (such as induction motors) can be corrected with a passive network of capacitors or inductors. Non-linear loads, such as rectifiers, distort the current drawn from the system. In such cases, active or passive power factor correction may be used to counteract the distortion and raise the power factor. The devices for correction of the power factor may be at a central substation, spread out over a distribution system, or built into power-consuming equipment.

E5D10 (A)
How can the true power be determined in an AC circuit where the voltage and current are out of phase?
By multiplying the apparent power times the power factor

E5D11 (C)
What is the power factor of an R-L circuit having a 60 degree phase angle between the voltage and the current? **0.5**
Power factor is the cosine of the phase angle. The cosine of 60° is 0.5

E5D12 (B)
How many watts are consumed in a circuit having a power factor of 0.2 if the input is 100-VAC at 4 amperes? **80 watts**
Where the waveforms are purely sinusoidal, the power factor is the cosine of the phase angle (φ) between the current and voltage sinusoid waveforms.
Apparent power is 100 volts x 4 amperes or 400 watts. With a power factor of 0.2 there would be an 80 watt loss (400 x 0.2 = 80 watts)

E5D13 (B)
How much power is consumed in a circuit consisting of a 100 ohm resistor in series with a 100 ohm inductive reactance drawing 1 ampere? **100 Watts**
Power = voltage x current or 100 x 1 or 100 watts

E5D14 (A)
What is reactive power? **Wattless, nonproductive power**
In an electric circuit is the rate of flow of energy past a given point of the circuit. In alternating current circuits, energy storage elements such as inductors and capacitors may result in periodic reversals of the direction of energy flow. The portion of power that, averaged over a complete cycle of the AC waveform, results in net transfer of energy in one direction is known as active power (sometimes also called real power). The portion of power due to stored energy, which returns to the source in each cycle, is known as reactive power.

E5D15 (D)
What is the power factor of an R-L circuit having a 45 degree phase angle between the voltage and the current? **0.707**
Cosine of 45• = .707

E5D16 (C)
What is the power factor of an R-L circuit having a 30 degree phase angle between the voltage and the current? **0.866**
Cosine of 30• = .866

E5D17 (D)
How many watts are consumed in a circuit having a power factor of 0.6 if the input is 200VAC at 5 amperes? **600 watts**
Power consumed = voltage x Current x Power Factor or 200 x 5 x 0.6 or 600 watts

E5D18 (B)
How many watts are consumed in a circuit having a power factor of 0.71 if the apparent power is 500VA?
355 W
Power Consumed = Apparent Power x power factor or 500 x .71 or 355 watts

SUBELEMENT E6 - CIRCUIT COMPONENTS [6 Exam Questions - 6 Groups]

E6A Semiconductor materials and devices: semiconductor materials; germanium, silicon, P-type, N-type; transistor types: NPN, PNP, junction, field-effect transistors: enhancement mode; depletion mode; MOS; CMOS; N-channel; P-channel

E6A01 (C)
In what application is gallium arsenide used as a semiconductor material in preference to germanium or silicon? **In microwave circuits**
Some electronic properties of gallium arsenide are superior to those of silicon. It has a higher saturated electron velocity and higher electron mobility, allowing gallium arsenide transistors to function at frequencies in excess of 250 GHz. GaAs devices are relatively insensitive to overheating owing to their wider energy bandgap and they also tend to create less noise in electronic circuits than silicon devices, especially at high frequencies. These superior properties are compelling reasons to use GaAs circuitry in mobile phones, satellite communications, microwave point-to-point links and higher frequency radar systems.

E6A02 (A)
Which of the following semiconductor materials contains excess free electrons? **N-type**

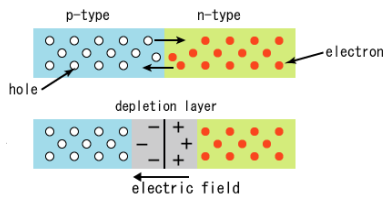

E6A03 (C)
Why does a PN-junction diode not conduct current when reverse biased? **Holes in P-type material and electrons in the N-type material are separated by the applied voltage, widening the depletion region**

E6A04 (C)
What is the name given to an impurity atom that adds holes to a semiconductor crystal structure?
Acceptor impurity

E6A05 (C)
What is the alpha of a bipolar junction transistor? **The change of collector current with respect to emitter current**

Alpha (α) = Δ collector current ÷ Δ Emitter Current

E6A06 (B)
What is the beta of a bipolar junction transistor? **The change in collector current with respect to base current**

Beta (β) = Δ Collector Current ÷ Δ Base Current

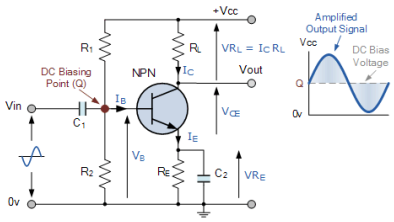

E6A07 (D)
Which of the following indicates that a silicon NPN junction transistor is biased on? **Base-to-emitter voltage of approximately 0.6 to 0.7 volts**

E6A08 (D)
What term indicates the frequency at which the grounded-base current gain of a transistor has decreased to 0.7 of the gain obtainable at 1 kHz? **Alpha cutoff frequency**

E6A09 (A)
What is a depletion-mode FET? **An FET that exhibits a current flow between source and drain when no gate voltage is applied**

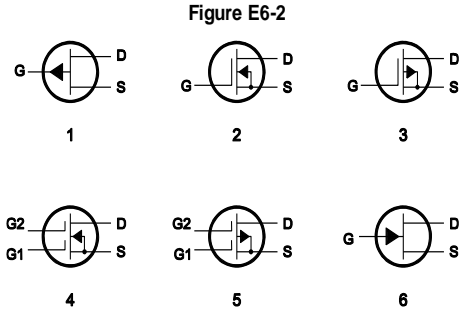

Figure E6-2

E6A10 (B)
In Figure E6-2, what is the schematic symbol for an N-channel dual-gate MOSFET? **4**

E6A11 (A)
In Figure E6-2, what is the schematic symbol for a P-channel junction FET? **1**

E6A12 (D)
Why do many MOSFET devices have internally connected Zener diodes on the gates?
To reduce the chance of the gate insulation being punctured by static discharges or excessive voltages

E6A13 (C)
What do the initials CMOS stand for? **Complementary Metal-Oxide Semiconductor**

E6A14 (C)
How does DC input impedance at the gate of a field-effect transistor compare with the DC input impedance of a bipolar transistor? **An FET has high input impedance; a bipolar transistor has low input impedance**

E6A15 (B)
Which semiconductor material contains excess holes in the outer shell of electrons? **P-type**

E6A16 (B)
What are the majority charge carriers in N-type semiconductor material? **Free electrons**

E6A17 (D)
What are the names of the three terminals of a field-effect transistor? **Gate, drain, source**

E6B Diodes

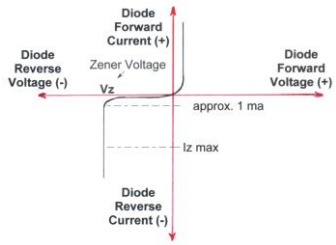

E6B01 (B)
What is the most useful characteristic of a Zener diode? **A constant voltage drop under conditions of varying current**

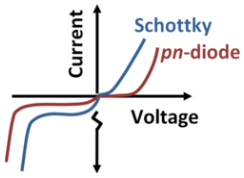

E6B02 (D)
What is an important characteristic of a Schottky diode as compared to an ordinary silicon diode when used as a power supply rectifier? **Less forward voltage drop**

E6B03 (C)
What special type of diode is capable of both amplification and oscillation? **Tunnel**

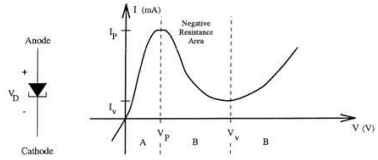

Figure 6.3: Tunnel Diode

E6B04 (A)
What type of semiconductor device is designed for use as a voltage-controlled capacitor? **Varactor diode**

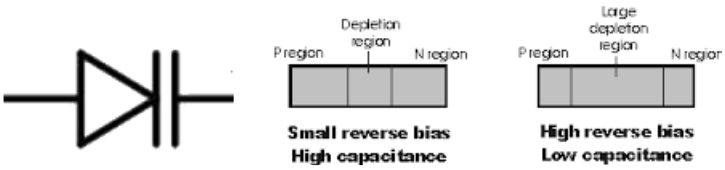

E6B05 (D)
What characteristic of a PIN diode makes it useful as an RF switch or attenuator? **A large region of intrinsic material**
A PIN diode is a diode with a wide, undoped intrinsic semiconductor region between a p-type semiconductor and an n-type semiconductor region. The p-type and n-type regions are typically heavily doped because they are used for ohmic contacts. The wide intrinsic region is in contrast to an ordinary PN diode. Pin diodes are used as switches and as voltage controlled attenuators at microwave frequencies.

E6B06 (D)
Which of the following is a common use of a hot-carrier diode? **As a VHF/UHF mixer or detector**
A hot carrier diode, is a semiconductor diode with a low forward voltage drop and a very fast switching action. When forward current flows through a solid-state diode, there is a small voltage drop across its terminals.

E6B07 (B)
What is the failure mechanism when a junction diode fails due to excessive current?
Excessive junction temperature

E6B08 (A)
Which of the following describes a type of semiconductor diode? **Metal-semiconductor junction**

E6B09 (C)

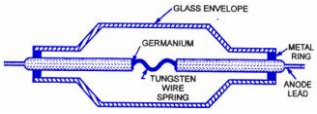

What is a common use for point contact diodes? **As an RF detector**

E6B10 (B)

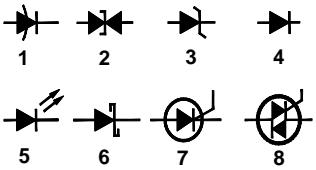

Figure E6-3

In Figure E6-3, what is the schematic symbol for a light-emitting diode? **5**

E6B11 (A)
What is used to control the attenuation of RF signals by a PIN diode? **Forward DC bias current**

E6B12 (C)

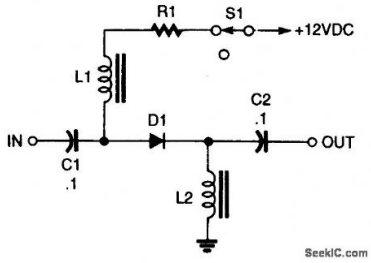

What is one common use for PIN diodes? **As an RF switch**

E6B13 (B)
What type of bias is required for an LED to emit light? **Forward bias**

E6C Digital ICs: Families of digital ICs; gates; Programmable Logic Devices (PLDs)

E6C01 (A)

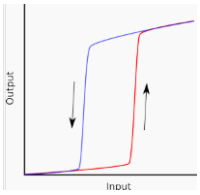

What is the function of hysteresis in a comparator? **To prevent input noise from causing unstable output signals**

E6C02 (B)
What happens when the level of a comparator's input signal crosses the threshold?

The comparator changes its output state

E6C03 (A)
What is tri-state logic? **Logic devices with 0, 1, and high impedance output states**

E6C04 (B)
What is the primary advantage of tri-state logic? **Ability to connect many device outputs to a common bus**

E6C05 (D)
What is an advantage of CMOS logic devices over TTL devices? **Lower power consumption**
CMOS stands for Complementary Metal Oxide Semiconductor

E6C06 (C)
Why do CMOS digital integrated circuits have high immunity to noise on the input signal or power supply? **The input switching threshold is about one-half the power supply voltage**
This means more immunity false triggers from noise.

E6C07 (B)
What best describes a pull-up or pull-down resistor? **A resistor connected to the positive or negative supply line used to establish a voltage when an input or output is an open circuit**

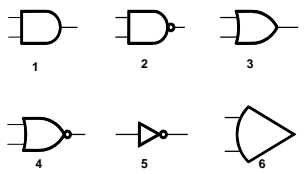

Figure E6-5

E6C08 (B)
In Figure E6-5, what is the schematic symbol for a NAND gate? **2**

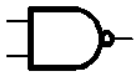

2

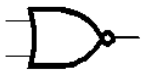

E6C09 (B)
What is a Programmable Logic Device (PLD)? **A programmable collection of logic gates and circuits in a single integrated circuit**

E6C10 (D)
In Figure E6-5, what is the schematic symbol for a NOR gate? **4**

4

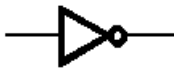

E6C11 (C)
In Figure E6-5, what is the schematic symbol for the NOT operation (inverter)? **5**

5

E6C12 (D)
What is BiCMOS logic? **An integrated circuit logic family using both bipolar and CMOS transistors**
BiCMOS combines the strengths of two different process technologies into a single chip: Bipolar transistors offer high speed and gain, which are critical for high-frequency analog sections, whereas CMOS technology excels for constructing simple, low-power logic gates.

E6C13 (C)
Which of the following is an advantage of BiCMOS logic? **It has the high input impedance of CMOS and the low output impedance of bipolar transistors**

E6C14 (B)
What is the primary advantage of using a Programmable Gate Array (PGA) in a logic circuit?
Complex logic functions can be created in a single integrated circuit

E6D Toroidal and Solenoidal Inductors: permeability, core material, selecting, winding; transformers; Piezoelectric devices

E6D01 (A)
How many turns will be required to produce a 5-microhenry inductor using a powdered-iron toroidal core that has an inductance index (A L) value of 40 micro-henrys /100 turns? **35 turns**

N_{turns} = turns √(desired L ÷ L for turns) or 100√(5 ÷ 40) or 100 x .353 or 35

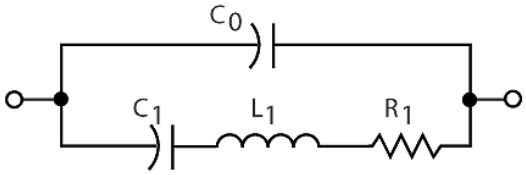

E6D02 (A)
What is the equivalent circuit of a quartz crystal? **Motional capacitance, motional inductance, and loss resistance in series, all in parallel with a shunt capacitor representing electrode and stray capacitance**

E6D03 (A)
Which of the following is an aspect of the piezoelectric effect? **Mechanical deformation of material by the application of a voltage**

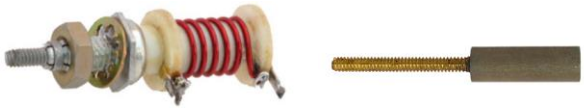

E6D04 (B)
Which materials are commonly used as a slug core in a variable inductor? **Ferrite and brass**

E6D05 (C)
What is one reason for using ferrite cores rather than powdered-iron in an inductor? **Ferrite toroids generally require fewer turns to produce a given inductance value**

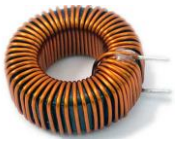

E6D06 (D)
What core material property determines the inductance of a toroidal inductor? **Permeability**

E6D07 (B)
What is the usable frequency range of inductors that use toroidal cores, assuming a correct selection of core material for the frequency being used? **From less than 20 Hz to approximately 300 MHz**

E6D08 (B)
What is one reason for using powdered-iron cores rather than ferrite cores in an inductor?
Powdered-iron cores generally maintain their characteristics at higher currents

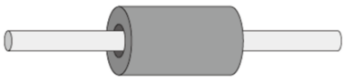

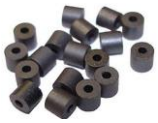

E6D09 (C)
What devices are commonly used as VHF and UHF parasitic suppressors at the input and output terminals of a transistor HF amplifier? **Ferrite beads**

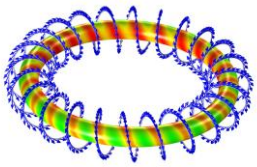

E6D10 (A)
What is a primary advantage of using a toroidal core instead of a solenoidal core in an inductor?
Toroidal cores confine most of the magnetic field within the core material

E6D11 (C)
How many turns will be required to produce a 1-mH inductor using a core that has an inductance index (A L) value of 523 millihenrys/1000 turns? **43 turns**

 # turns =√ ((desired $L_{(\mu H)}$) ÷ (µH / turns)) or # turns =√(1000 ÷ (523 ÷1000)) or 43.7

E6D12 (C)
What is the definition of saturation in a ferrite core inductor? **The ability of the inductor's core to store magnetic energy has been exceeded**

E6D13 (A)

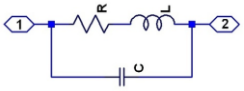

What is the primary cause of inductor self-resonance? **Inter-turn capacitance**

E6D14 (B)
Which type of slug material decreases inductance when inserted into a coil? **Brass**

E6D15 (A)
What is current in the primary winding of a transformer called if no load is attached to the secondary?
Magnetizing current

E6D16 (D)

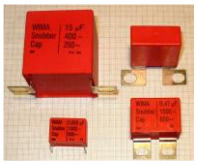

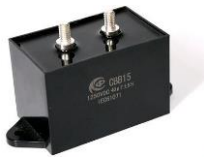

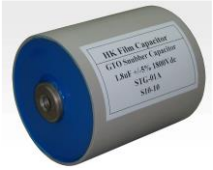

What is the common name for a capacitor connected across a transformer secondary that is used to absorb transient voltage spikes? **Snubber capacitor**

E6D17 (A)
Why should core saturation of a conventional impedance matching transformer be avoided?
Harmonics and distortion could result

E6E Analog ICs: MMICs, CCDs, Device packages

E6E01 (C)
Which of the following is true of a charge-coupled device (CCD)? **It samples an analog signal and passes it in stages from the input to the output**

E6E02 (A)

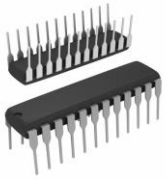

Which of the following device packages is a through-hole type? **DIP**

E6E03 (D)
Which of the following materials is likely to provide the highest frequency of operation when used in MMICs? **Gallium nitride**

E6E04 (A)

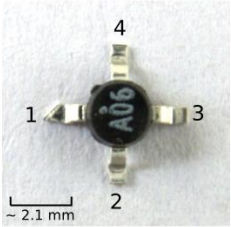

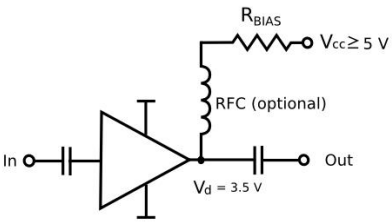

Which is the most common input and output impedance of circuits that use MMICs? **50 ohms**

E6E05 (A)
Which of the following noise figure values is typical of a low-noise UHF preamplifier? 2 dB
Low noise figure amplifiers are always positive (they do add some noise) and have a small dB value

E6E06 (D)
What characteristics of the MMIC make it a popular choice for VHF through microwave circuits?
Controlled gain, low noise figure, and constant input and output impedance over the specified frequency range

E6E07 (B)

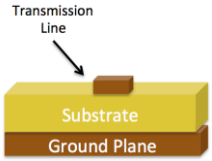

Which of the following is typically used to construct a MMIC-based microwave amplifier?
Microstrip construction

E6E08 (A)

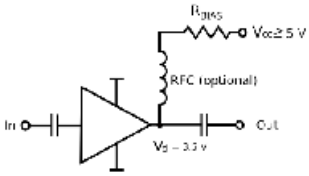

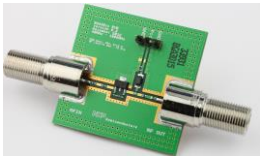

How is voltage from a power supply normally furnished to the most common type of monolithic microwave integrated circuit (MMIC)? **Through a resistor and/or RF choke connected to the amplifier output lead**

E6E09 (D)
Which of the following component package types would be most suitable for use at frequencies above the HF range? **Surface mount**

E6E10 (D)

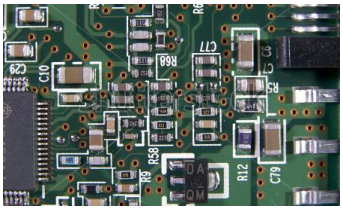

What is the packaging technique in which leadless components are soldered directly to circuit boards?
Surface mount

E6E11 (D)

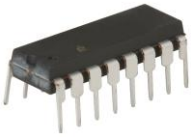

What is a characteristic of DIP packaging used for integrated circuits? **A total of two rows of connecting pins placed on opposite sides of the package (Dual In-line Package)**

E6E12 (B)
Why are high-power RF amplifier ICs and transistors sometimes mounted in ceramic packages?
Better dissipation of heat

E6F Optical components: photoconductive principles and effects, photovoltaic systems, optical couplers, optical sensors, and optoisolators; LCDs

E6F01 (B)
What is photoconductivity? **The increased conductivity of an illuminated semiconductor**
Increased conductivity means a lower resistance.

E6F02 (A)
What happens to the conductivity of a photoconductive material when light shines on it?
It increases
The resistance decreases with light shining on the device.

E6F03 (D)

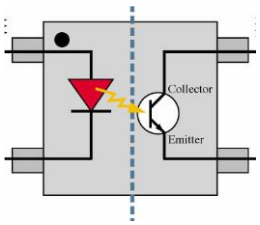

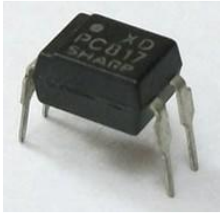

What is the most common configuration of an optoisolator or optocoupler? **An LED and a phototransistor**

E6F04 (B)
What is the photovoltaic effect? **The conversion of light to electrical energy**

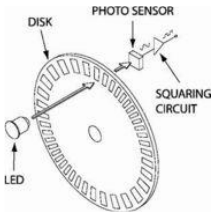

E6F05 (A)
Which describes an optical shaft encoder? **A device which detects rotation of a control by interrupting a light source with a patterned wheel**

E6F06 (A)
Which of these materials is affected the most by photoconductivity? **A crystalline semiconductor**

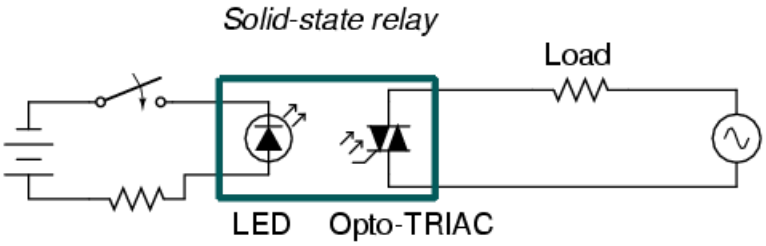

E6F07 (B)
What is a solid state relay? **A device that uses semiconductors to implement the functions of an electromechanical relay**

E6F08 (C)
Why are optoisolators often used in conjunction with solid state circuits when switching 120VAC?
Optoisolators provide a very high degree of electrical isolation between a control circuit and the circuit being switched

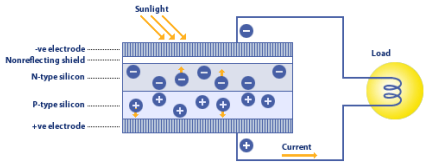

E6F09 (D)
What is the efficiency of a photovoltaic cell? **The relative fraction of light that is converted to current**

E6F10 (B)
What is the most common type of photovoltaic cell used for electrical power generation? **Silicon**

E6F11 (B)
What is the approximate open-circuit voltage produced by a fully-illuminated silicon photovoltaic cell?
0.5 V

E6F12 (C)
What absorbs the energy from light falling on a photovoltaic cell? **Electrons**

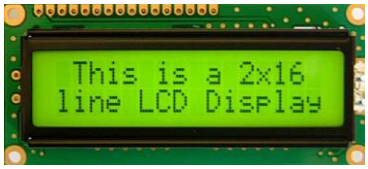

E6F13 (B)
What is a liquid crystal display (LCD)? **A display utilizing a crystalline liquid and polarizing filters which becomes opaque when voltage is applied**

E6F14 (B)
Which of the following is true of LCD displays? **They may be hard view through polarized lenses**

SUBELEMENT E7 - PRACTICAL CIRCUITS [8 Exam Questions - 8 Groups]

E7A Digital circuits: digital circuit principles and logic circuits: classes of logic elements; positive and negative logic; frequency dividers; truth tables

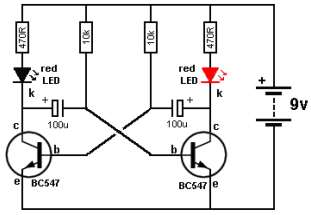

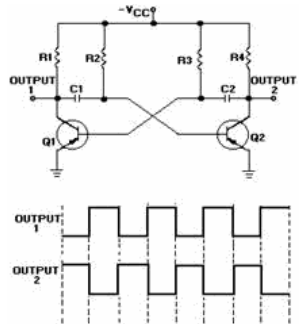

E7A01 (C)
Which is a bi-stable circuit? **A flip-flop**

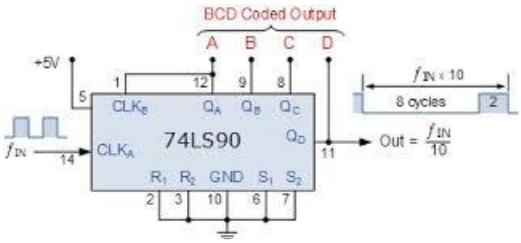

E7A02 (A)
What is the function of a decade counter digital IC? **It produces one output pulse for every ten input pulses**

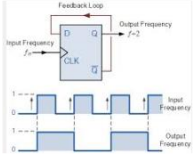

E7A03 (B)
Which of the following can divide the frequency of a pulse train by 2? **A flip-flop**

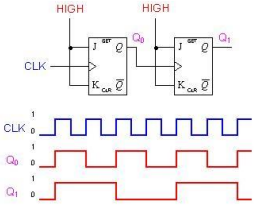

E7A04 (B)
How many flip-flops are required to divide a signal frequency by 4? **2**

E7A05 (D)
Which of the following is a circuit that continuously alternates between two states without an external clock? **Astable multivibrator**

The Astable Multivibrator is another type of cross-coupled transistor switching circuit that has NO stable output states as it changes from one state to the other all the time. The astable circuit consists of two switching transistors, a cross-coupled feedback network, and two time delay capacitors which allows oscillation between the two states with no external triggering to produce the change in state.

E7A06 (A)
What is a characteristic of a monostable multivibrator? **It switches momentarily to the opposite binary state and then returns to its original state after a set time**
A monostable Multivibrator has only ONE stable state (hence their name: "Mono"), and produce a single output pulse when it is triggered externally. Monostable Multivibrators only return back to their first original and stable state after a period of time determined by the time constant of the RC coupled circuit.

E7A07 (D)
What logical operation does a NAND gate perform? **It produces logic "0" at its output only when all inputs are logic "1"**

NAND gate

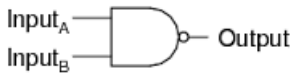

A	B	Output
0	0	1
0	1	1
1	0	1
1	1	0

E7A08 (A)
What logical operation does an OR gate perform? **It produces logic "1" at its output if any or all inputs are logic "1"**

2-input OR gate

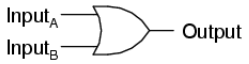

A	B	Output
0	0	0
0	1	1
1	0	1
1	1	1

E7A09 (C)
What logical operation is performed by an exclusive NOR gate? **It produces logic "0" at its output if any single input is logic "1"**

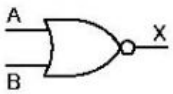

A	B	X
0	0	1
0	1	0
1	0	0
1	1	0

E7A10 (C)
What is a truth table? **A list of inputs and corresponding outputs for a digital device**

INPUTS		OUTPUTS					
A	B	AND	NAND	OR	NOR	EXOR	EXNOR
0	0	0	1	0	1	0	1
0	1	0	1	1	0	1	0
1	0	0	1	1	0	1	0
1	1	1	0	1	0	0	1

E7A11 (D)
What type of logic defines "1" as a high voltage? **Positive Logic**

E7A12 (C)
What type of logic defines "0" as a high voltage? **Negative logic**

E7B Amplifiers: Class of operation; vacuum tube and solid-state circuits; distortion and intermodulation; spurious and parasitic suppression; microwave amplifiers; switching-type amplifiers

Amplifier Type/Class Tutorial

Power amplifiers are classified primarily by the design of the output stage. Classification is based on the amount of time the output device(s) operate during each cycle of the input signal.

Class A operation is where the tube or semiconductor device conducts continuously for the entire cycle of the input signal, or a bias current flows in the output devices at all times. The key ingredient of class A operation is that the output is always on. Conversely the output device is never turned off. Because of this, class A amplifiers are single-ended designs. Class A is the most inefficient of all power amplifier designs, averaging only around 20%. Because of this, class A amplifiers are large, heavy and run very hot. On the positive side, class A designs are inherently the most linear, and have the least amount of distortion.

When driving an A class amplifier care should be taken to insure the peak to peak input voltage stays within the linear range of the amplifier.

Class B has conduction occurring for only for ½ of the input cycle. Class B amplifiers typically have dual output devices operating 180º out of phase with each other in a push / pull configuration to allow the full cycle of the input to be amplified. Both output devices are never allowed to be on at the same time, bias is set so that current flow in a specific output device is zero without an input signal. Current only flows in each of the push / pull amplifier output amplifiers for one half cycle. Thus each output amplifier is only on for ½ of a complete sinusoidal signal cycle. Class B push pull designs show high efficiency but poor linearity around the 0 voltage crossover region. This is due to the time it takes to turn one device off and the other device on, which translates into extreme crossover distortion. Thus restricting class B designs to power consumption critical applications, e.g., battery operated equipment. Class B push / pull transmitter power amplifiers reduce or prevent even order harmonics in the output signal.

Class AB operation allows both devices to be on at the same time (like in class A), but just barely. The output bias is set so that current flows in a specific output device appreciably more than a half cycle but less than the entire cycle. That is, only a small amount of current is allowed to flow through both devices, unlike the complete load current of class A designs, but enough to keep each

device operating so they respond instantly to input voltage demands. Thus the inherent non-linearity of class B designs is eliminated, without the gross inefficiencies of the class A design. It is this combination of good efficiency (around 50%) with excellent linearity that makes class AB the most popular audio amplifier design.

Class C operation allows current flows for less than one half cycle of the input signal. The class C operation is achieved by reverse biasing the amplifier to point below cutoff and allows only the portion of the input signal that overcomes the reverse bias to cause current flow. The class C operated amplifier is used as a radio-frequency amplifier in frequency modulated or CW transmitters.

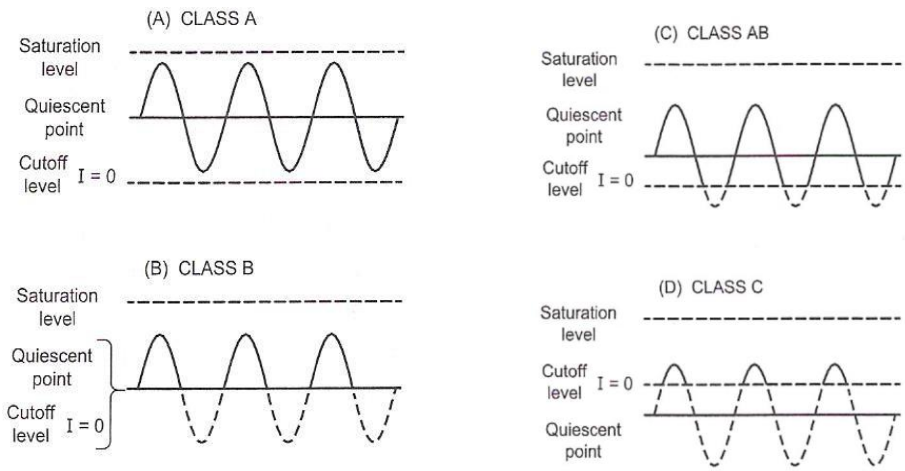

E7B01 (A)

For what portion of a signal cycle does a Class AB amplifier operate? **More than 180 degrees but less than 360 degrees**

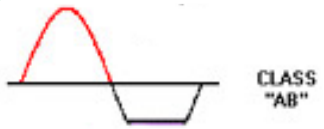

E7B02 (A)

What is a Class D amplifier? **A type of amplifier that uses switching technology to achieve high efficiency**

Class-D amplifier or switching amplifier is an electronic amplifier in which the amplifying devices (transistors, usually MOSFETs) operate as electronic switches, and not as linear gain devices as in other amplifiers. The signal to be amplified is a train of constant amplitude pulses, so the active devices switch rapidly back and forth between a fully conductive and nonconductive state. The analog signal to be amplified is converted to a series of pulses by pulse width modulation, pulse density modulation or other method before being applied to the amplifier. After amplification, the output pulse train can be converted back to an analog signal by passing through a passive low pass filter consisting of inductors and capacitors. The major advantage of a class-D amplifier is that it can be more efficient than analog amplifiers, with less power dissipated as heat in the active devices.

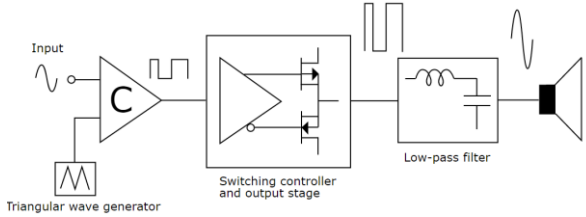

E7B03 (A)
Which of the following components form the output of a class D amplifier circuit? **A low-pass filter to remove switching signal components**

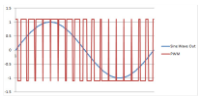

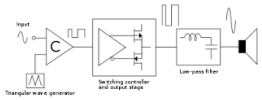

E7B04 (A)
Where on the load line of a Class A common emitter amplifier would bias normally be set? **Approximately half-way between saturation and cutoff**

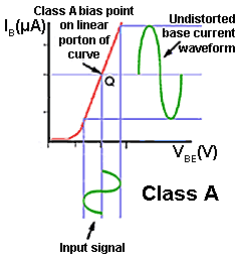

E7B05 (C)
What can be done to prevent unwanted oscillations in an RF power amplifier? **Install parasitic suppressors and/or neutralize the stage**

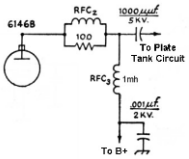

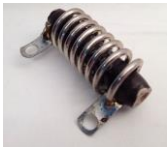

E7B06 (B)
Which of the following amplifier types reduces or eliminates even order harmonics? **Push-pull**

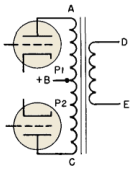

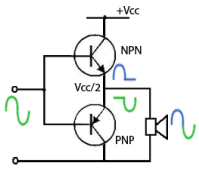

E7B07 (D)
Which of the following is a likely result when a Class C amplifier is used to amplify a single-sideband phone signal? **Signal distortion and excessive bandwidth**

E7B08 (C)
How can an RF power amplifier be neutralized? **By feeding a 180-degree out-of-phase portion of the output back to the input**

E7B09 (D)
Which of the following describes how the loading and tuning capacitors are to be adjusted when tuning a vacuum tube RF power amplifier that employs a Pi-network output circuit? **The tuning capacitor is adjusted for minimum plate current, and the loading capacitor is adjusted for maximum permissible plate current**

E7B10 (B)

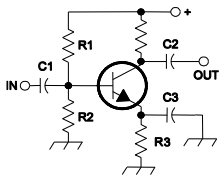

Figure E7-1

In Figure E7-1, what is the purpose of R1 and R2? **Fixed bias**

E7B11 (D)
In Figure E7-1, what is the purpose of R3? **Self-bias**

E7B12 (C)
What type of amplifier circuit is shown in Figure E7-1? **Common emitter**

E7B13 (A)

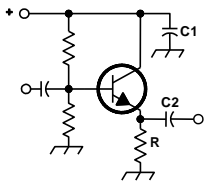

Figure E7-2

In Figure E7-2, what is the purpose of R? **Emitter load**

E7B14 (B)
Why are switching amplifiers more efficient than linear amplifiers? **The power transistor is at saturation or cut off most of the time, resulting in low power dissipation**

E7B15 (C)

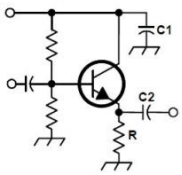

What is one way to prevent thermal runaway in a bipolar transistor amplifier? **Use a resistor in series with the emitter**

E7B16 (A)
What is the effect of intermodulation products in a linear power amplifier? **Transmission of spurious signals**

E7B17 (A)
Why are odd-order rather than even-order intermodulation distortion products of concern in linear power amplifiers? **Because they are relatively close in frequency to the desired signal**

E7B18 (C)

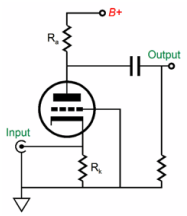

What is a characteristic of a grounded-grid amplifier? **Low input impedance**

E7C Filters and matching networks: types of networks; types of filters; filter applications; filter characteristics; impedance matching; DSP filtering

E7C01 (D)

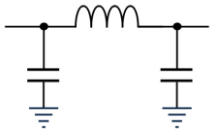

How are the capacitors and inductors of a low-pass filter Pi-network arranged between the network's input and output? **A capacitor is connected between the input and ground, another capacitor is connected between the output and ground, and an inductor is connected between input and output**

E7C02 (C)

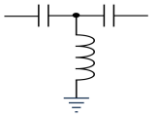

Which of the following is a property of a T-network with series capacitors and a parallel shunt inductor?
It is a high-pass filter

E7C03 (A)

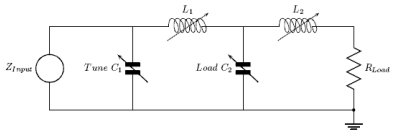

What advantage does a Pi-L-network have over a regular Pi-network for impedance matching between the final amplifier of a vacuum-tube transmitter and an antenna? **Greater harmonic suppression**

E7C04 (C)
How does an impedance-matching circuit transform a complex impedance to a resistive impedance?
It cancels the reactive part of the impedance and changes the resistive part to a desired value

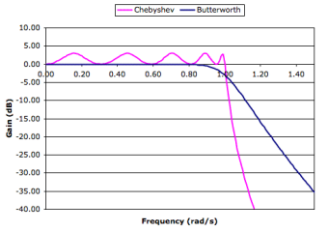

E7C05 (D)
Which filter type is described as having ripple in the passband and a sharp cutoff? **Chebyshev filter**

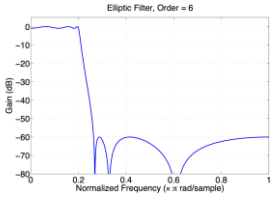

E7C06 (C)
What are the distinguishing features of an elliptical filter? **Extremely sharp cutoff with one or more notches in the stop band**

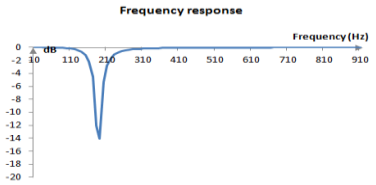

E7C07 (B)
What kind of filter would you use to attenuate an interfering carrier signal while receiving an SSB transmission? **A notch filter**

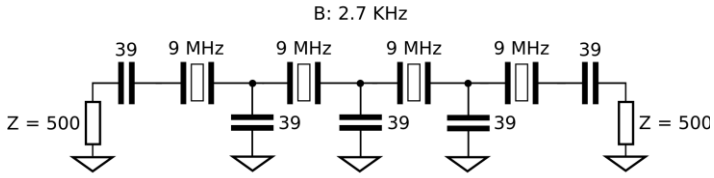

E7C08 (A)
Which of the following factors has the greatest effect in helping determine the bandwidth and response shape of a crystal ladder filter? **The relative frequencies of the individual crystals**

Crystal filter with four crystals ("crystal ladder")

All crystals are matched:

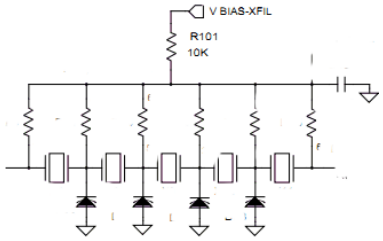

E7C09 (B)
What is a Jones filter as used as part of an HF receiver IF stage? **A variable bandwidth crystal lattice filter**

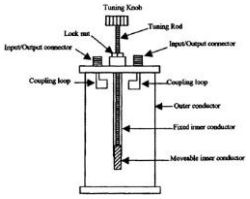

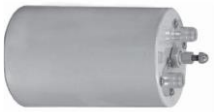

E7C10 (B)
Which of the following filters would be the best choice for use in a 2 meter repeater duplexer? **A cavity filter**

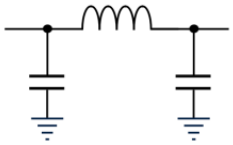

E7C11 (D)
Which of the following is the common name for a filter network which is equivalent to two L-networks connected back-to-back with the two inductors in series and the capacitors in shunt at the input and output? **Pi**

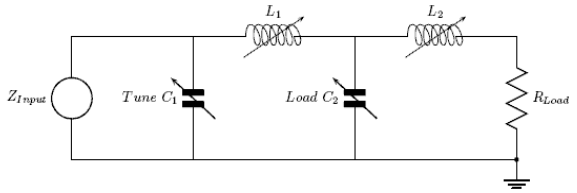

E7C12 (B)
Which describes a Pi-L-network used for matching a vacuum tube final amplifier to a 50 ohm unbalanced output? A Pi-network with an additional series inductor on the output

E7C13 (A)
What is one advantage of a Pi-matching network over an L-matching network consisting of a single inductor and a single capacitor? **The Q of Pi-networks can be varied depending on the component values chosen**

E7C14 (C)
Which mode is most affected by non-linear phase response in a receiver IF filter? **Digital**

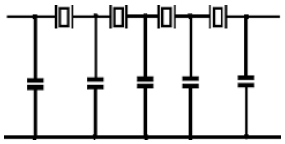

E7C15 (D)
What is a crystal lattice filter? **A filter with narrow bandwidth and steep skirts made using quartz crystals**

E7D Power supplies and voltage regulators; Solar array charge controllers

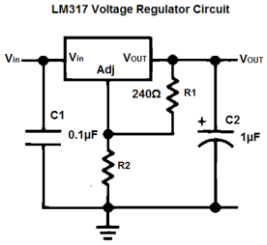

E7D01 (D)
What is one characteristic of a linear electronic voltage regulator? **The conduction of a control element is varied to maintain a constant output voltage**

E7D02 (C)
What is one characteristic of a switching electronic voltage regulator? **The controlled device's duty cycle is changed to produce a constant average output voltage**

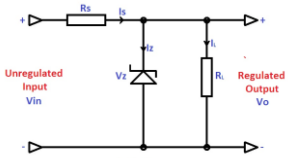

E7D03 (A)
What device is typically used as a stable reference voltage in a linear voltage regulator?
A Zener diode

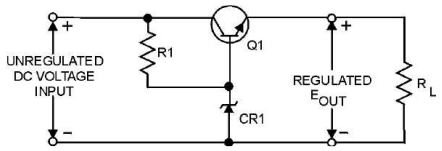

E7D04 (B)
Which of the following types of linear voltage regulator usually make the most efficient use of the primary power source? **A series regulator**

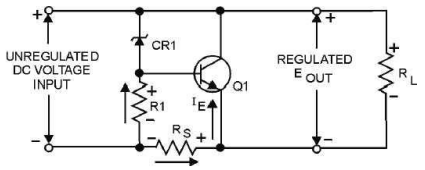

E7D05 (D)
Which of the following types of linear voltage regulator places a constant load on the unregulated voltage source? **A shunt regulator**

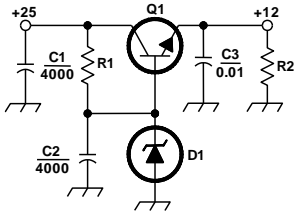

Figure E7- 3

E7D06 (C)
What is the purpose of Q1 in the circuit shown in Figure E7-3? **It increases the current-handling capability of the regulator**

E7D07 (A)
What is the purpose of C2 in the circuit shown in Figure E7-3? **It bypasses hum around D1**

E7D08 (C)
What type of circuit is shown in Figure E7-3? **Linear voltage regulator**

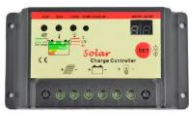

E7D09 (C)
What is the main reason to use a charge controller with a solar power system? **Prevention of battery damage due to overcharge**

E7D10 (C)
What is the primary reason that a high-frequency switching type high voltage power supply can be both less expensive and lighter in weight than a conventional power supply? **The high frequency inverter design uses much smaller transformers and filter components for an equivalent power output**

E7D11 (D)
What circuit element is controlled by a series analog voltage regulator to maintain a constant output voltage? **Pass transistor**

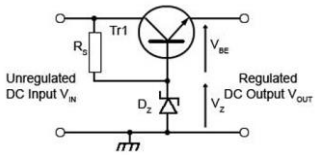

E7D12 (C)
What is the drop-out voltage of an analog voltage regulator? **Minimum input-to-output voltage required to maintain regulation**

E7D13 (C)
What is the equation for calculating power dissipation by a series connected linear voltage regulator?
Voltage difference from input to output multiplied by output current

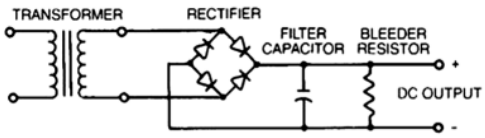

E7D14 (C)
What is one purpose of a "bleeder" resistor in a conventional unregulated power supply? **To improve output voltage regulation**

E7D15 (D)
What is the purpose of a "step-start" circuit in a high voltage power supply? **To allow the filter capacitors to charge gradually**

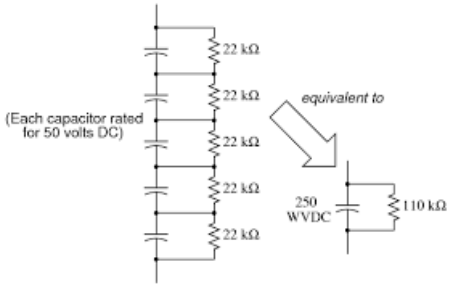

E7D16 (D)
When several electrolytic filter capacitors are connected in series to increase the operating voltage of a power supply filter circuit, why should resistors be connected across each capacitor?
A. To equalize, as much as possible, the voltage drop across each capacitor
B. To provide a safety bleeder to discharge the capacitors when the supply is off
C. To provide a minimum load current to reduce voltage excursions at light loads
D. All of these choices are correct

E7E Modulation and demodulation: reactance, phase and balanced modulators; detectors; mixer stages

E7E01 (B)
Which of the following can be used to generate FM phone emissions? **A reactance modulator on the oscillator**
A reactance modulator is a circuit that uses a transistor amplifier that acts like either a variable capacitor or an inductor. When the circuit is connected across the tuned circuit of an oscillator, the oscillator frequency can be varied by applying the modulating signal to the amplifier.

E7E02 (D)
What is the function of a reactance modulator? **To produce PM signals by using an electrically variable inductance or capacitance**
***PM is Phase Modulation*.**

E7E03 (C)
How does an analog phase modulator function? **By varying the tuning of an amplifier tank circuit to produce PM signals**

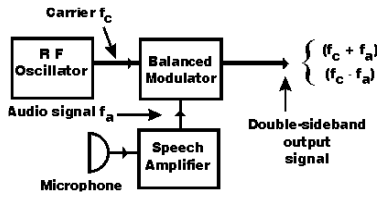

E7E04 (A)
What is one way a single-sideband phone signal can be generated? **By using a balanced modulator followed by a filter**

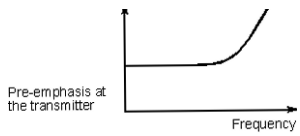

E7E05 (D)
What circuit is added to an FM transmitter to boost the higher audio frequencies? **A pre-emphasis network**

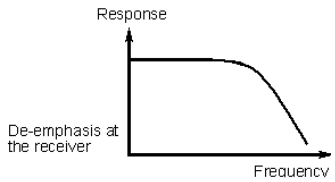

E7E06 (A)
Why is de-emphasis commonly used in FM communications receivers? **For compatibility with transmitters using phase modulation**

E7E07 (B)
What is meant by the term baseband in radio communications? **The frequency components present in the modulating signal**

E7E08 (C)

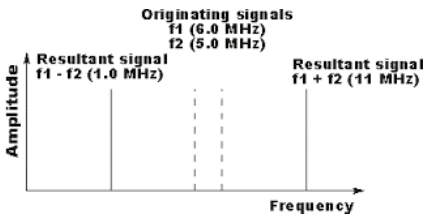

What are the principal frequencies that appear at the output of a mixer circuit? **The two input frequencies along with their sum and difference frequencies**

E7E09 (A)
What occurs when an excessive amount of signal energy reaches a mixer circuit? **Spurious mixer products are generated**

E7E10 (A)
How does a diode detector function? **By rectification and filtering of RF signals**

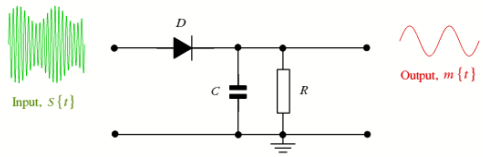

Figure 9.2 Envelope Detector (AM Demodulator/Detector).

E7E11 (C)
Which type of detector is used for demodulating SSB signals? **Product detector**

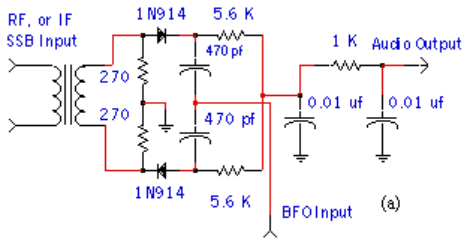

E7E12 (D)

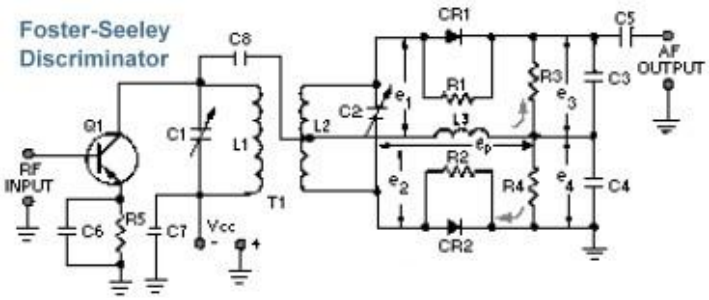

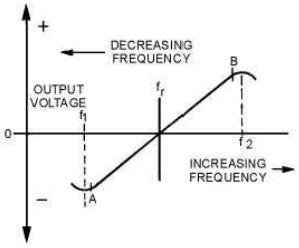

What is a frequency discriminator stage in a FM receiver? **A circuit for detecting FM signals**

E7F DSP filtering and other operations; Software Defined Radio Fundamentals; DSP modulation and demodulation

E7F01 (C)
What is meant by direct digital conversion as applied to software defined radios? **Incoming RF is digitized by an analog-to-digital converter without being mixed with a local oscillator signal**

E7F02 (A)
What kind of digital signal processing audio filter is used to remove unwanted noise from a received SSB signal? **An adaptive filter**
An adaptive filter is a system with a linear filter that has a transfer function controlled by variable parameters and a means to adjust those parameters according to an optimization algorithm. Because of the complexity of the optimization algorithms, almost all adaptive filters are digital filters.

E7F03 (C)
What type of digital signal processing filter is used to generate an SSB signal? **A Hilbert-transform filter**
Digital Hilbert transform filters are a special class of digital filter whose characteristic is to introduce a π/2 radians phase shift of the input signal. In the ideal Hilbert transformer all the positive frequency components are shifted by –π/2 radians and all the negative frequency components are shifted by + π/2 radians. One radian = 57.2958 degrees.

E7F04 (D)
What is a common method of generating an SSB signal using digital signal processing? **Combine signals with a quadrature phase relationship**

E7F05 (B)
How frequently must an analog signal be sampled by an analog-to-digital converter so that the signal can be accurately reproduced? **At twice the rate of the highest frequency component of the signal**

E7F06 (D)
What is the minimum number of bits required for an analog-to-digital converter to sample a signal with a range of 1 volt at a resolution of 1 millivolt? **10 bits**

Resolution	One part in:
1 bit	2
2 bit	4
3 bit	8
4 bit	16
5bit	32
6 bit	64
7 bit	128
8bit	256
9 bit	512
10 bit	1028

E7F07 (C)

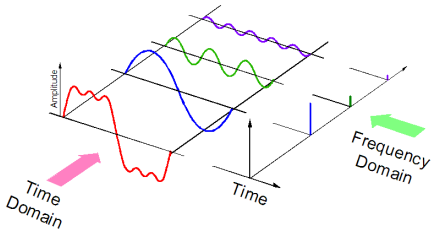

What function can a Fast Fourier Transform perform? **Converting digital signals from the time domain to the frequency domain**

E7F08 (B)
What is the function of decimation with regard to digital filters? **Reducing the effective sample rate by removing samples**

E7F09 (A)
Why is an anti-aliasing digital filter required in a digital decimator? **It removes high-frequency signal components which would otherwise be reproduced as lower frequency components**

E7F10 (A)
What aspect of receiver analog-to-digital conversion determines the maximum receive bandwidth of a Direct Digital Conversion SDR? **Sample rate**

E7F11 (B)
What sets the minimum detectable signal level for an SDR in the absence of atmospheric or thermal noise? **Reference voltage level and sample width in bits**

E7F12 (A)
What digital process is applied to I and Q signals in order to recover the baseband modulation information? **Fast Fourier Transform**

E7F13 (D)
What is the function of taps in a digital signal processing filter? **Provide incremental signal delays for filter algorithms**

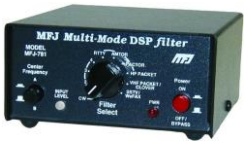

E7F14 (B)
Which of the following would allow a digital signal processing filter to create a sharper filter response? **More taps**

E7F15 (A)
Which of the following is an advantage of a Finite Impulse Response (FIR) filter vs an Infinite Impulse Response (IIR) digital filter? **FIR filters delay all frequency components of the signal by the same amount**

E7F16 (D)
How might the sampling rate of an existing digital signal be adjusted by a factor of 3/4? **Interpolate by a factor of three, then decimate by a factor of four**
***Interpolation** increases the original sampling rate of a sequence to a higher rate. It is the opposite of decimation. Interpolation inserts 0s into the original signal and then applies a low-pass interpolating filter to the expanded sequence.*
***Decimation** is the process of reducing the sampling rate. In practice, this usually implies low-pass-filtering a signal, then throwing away some of its samples.*

E7F17 (D)
What do the letters I and Q in I/Q Modulation represent? **In-phase and Quadrature**
Quadrature means shifted by 90°

E7G Active filters and op-amp circuits: active audio filters; characteristics; basic circuit design; operational amplifiers

Operational Amplifier Tutorial

An** Operational Amplifier, **or op-amp for short, is fundamentally a voltage amplifying device designed to be used with external feedback components such as resistors and capacitors between its output and input terminals. These feedback components determine the resulting function or "operation" of the amplifier and by virtue of the different feedback configurations whether resistive, capacitive or both,

the amplifier can perform a variety of different operations, giving rise to its name of "Operational Amplifier".

An** Operational Amplifier **is basically a three-terminal device which consists of two high impedance inputs, one called the Inverting Input, marked with a negative or "minus" sign, (-) and the other one called the Non-inverting Input, marked with a positive or "plus" sign (+). The output port which can both sink and source either a voltage or a current. In a linear operational amplifier, the output signal is the amplification factor, known as the amplifiers gain (A) multiplied by the value of the input signal and depending on the nature of these input and output signals, there can be four different classifications of operational amplifier gain.

Voltage -Voltage "in" and Voltage "out"
Current -Current "in" and Current "out"
Transconductance -Voltage "in" and Current "out"
Transresistance -Current "in" and Voltage "out"

Since most of the circuits dealing with operational amplifiers are voltage amplifiers, we will limit the tutorials in this section to voltage amplifiers only, (Vin and Vout).

The output voltage signal from an Operational Amplifier is the difference between the signals being applied to its two individual inputs. In other words, an op-amps output signal is the difference between the two input signals as the input stage of an Operational Amplifier is in fact a differential amplifier.

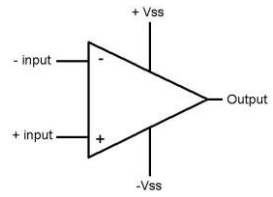

An Operational Amplifier

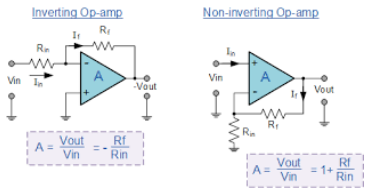

Op-amp Parameter and Idealised Characteristic

Open Loop Gain - Infinite
Input impedance-Infinite
Output impedance - Zero
Bandwidth, (BW) -Infinite
Offset Voltage -Zero

E7G01 (A)
What is the typical output impedance of an integrated circuit op-amp? **Very low**

E7G02 (D)
What is the effect of ringing in a filter? **Undesired oscillations added to the desired signal**
E7G03 (D)
What is the typical input impedance of an integrated circuit op-amp? **Very high**

E7G04 (C)
What is meant by the term op-amp input offset voltage? **The differential input voltage needed to bring the open loop output voltage to zero**

E7G05 (A)
How can unwanted ringing and audio instability be prevented in a multi-section op-amp RC audio filter circuit? **Restrict both gain and Q**

E7G06 (D)
Which of the following is the most appropriate use of an op-amp active filter? **As an audio filter in a receiver**

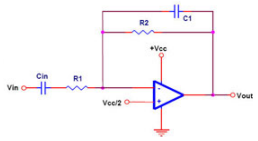

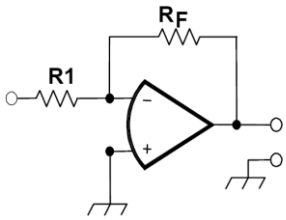

Figure E7-4

E7G07 (C)
What magnitude of voltage gain can be expected from the circuit in Figure E7-4 when R1 is 10 ohms and RF is 470 ohms? **47**

Gain= RF ÷ R1 or Gain = 470 ÷ 10 or gain = 47

E7G08 (D)
How does the gain of an ideal operational amplifier vary with frequency? **It does not vary with frequency**

E7G09 (D)
What will be the output voltage of the circuit shown in Figure E7-4 if R1 is 1000 ohms, RF is 10,000 ohms, and + 0.23 volts DC is applied to the input? **-2.3 volts**

Gain= RF ÷ R1 or Gain = 10,000 ÷ 1000 or gain = 10

Output is input multiplied by gain times -1* or Output = 0.23 x 10 x -1 or -2.3 volt

** the multiply by -1 comes from the fact that this an inverting configuration*

E7G10 (C)
What absolute voltage gain can be expected from the circuit in Figure E7-4 when R1 is 1800 ohms and RF is 68 kilohms? **38**

Gain= RF ÷ R1 or Gain = 68000 ÷ 1800 or gain = 37.77

E7G11 (B)
What absolute voltage gain can be expected from the circuit in Figure E7-4 when R1 is 3300 ohms and RF is 47 kilohms? **14**

Gain= RF ÷ R1 or Gain = 47,000 ÷ 3,300 or gain = 14

E7G12 (A)
What is an integrated circuit operational amplifier? **A high-gain, direct-coupled differential amplifier with very high input impedance and very low output impedance**

E7H Oscillators and signal sources: types of oscillators; synthesizers and phase-locked loops; direct digital synthesizers; stabilizing thermal drift; microphonics; high accuracy oscillators

E7H01 (D)
What are three oscillator circuits used in Amateur Radio equipment? **Colpitts, Hartley and Pierce**

E7H02 (C)
Which describes a microphonic? **Changes in oscillator frequency due to mechanical vibration**

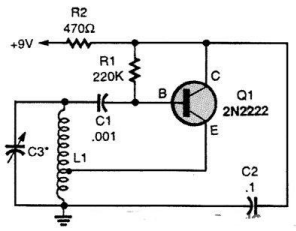

E7H03 (A)
How is positive feedback supplied in a Hartley oscillator? **Through a tapped coil**

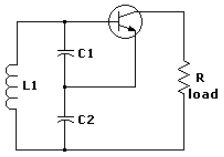

E7H04 (C)
How is positive feedback supplied in a Colpitts oscillator? **Through a capacitive divider**

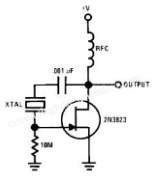

E7H05 (D)
How is positive feedback supplied in a Pierce oscillator? **Through a quartz crystal**

E7H06 (B)
Which of the following oscillator circuits are commonly used in VFOs? **Colpitts and Hartley**

E7H07 (D)
How can an oscillator's microphonic responses be reduced? **Mechanically isolating the oscillator circuitry from its enclosure**

E7H08 (A)
Which of the following components can be used to reduce thermal drift in crystal oscillators?
NP0 capacitors
NPO stands for negative-positive 0 ppm/•C, meaning that for negative or positive shifts in temperature, the capacitance changes 0 part per million, meaning that it has a constant value across a wide range of temperatures; the capacitance value of the NPO capacitor stays constant despite variations in temperature.

E7H09 (A)
What type of frequency synthesizer circuit uses a phase accumulator, lookup table, digital to analog converter, and a low-pass anti-alias filter? **A direct digital synthesizer**

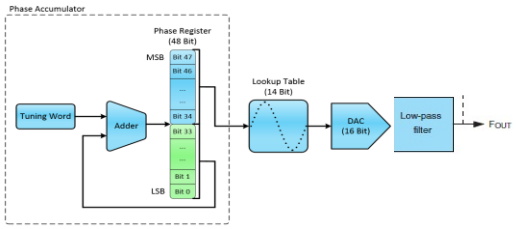

E7H10 (B)
What information is contained in the lookup table of a direct digital frequency synthesizer? **The amplitude values that represent a sine-wave output**

E7H11 (C)
What are the major spectral impurity components of direct digital synthesizers? **Spurious signals at discrete frequencies**

E7H12 (B)
Which of the following must be done to insure that a crystal oscillator provides the frequency specified by the crystal manufacturer? **Provide the crystal with a specified parallel capacitance**
Since the circuit the crystal is installed in has capacitance it will affect the crystal frequency if the crystal is not manufactured with that parallel capacitance in mind.

E7H13 (D)
Which of the following is a technique for providing highly accurate and stable oscillators needed for microwave transmission and reception?
A. Use a GPS signal reference
B. Use a rubidium stabilized reference oscillator
C. Use a temperature-controlled high Q dielectric resonator
D. All of these choices are correct

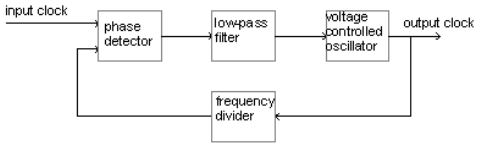

E7H14 (C)
What is a phase-locked loop circuit**?** **An electronic servo loop consisting of a phase detector, a low-pass filter, a voltage-controlled oscillator, and a stable reference oscillator**

E7H15 (D)
Which of these functions can be performed by a phase-locked loop? **Frequency synthesis, FM demodulation**

SUBELEMENT E8 - SIGNALS AND EMISSIONS [4 Exam Questions - 4 Groups]

E8A AC waveforms: sine, square, sawtooth and irregular waveforms; AC measurements; average and PEP of RF signals; Fourier analysis; Analog to digital conversion: Digital to Analog conversion

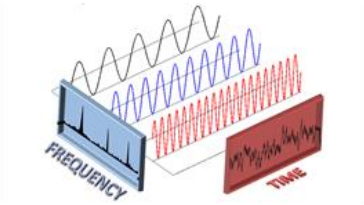

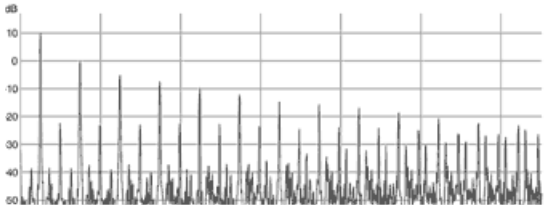

E8A01 (A)
What is the name of the process that shows that a square wave is made up of a sine wave plus all of its odd harmonics? **Fourier analysis**

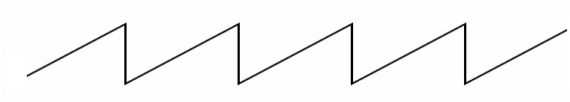

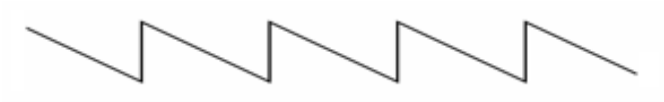

E8A02 (C)
What type of wave has a rise time significantly faster than its fall time (or vice versa)? **A sawtooth wave**

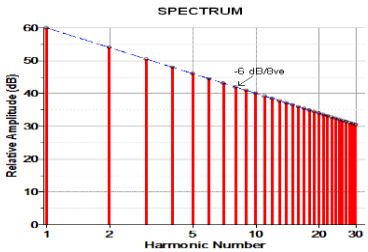

E8A03 (A)
What type of wave does a Fourier analysis show to be made up of sine waves of a given fundamental frequency plus all of its harmonics? **A sawtooth wave**

E8A04 (B)
What is "dither" with respect to analog to digital converters? **A small amount of noise added to the input signal to allow more precise representation of a signal over time**

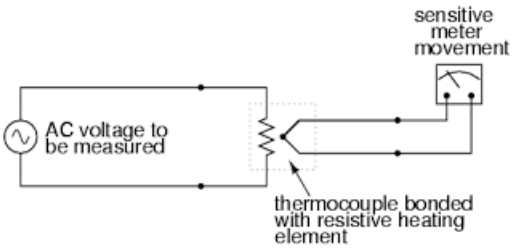

E8A05 (D)
What would be the most accurate way of measuring the RMS voltage of a complex waveform?
By measuring the heating effect in a known resistor

E8A06 (A)
What is the approximate ratio of PEP-to-average power in a typical single-sideband phone signal?
2.5 to 1
PEP is Peak Envelope Power

E8A07 (B)
What determines the PEP-to-average power ratio of a single-sideband phone signal? **The characteristics of the modulating signal**
Speech processing can be used to change the average to peak power ratio of a SSB signal

E8A08 (C)
Why would a direct or flash conversion analog-to-digital converter be useful for a software defined radio?
Very high speed allows digitizing high frequencies

E8A09 (D)
How many levels can an analog-to-digital converter with 8 bit resolution encode? **256**

Bit	Resolution
1	2
2	4
3	8
4	16
5	32
6	64
7	128
8	256

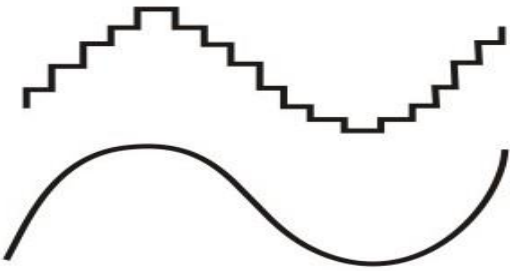

E8A10 (C)
What is the purpose of a low pass filter used in conjunction with a digital-to-analog converter?
Remove harmonics from the output caused by the discrete analog levels generated

E8A11 (D)
What type of information can be conveyed using digital waveforms?
A. Human speech
B. Video signals
C. Data
D. All of these choices are correct

E8A12 (C)
What is an advantage of using digital signals instead of analog signals to convey the same information?
Digital signals can be regenerated multiple times without error

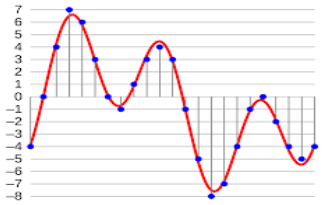

E8A13 (A)
Which of these methods is commonly used to convert analog signals to digital signals?
Sequential sampling

E8B Modulation and demodulation: modulation methods; modulation index and deviation ratio; frequency and time division multiplexing; Orthogonal Frequency Division Multiplexing

E8B01 (D)
What is the term for the ratio between the frequency deviation of an RF carrier wave and the modulating frequency of its corresponding FM-phone signal? **Modulation index**

Modulation index = $\Delta f \div f_m$

Where Δf= frequency deviation and f_m = modulation frequency

E8B02 (D)
How does the modulation index of a phase-modulated emission vary with RF carrier frequency (the modulated frequency)? **It does not depend on the RF carrier frequency**
Modulation index is only dependent on the frequency deviation and the modulating frequency (see answer to E8B01 above).

E8B03 (A)
What is the modulation index of an FM-phone signal having a maximum frequency deviation of 3000 Hz either side of the carrier frequency when the modulating frequency is 1000 Hz? **3**

Modulation index = $\Delta f \div f_m$ or Modulation index = 3,000 ÷ 1,000 or 3

E8B04 (B)
What is the modulation index of an FM-phone signal having a maximum carrier deviation of plus or minus 6 kHz when modulated with a 2 kHz modulating frequency? **3**

Modulation Index = $\Delta f \div f_m$ or Modulation index or 6,000 ÷ 2,000 or 3

E8B05 (D)
What is the deviation ratio of an FM-phone signal having a maximum frequency swing of plus-or-minus 5 kHz when the maximum modulation frequency is 3 kHz? **1.67**

deviation ratio = deviation ÷ modulation frequency or 5 ÷3 or 1.67

Deviation ratio = max deviation ÷ max modulation frequency

This is different than Modulation Index that describes a single combination of deviation and modulating frequency. Deviation ratio on the other hand is based on the maximum deviation and the maximum modulating frequency that the channel can have

E8B06 (A)
What is the deviation ratio of an FM-phone signal having a maximum frequency swing of plus or minus 7.5 kHz when the maximum modulation frequency is 3.5 kHz? **2.14**

deviation ratio = max deviation ÷ max modulation frequency or 7.5 ÷ 3.5 or 2.14

E8B07 (A)
Orthogonal Frequency Division Multiplexing is a technique used for which type of amateur communication? **High speed digital modes**
Orthogonal Frequency Division Multiplexing (OFDM) is a method of encoding digital data on multiple carrier frequencies. OFDM has developed into a popular scheme for wideband digital communication, used in applications such as digital television and audio broadcasting, DSL Internet access, wireless networks, power line networks, and 4G mobile communications.

E8B08 (D)
What describes Orthogonal Frequency Division Multiplexing? **A digital modulation technique using subcarriers at frequencies chosen to avoid intersymbol interference**
OFDM is a frequency-division multiplexing (FDM) scheme used as a digital multi-carrier modulation method. A large number of closely spaced orthogonal sub-carrier signals are used to carry data on several parallel data streams or channels. Each sub-carrier is modulated with a conventional modulation scheme (such as quadrature amplitude modulation or phase-shift keying) at a low symbol rate, maintaining total data rates similar to conventional single-carrier modulation schemes in the same bandwidth.

E8B09 (B)
What is meant by deviation ratio? **The ratio of the maximum carrier frequency deviation to the highest audio modulating frequency**
deviation ratio = max deviation ÷ max modulation frequency

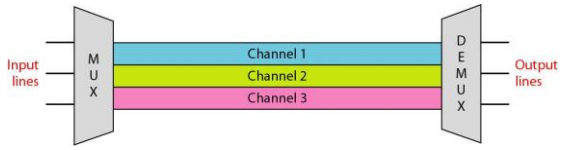

E8B10 (B)
What describes frequency division multiplexing**?** **Two or more information streams are merged into a baseband, which then modulates the transmitter**

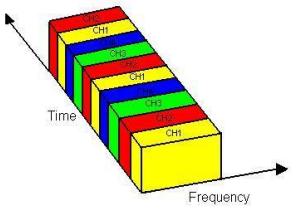

E8B11 (B)
What is digital time division multiplexing? **Two or more signals are arranged to share discrete time slots of a data transmission**

E8C Digital signals: digital communication modes; information rate vs bandwidth; error correction

E8C01 (C)
How is Forward Error Correction implemented? **By transmitting extra data that may be used to detect and correct transmission errors**
Forward error correction (FEC) is a digital signal processing technique used to enhance data reliability. It does this by introducing redundant data, called error correcting code, prior to data transmission or storage. FEC provides the receiver with the ability to correct errors without a reverse channel to request the retransmission of data.

E8C02 (C)
What is the definition of symbol rate in a digital transmission? **The rate at which the waveform of a transmitted signal changes to convey information**
In digital communications, symbol rate, also known as baud rate and modulation rate, is the number of symbol changes, waveform changes, or signaling events, across the transmission medium per time unit using a digitally modulated signal. The symbol rate is measured in baud or symbols per second.

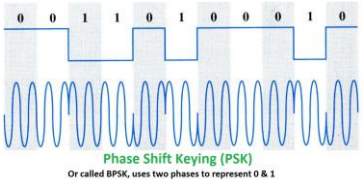

E8C03 (A)
When performing phase shift keying, why is it advantageous to shift phase precisely at the zero crossing of the RF carrier? **This results in the least possible transmitted bandwidth for the particular mode**

E8C04 (C)
What technique is used to minimize the bandwidth requirements of a PSK31 signal?
Use of sinusoidal data pulses
PSK31 or "Phase Shift Keying, 31 Baud" is a popular computer-soundcard-generated radio-teletype mode, used primarily by amateur radio operators to conduct real-time keyboard-to-keyboard chat, most often using frequencies in the high frequency amateur radio bands. PSK31 is distinguished from other digital modes in that it is specifically tuned to have a data rate close to typing speed, and has an extremely narrow bandwidth, allowing many conversations in the same bandwidth as a single voice channel. This narrow bandwidth also concentrates the RF energy in a very narrow bandwidth, allowing relatively low-power equipment to communicate globally using the same skywave propagation used by DX stations.

E8C05 (C)
What is the necessary bandwidth of a 13-WPM international Morse code transmission?
Approximately 52 Hz

E8C06 (C)
What is the necessary bandwidth of a 170-hertz shift, 300-baud ASCII transmission? **0.5 kHz**
The bandwidth of the signal depends on the frequency shift used and the speed the data is transmitted. The formula is: BW = (K x Shift) + B Where: BW is the bandwidth; K is a constant that depends on allowable distortion. 1.2 is practical for amateur communications, Shift is the frequency shift in Hz and B is the symbol rate in baud.

BW = (1.2 x 170 Hz) + 300 or 204 = 300 or 504Hz or 0.504 KHz

E8C07 (A)
What is the necessary bandwidth of a 4800-Hz frequency shift, 9600-baud ASCII FM transmission?
15.36 kHz
Again using the equation in E8C06:
BW = (1.2 x 4800 Hz) + 9600 or 5760 + 9600 or 15.36

E8C08 (D)
How does ARQ accomplish error correction? **If errors are detected, a retransmission is requested**
Automatic Repeat request (ARQ), also known as Automatic Repeat Query, is an error-control method for data transmission that uses acknowledgements (messages sent by the receiver indicating that it has correctly received a data frame or packet) and timeouts (specified periods of time allowed to elapse before an acknowledgment is to be received) to achieve reliable data transmission over an unreliable path. If the sender does not receive an acknowledgment before the timeout, it usually re-transmits the frame/packet until the sender receives an acknowledgment or exceeds a predefined number of re-transmissions.

E8C09 (D)
Which is the name of a digital code where each preceding or following character changes by only one bit?
Gray code
Gray code is a binary numeral system where two successive values differ in only one bit (binary digit). Today, Gray codes are widely used to facilitate error correction in digital communications such as digital terrestrial television and some cable TV systems.

E8C10 (D)
What is an advantage of Gray code in digital communications where symbols are transmitted as multiple bits **It facilitates error detection**

E8C11 (A)
What is the relationship between symbol rate and baud? **They are the same**
The speed of a data stream is expressed in bits per second (bits/s or bps). The data rate is a function of the duration of the bit or bit time

Baud rate refers to the number of signal or symbol changes that occur per second. A symbol is one of several voltage, frequency, or phase changes.

NRZ (Non Return to Zero) binary has two symbols, one for each bit 0 or 1, that represent voltage levels. In this case, the baud or symbol rate is the same as the bit rate. However, it's possible to have more than two symbols per transmission interval, whereby each symbol represents multiple bits.

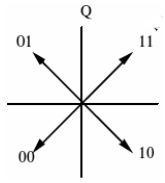

Quadrature Phase Shift Keying (QPSK) example where one symbol change can represent one of 4 values:

E8D Keying defects and overmodulation of digital signals; digital codes; spread spectrum

E8D01 (A)
Why are received spread spectrum signals resistant to interference? **Signals not using the spread spectrum algorithm are suppressed in the receiver**

E8D02 (B)
What spread spectrum communications technique uses a high speed binary bit stream to shift the phase of an RF carrier? **Direct sequence**
Spread spectrum systems are such that they transmit the message bearing signals using a bandwidth that is in excess of the bandwidth that is actually needed by the message signal. This spreading of the transmitted signal over a large bandwidth makes the resulting wideband signal appear as a noise signal, which allows greater resistance to intentional and unintentional interference with the transmitted signal.

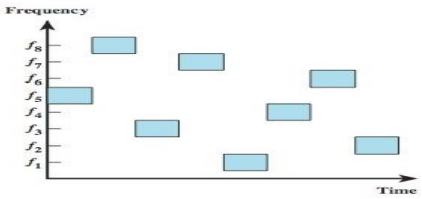

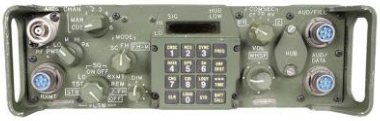

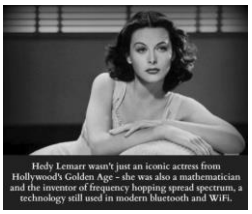

E8D03 (D)
How does the spread spectrum technique of frequency hopping work? **The frequency of the transmitted signal is changed very rapidly according to a particular sequence also used by the receiving station**

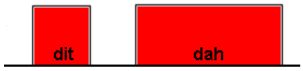

E8D04 (C)
What is the primary effect of extremely short rise or fall time on a CW signal? **The generation of key clicks**

E8D05 (A)
What is the most common method of reducing key clicks? **Increase keying waveform rise and fall times**

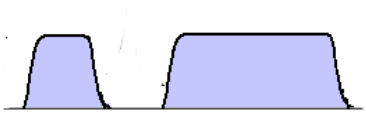

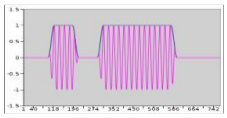

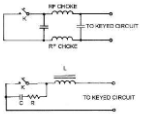

E8D06 (B)
Which of the following indicates likely overmodulation of an AFSK signal such as PSK or MFSK?
Strong ALC action
AFSK is Amplitude Frequency Shift Keying, PSK is Phase Shift Keying, and MFSK is Multiple Frequency Shift Keying.

E8D07 (D)
What is a common cause of over modulation of AFSK signals? **Excessive transmit audio levels**

E8D08 (D)
What parameter might indicate that excessively high input levels are causing distortion in an AFSK signal? **Intermodulation Distortion (IMD)**

E8D09 (D)
What is considered a good minimum IMD level for an idling PSK signal? **-30 dB**
IMD is Intermodulation Distortion

E8D10 (B)
What are some of the differences between the Baudot digital code and ASCII? **Baudot uses 5 data bits per character, ASCII uses 7 or 8; Baudot uses 2 characters as letters/figures shift codes, ASCII has no letters/figures shift code**
ASCII code allows the transmission of both upper and lower case characters without using special shift codes. ASCII stands for American Standard Code for Information Interchange. ASCII code is a numerical representation of a character such as 'a', 'A' '@' or an action of some sort. Baudot only supports upper case letters.

E8D11 (C)
What is one advantage of using ASCII code for data communications? **It is possible to transmit both upper and lower case text**

E8D12 (D)
What is the advantage of including a parity bit with an ASCII character stream? **Some types of errors can be detected**

Original Data	Even Parity	Odd Parity
0 0 0 0 0 0 0 0	0	1
0 1 0 1 1 0 1 1	1	0
0 1 0 1 0 1 0 1	0	1
1 1 1 1 1 1 1 1	0	1
1 0 0 0 0 0 0 0	1	0
0 1 0 0 1 0 0 1	1	0

SUBELEMENT E9 - ANTENNAS AND TRANSMISSION LINES [8 Exam Questions - 8 Groups]

E9A Basic Antenna parameters: radiation resistance, gain, beamwidth, efficiency, beamwidth; effective radiated power, polarization

E9A01 (C)
What describes an isotropic antenna? **A theoretical antenna used as a reference for antenna gain**

E9A02 (D)
What antenna has no gain in any direction? **Isotropic antenna**

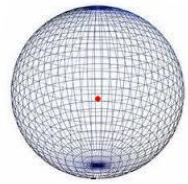

VSWR Tutorial

The term VSWR stands For Voltage Standing Wave Ratio frequently referred to as SWR. VSWR and SWR refer to the same thing and are used interchangeably. When we connect a transmitter to an antenna we want all the power to reach the antenna and all the power arriving at the antenna to be radiated as an electromagnetic wave. When antennas and transmission lines are not perfectly matched (exactly the same impedance as the transmitter) and some of the power we send to the antenna gets reflected back to the transmitter. The ratio of the power flowing to the antenna to the power reflected is VSWR. If we were to cut a slot in the transmission line we were feeding the antenna with we would see a peak and valley in the RF voltage on the center conductor occurring every quarter wavelength. VSWR is simply the maximum voltage on the transmission line divided by the minimum voltage on the transmission line. If the maximum voltage was 1 volt and the minimum voltage was 0.80 volts the VSWR would be 1.00 ÷ 0.80 or 1.25. When we state the VSWR we always relate it to one so we would say we have a VSWR of 1.25 : 1.

There are additional ways to express the mismatch between the Transmitter and antenna. They are:

1. ***Reflection Coefficient and Return Loss. Reflection coefficient is the VSWR-1 divided by the VSWR+1 or in the above example Reflection coefficient would be (1.25 -1) ÷ (1.25 +1) or 0.25 ÷ 2.25 or 0.11. The lower the reflection coefficient, the better the match is between the transmitter and the transmission line and the antenna.***

2. ***Return loss is simply the amount of power being returned from the Transmission line and the antenna to the transmitter expressed in dB relative to the forward power. A poor match would be a low dB number indicating there is little loss between the transmitted power and the reflected power. A higher number would indicate more loss between the transmitter and the antenna and the forward power therefore the antenna was radiating the power more efficiently.***

There is a table showing the relationship between VSWR, Reflection Coefficient and Return Loss in the appendix.

E9A03 (A)
Why would one need to know the feed point impedance of an antenna? **To match impedances in order to minimize standing wave ratio on the transmission line**
When the feed point impedance of the antenna is matched to the transmitter and transmission line impedance you achieve maximum power transfer from the transmitter to the antenna.

E9A04 (B)
Which of the following factors may affect the feed point impedance of an antenna? **Antenna height, conductor length / diameter ratio and location of nearby conductive objects**

E9A05 (D)
What is included in the total resistance of an antenna system? **Radiation resistance plus ohmic resistance**

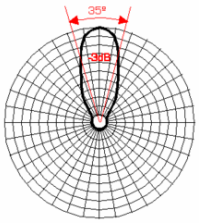

E9A06 (D)
How does the beamwidth of an antenna vary as the gain is increased? **It decreases**

E9A07 (A)
What is meant by antenna gain? **The ratio of the radiated signal strength of an antenna in the direction of maximum radiation to that of a reference antenna**

What is meant by antenna bandwidth? **The frequency range over which an antenna satisfies a performance requirement**

E9A09 (B)
How is antenna efficiency calculated? **(radiation resistance / total resistance) x 100 per cent**

E9A10 (A)
Which of the following choices is a way to improve the efficiency of a ground-mounted quarter-wave vertical antenna? **Install a good radial system**

E9A11 (C)
Which of the following factors determines ground losses for a ground-mounted vertical antenna operating in the 3 MHz to 30 MHz range? **Soil conductivity**

E9A12 (A)
How much gain does an antenna have compared to a 1/2-wavelength dipole when it has 6 dB gain over an isotropic antenna? **3.85 dB**
dB_d (dipole gain over an Isotropic antenna) = - 2.15 dB or 6dB-2.15dB or 3.85dB

E9A13 (B)
How much gain does an antenna have compared to a 1/2-wavelength dipole when it has 12 dB gain over an isotropic antenna? **9.85 dB**
dB_d = dB_i -2.15 dB or 12dB_i -2.15dB or 9.85dB

E9A14 (C)
What is meant by the radiation resistance of an antenna? **The value of a resistance that would dissipate the same amount of power as that radiated from an antenna**

E9A15 (D)
What is the effective radiated power relative to a dipole of a repeater station with 150 watts transmitter power output, 2 dB feed line loss, 2.2 dB duplexer loss, and 7 dBd antenna gain? **286 watts**

150 watts- (-2dB -2.2 dB +7dB) or 150 watts + 2.8 dB

2.8 dB = 10log (P/ 150 watts) or ((2.8÷10) ^(0.28) x (P/150)) or P=1.90 x 150 or P=285.8 Watts

E9A16 (A)
What is the effective radiated power relative to a dipole of a repeater station with 200 watts transmitter power output, 4 dB feed line loss, 3.2 dB duplexer loss, 0.8 dB circulator loss, and 10 dBd antenna gain? **317 watts**

200 watts (-4dB - 3.2dB -0.8dB +10dB) or 200 watts + 2 dB

2 dB = 10log (P/ 200 watts) or ((2 ÷10) ^0.28) x (P/200) or P=1.58 x 200 or P=316.9 Watts

E9A17 (B)
What is the effective radiated power of a repeater station with 200 watts transmitter power output, 2 dB feed line loss, 2.8 dB duplexer loss, 1.2 dB circulator loss, and 7 dBi antenna gain? **252 watts**

200 watts (-2dB -2.8dB -1.2dB +7dB) or 200 watts + 1 dB

1 dB = 10log (P/ 200 watts) or ((1÷10) ^0.28) x (P/200) or P=1.25 x 200 or P=251.7 Watts

E9A18 (C)
What term describes station output, taking into account all gains and losses? **Effective radiated power**

E9B Antenna patterns: E and H plane patterns; gain as a function of pattern; antenna design

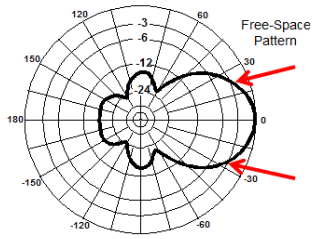

Figure E9-1

E9B01 (B)
In the antenna radiation pattern shown in Figure E9-1, what is the 3 dB beam-width? **25 degrees**

E9B02 (B)
In the antenna radiation pattern shown in Figure E9-1, what is the front-to-back ratio? **18 dB**

E9B03 (B)
In the antenna radiation pattern shown in Figure E9-1, what is the front-to-side ratio? **14 dB**

E9B04 (D)
What may occur when a directional antenna is operated at different frequencies within the band for which it was designed? **The gain may change depending on frequency**

Figure E9-2

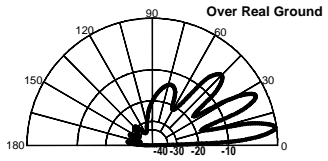

E9B05 (A)
What type of antenna pattern over real ground is shown in Figure E9-2? **Elevation**

E9B06 (C)
What is the elevation angle of peak response in the antenna radiation pattern shown in Figure E9-2?
7.5 degrees

E9B07 (C)
How does the total amount of radiation emitted by a directional gain antenna compare with the total amount of radiation emitted from an isotropic antenna, assuming each is driven by the same amount of power? **They are the same**

E9B08 (A)
How can the approximate beam-width in a given plane of a directional antenna be determined?
Note the two points where the signal strength of the antenna is 3 dB less than maximum and compute the angular difference

E9B09 (B)
What type of computer program technique is commonly used for modeling antennas? **Method of Moments**

E9B10 (A)
What is the principle of a Method of Moments analysis? **A wire is modeled as a series of segments, each having a uniform value of current**

E9B11 (C)
What is a disadvantage of decreasing the number of wire segments in an antenna model below the guideline of 10 segments per half-wavelength? **The computed feed point impedance may be incorrect**

E9B12 (D)
What is the far field of an antenna**?** **The region where the shape of the antenna pattern is independent of distance**

E9B13 (B)
What does the abbreviation NEC stand for when applied to antenna modeling programs?
Numerical Electromagnetic Code

E9B14 (D)
What type of information can be obtained by submitting the details of a proposed new antenna to a modeling program?
A. SWR vs frequency charts
B. Polar plots of the far field elevation and azimuth patterns
C. Antenna gain
D. All of these choices are correct

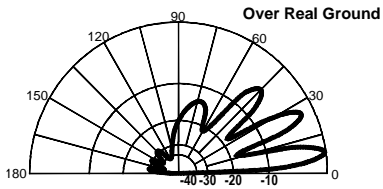

Figure E9-2

E9B15 (B)
What is the front-to-back ratio of the radiation pattern shown in Figure E9-2? **28 dB**

E9B16 (A)
How many elevation lobes appear in the forward direction of the antenna radiation pattern shown in Figure E9-2? **4**

E9C Wire and phased array antennas: rhombic antennas; effects of ground reflections; e-off angles; Practical wire antennas: Zepps, OCFD, loops

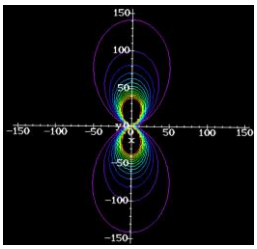

E9C01 (D)
What is the radiation pattern of two 1/4-wavelength vertical antennas spaced 1/2-wavelength apart and fed 180 degrees out of phase? **A figure-8 oriented along the axis of the array**

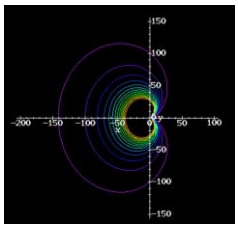

E9C02 (A)
What is the radiation pattern of two 1/4 wavelength vertical antennas spaced 1/4 wavelength apart and fed 90 degrees out of phase? **Cardioid**

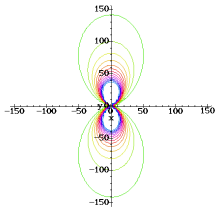

E9C03 (C)
What is the radiation pattern of two 1/4 wavelength vertical antennas spaced a 1/2 wavelength apart and fed in phase? **A Figure-8 broadside to the axis of the array**

E9C04 (B)
What happens to the radiation pattern of an unterminated long wire antenna as the wire length is increased? **The lobes align more in the direction of the wire**

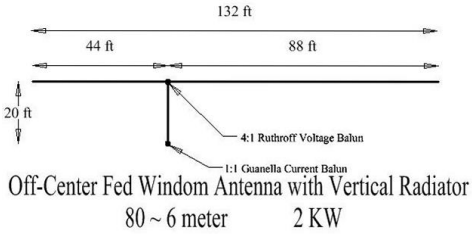

E9C05 (A)
What is an OCFD antenna? **A dipole feed approximately 1/3 the way from one end with a 4:1 balun to provide multiband operation**

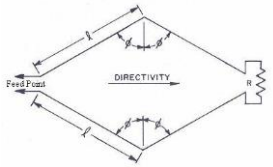

E9C06 (B)
What is the effect of a terminating resistor on a rhombic antenna? **It changes the radiation pattern from bidirectional to unidirectional**

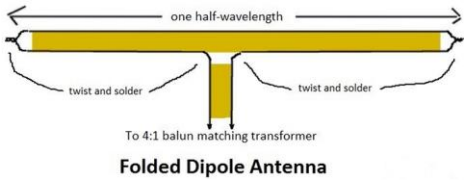

E9C07 (A)
What is the approximate feed point impedance at the center of a two-wire folded dipole antenna? **300 ohms**

E9C08 (C)
What is a folded dipole antenna? **A dipole consisting of one wavelength of wire forming a very thin loop**

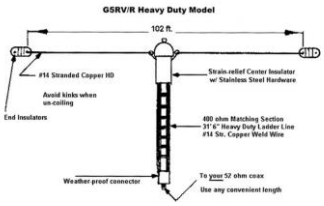

E9C09 (A)
What is a G5RV antenna? **A multi-band dipole antenna fed with coax and a balun through a selected length of open wire transmission line**

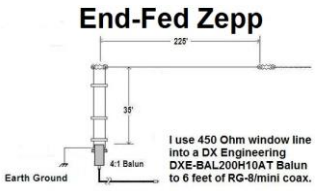

E9C10 (B)
Which of the following describes a Zepp antenna? **An end fed dipole antenna**

E9C11 (D)
How is the far-field elevation pattern of a vertically polarized antenna affected by being mounted over seawater versus rocky ground? **The low-angle radiation increases**
Low angle radiation is better for long distance communication.

E9C12 (C)
Which of the following describes an extended double Zepp antenna? **A center fed 1.25 wavelength antenna (two 5/8 wave elements in phase)**

E9C13 (C)
What is the main effect of placing a vertical antenna over an imperfect ground? **It reduces low-angle radiation**

E9C14 (B)
How does the performance of a horizontally polarized antenna mounted on the side of a hill compare with the same antenna mounted on flat ground? **The main lobe takeoff angle decreases in the downhill direction**

E9C15 (B)
How does the radiation pattern of a horizontally polarized 3-element beam antenna vary with its height above ground? **The main lobe takeoff angle decreases with increasing height**

E9D Directional antennas: gain; Yagi Antennas; losses; SWR bandwidth; antenna efficiency; shortened and mobile antennas; RF Grounding

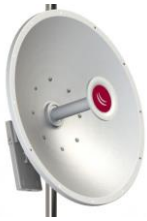

E9D01 (C)
How does the gain of an ideal parabolic dish antenna change when the operating frequency is doubled?
Gain increases by 6 dB

E9D02 (C)
How can linearly polarized Yagi antennas be used to produce circular polarization? **Arrange two Yagis perpendicular to each other with the driven elements at the same point on the boom fed 90 degrees out of phase**

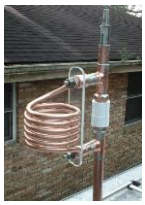

E9D03 (A)
Where should a high Q loading coil be placed to minimize losses in a shortened vertical antenna?
Near the center of the vertical radiator

E9D04 (C)
Why should an HF mobile antenna loading coil have a high ratio of reactance to resistance?
To minimize losses

E9D05 (A)
What is a disadvantage of using a multiband trapped antenna? **It might radiate harmonics**

E9D06 (B)
What happens to the bandwidth of an antenna as it is shortened through the use of loading coils?
It is decreased

E9D07 (D)
What is an advantage of using top loading in a shortened HF vertical antenna?
Improved radiation efficiency

E9D08 (B)
What happens as the Q of an antenna increases? **The SWR bandwidth decreases gain is reduced**

E9D09 (D)
What is the function of a loading coil used as part of an HF mobile antenna? **To cancel capacitive reactance**

E9D10 (B)
What happens to feed point impedance at the base of a fixed length HF mobile antenna as the frequency of operation is lowered? **The radiation resistance decreases and the capacitive reactance increases**

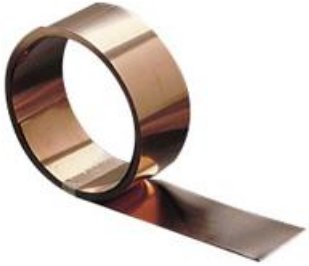

E9D11 (B)
Which of the following types of conductors would be best for minimizing losses in a station's RF ground system? **A wide flat copper strap**

E9D12 (C)
Which of the following would provide the best RF ground for your station? **An electrically short connection to 3 or 4 interconnected ground rods driven into the Earth**

E9D13 (B)
What usually occurs if a Yagi antenna is designed solely for maximum forward gain? **The front-to-back ratio decreases**

E9E Matching: matching antennas to feed lines; phasing lines; power dividers

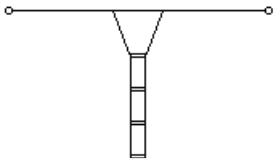

E9E01 (B)
What system matches a higher impedance transmission line to a lower impedance antenna by connecting the line to the driven element in two places spaced a fraction of a wavelength each side of element center?
The delta matching system

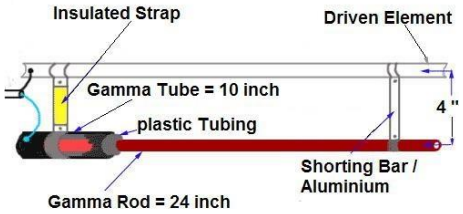

E9E02 (A)
What is the name of an antenna matching system that matches an unbalanced feed line to an antenna by feeding the driven element both at the center of the element and at a fraction of a wavelength to one side of center? **The gamma match**

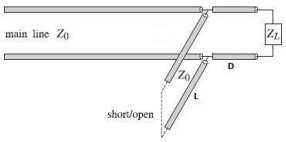

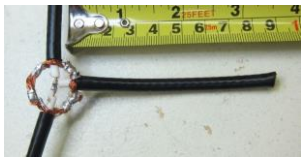

E9E03 (D)
What is the name of the matching system that uses a section of transmission line connected in parallel with the feed line at or near the feed point? **The stub match**

E9E04 (B)
What is the purpose of the series capacitor in a gamma-type antenna matching network?
To cancel the inductive reactance of the matching network

E9E05 (A)
How must the driven element in a 3-element Yagi be tuned to use a hairpin matching system?
The driven element reactance must be capacitive

E9E06 (C)

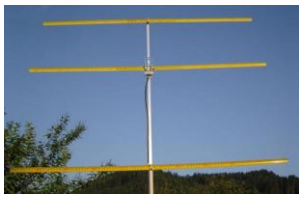

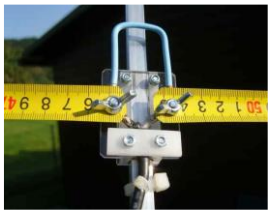

What is the equivalent lumped-constant network for a hairpin matching system of a 3-element Yagi? **A shunt inductor**

E9E07 (B)
What term best describes the interactions at the load end of a mismatched transmission line?
Reflection coefficient

E9E08 (D)
Which of the following measurements is characteristic of a mismatched transmission line?
An SWR greater than 1:1

E9E09 (C)
Which of these matching systems is an effective method of connecting a 50 ohm coaxial cable feed line to a grounded tower so it can be used as a vertical antenna? **Gamma match**

E9E10 (C)
Which of these choices is an effective way to match an antenna with a 100 ohm feed point impedance to a 50 ohm coaxial cable feed line? **Insert a 1/4-wavelength piece of 75 ohm coaxial cable transmission line in series between the antenna terminals and the 50 ohm feed cable**

E9E11 (B)
What is an effective way of matching a feed line to a VHF or UHF antenna when the impedances of both the antenna and feed line are unknown? **Use the universal stub matching technique**

E9E12 (A)
What is the primary purpose of a phasing line when used with an antenna having multiple driven elements? **It ensures that each driven element operates in concert with the others to create the desired antenna pattern**

E9E13 (C)
What is a use for a Wilkinson divider? **It is used to divide power equally between two 50 ohm loads while maintaining 50 ohm input impedance**
In the field of microwave engineering and circuit design, the Wilkinson Power Divider is a specific class of power divider circuit that can achieve isolation between the output ports while maintaining a matched condition on all ports. The Wilkinson design can also be used as a power combiner because it is made up of passive components and hence reciprocal. First published by Ernest J. Wilkinson in 1960, this circuit finds wide use in radio frequency communication systems utilizing multiple channels since the high degree of isolation between the output ports prevents crosstalk between the individual channels.

E9F Transmission lines: characteristics of open and shorted feed lines; 1/8 wavelength; 1/4 wavelength; 1/2 wavelength; feed lines: coax versus open-wire; velocity factor; electrical length; coaxial cable dielectrics; velocity factor

E9F01 (D)
What is the velocity factor of a transmission line? **The velocity of the wave in the transmission line divided by the velocity of light in a vacuum**

E9F02 (C)
Which of the following determines the velocity factor of a transmission line? **Dielectric materials used in the line**

E9F03 (D)
Why is the physical length of a coaxial cable transmission line shorter than its electrical length? **Electrical signals move more slowly in a coaxial cable than in air**

E9F04 (B)
What is the typical velocity factor for a coaxial cable with solid polyethylene dielectric? **0.66**

E9F05 (C)
What is the approximate physical length of a solid polyethylene dielectric coaxial transmission line that is electrically one-quarter wavelength long at 14.1 MHz? **3.5 meters**
¼ wavelength = (0.25 (300÷14.1))(0.66) or .(25 x 21.28)(0.66) or 5.319 x 0.66 or 3.51 meters

E9F06 (C)
What is the approximate physical length of an air-insulated, parallel conductor transmission line that is electrically one-half wavelength long at 14.10 MHz? **10 meters**
½ wavelength = 0.5 (300÷ 14.1) or 0.5 x 21.28 or 10.6 meters

E9F07 (A)
How does ladder line compare to small-diameter coaxial cable such as RG-58 at 50 MHz? **Lower loss**

E9F08 (A)
What is the term for the ratio of the actual speed at which a signal travels through a transmission line to the speed of light in a vacuum? **Velocity factor**

E9F09 (B)
What is the approximate physical length of a solid polyethylene dielectric coaxial transmission line that is electrically one-quarter wavelength long at 7.2 MHz? **6.9 meters**
¼ wavelength = (300 ÷3.2)(.25)(0.66) or (41.6)(.25)(.66) or (10.42)(0.66) or 6.87 meters

E9F10 (C)
What impedance does a 1/8 wavelength transmission line present to a generator when the line is shorted at the far end? **An inductive reactance**
1/8-wavelength transmission line presents an inductive reactance to a generator when the line is shorted at the far end.

E9F11 (C)
What impedance does a 1/8 wavelength transmission line present to a generator when the line is open at the far end? **A capacitive reactance**
A 1/8-wavelength transmission line presents *a capacitive reactance* ***to a generator when the line is open at the far end.***

E9F12 (D)
What impedance does a 1/4 wavelength transmission line present to a generator when the line is open at the far end? **Very low impedance**
A 1/4-wavelength transmission line presents very low impedance to a generator when the line is open at the far end.

E9F13 (A)
What impedance does a 1/4 wavelength transmission line present to a generator when the line is shorted at the far end? **Very high impedance**
A 1/4-wavelength transmission line presents very high impedance to a generator when the line is shorted at the far end.

E9F14 (B)
What impedance does a 1/2 wavelength transmission line present to a generator when the line is shorted at the far end? **Very low impedance**
There is minimum voltage and maximum current at either end of the line, which corresponds to the condition of a short circuit.

E9F15 (A)
What impedance does a 1/2 wavelength transmission line present to a generator when the line is open at the far end? **Very high impedance**
There is maximum voltage and minimum current at the end of the line, which corresponds to the condition of an open circuit.

E9F16 (D)
Which of the following is a significant difference between foam dielectric coaxial cable and solid dielectric cable, assuming all other parameters are the same?
A. Foam dielectric has lower safe operating voltage limits
B. Foam dielectric has lower loss per unit of length
C. Foam dielectric has higher velocity factor
D. All of these choices are correct

E9G The Smith chart

E9G01 (A)

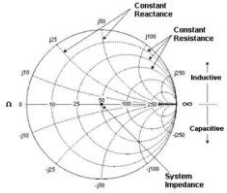

Which of the following can be calculated using a Smith chart? **Impedance along transmission lines**

E9G02 (B)
What type of coordinate system is used in a Smith chart? **Resistance circles and reactance arcs**

E9G03 (C)
Which of the following is often determined using a Smith chart? **Impedance and SWR values in transmission lines**

E9G04 (C)
What are the two families of circles and arcs that make up a Smith chart? **Resistance and reactance**

E9G05 (A)

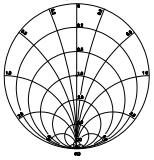

Figure E9-3

What type of chart is shown in Figure E9-3? **Smith chart**

E9G06 (B)
On the Smith chart shown in Figure E9-3, what is the name for the large outer circle on which the reactance arcs terminate? **Reactance axis**

E9G07 (D)
On the Smith chart shown in Figure E9-3, what is the only straight line shown? **The resistance axis**

E9G08 (C)
What is the process of normalization with regard to a Smith chart? **Reassigning impedance values with regard to the prime center**

E9G09 (A)

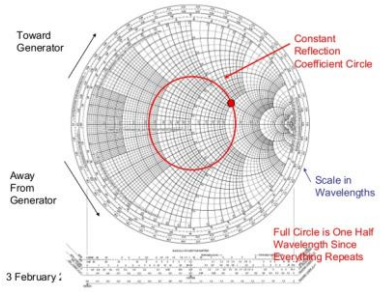

What third family of circles is often added to a Smith chart during the process of solving problems?
Standing wave ratio circles

E9G10 (D)
What do the arcs on a Smith chart represent? **Points with constant reactance**

E9G11 (B)
How are the wavelength scales on a Smith chart calibrated? **In fractions of transmission line electrical wavelength**

E9H Receiving Antennas: radio direction finding antennas; Beverage Antennas; specialized receiving antennas; longwire receiving antennas

E9H01 (D)

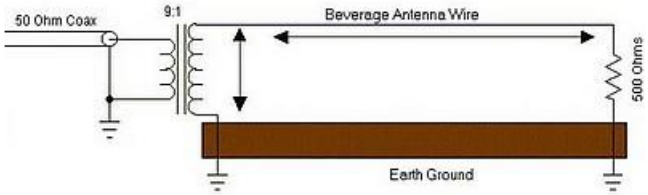

When constructing a Beverage antenna, which of the following factors should be included in the design to achieve good performance at the desired frequency? **It should be one or more wavelengths long**

E9H02 (A)
Which is generally true for low band (160 meter and 80 meter) receiving antennas? **Atmospheric noise is so high that gain over a dipole is not important**

E9H03 DELETED February 1, 2016

E9H04 (B)

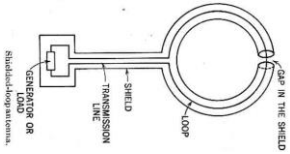

What is an advantage of using a shielded loop antenna for direction finding? **It is electro statically balanced against ground, giving better nulls**

E9H05 (A)

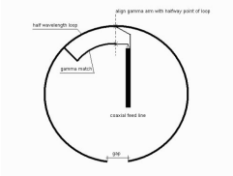

What is the main drawback of a wire-loop antenna for direction finding? **It has a bidirectional pattern**

E9H06 (C)

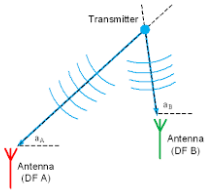

What is the triangulation method of direction finding? **Antenna headings from several different receiving locations are used to locate the signal source**

E9H07 (D)

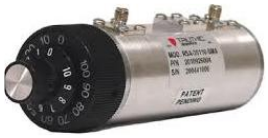

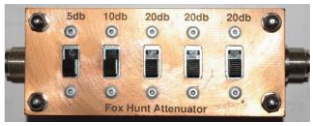

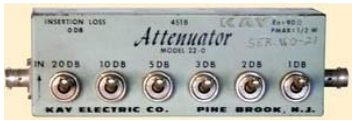

Why is it advisable to use an RF attenuator on a receiver being used for direction finding? **It prevents receiver overload which could make it difficult to determine peaks or nulls**

E9H08 (A)
What is the function of a sense antenna? **It modifies the pattern of a DF antenna array to provide a null in one direction**
The sense antenna picks up signals with equal strength from all directions. An ADF (Automatic Direction Finding) system uses two antennas-a loop antenna and a sense antenna. The loop antenna is highly directional; the strength of the signal it picks up changes with the direction between the antenna and the station. But the signal strength is the same if the station is in front of the antenna or behind it. The signals picked up by both the loop antenna and the sense antenna are fed into the same equipment, and as the two signals mix, they form a pattern that allows the ADF system to measure the exact direction between the loop antenna and the station being received. Using the sense antenna eliminates the problem of 180• ambiguity. It allows the system to distinguish whether the station is in front of the antenna or behind it.

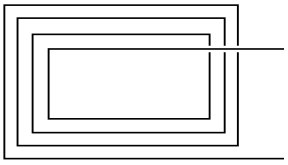

E9H09 (C)
Which of the following describes the construction of a receiving loop antenna? **One or more turns of wire wound in the shape of a large open coil**

E9H10 (D)
How can the output voltage of a multiple turn receiving loop antenna be increased?
By increasing either the number of wire turns in the loop or the area of the loop structure or both

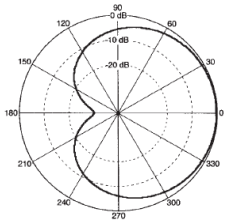

E9H11 (B)
What characteristic of a cardioid pattern antenna is useful for direction finding? **A very sharp single null**

SUBELEMENT E0 -SAFETY - [1 exam question --1 group]

E0A Safety: amateur radio safety practices; RF radiation hazards; hazardous materials; grounding

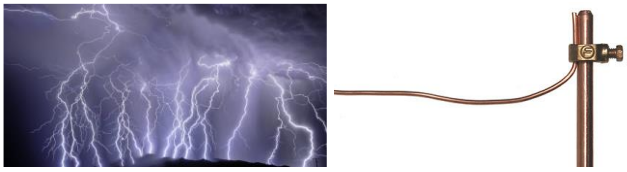

E0A01 (B)
What is the primary function of an external earth connection or ground rod? **Lightning protection**

E0A02 (B)
When evaluating RF exposure levels from your station at a neighbor's home, what must you do?
Make sure signals from your station are less than the uncontrolled MPE limits
When using a gain antenna you must be sure it cannot be pointed directly at the neighbor's home

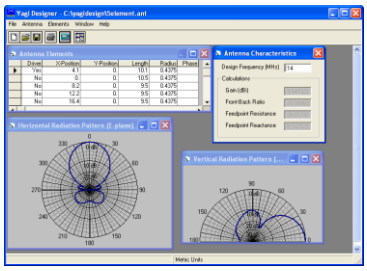

E0A03 (C)
Which of the following would be a practical way to estimate whether the RF fields produced by an amateur radio station are within permissible MPE limits? **Use an antenna modeling program to calculate field strength at accessible locations**

E0A04 (C)
When evaluating a site with multiple transmitters operating at the same time, the operators and licensees of which transmitters are responsible for mitigating over-exposure situations? **Each transmitter that produces 5 percent or more of its MPE limit at accessible locations**
If your 100 watt repeater with a 3db gain antenna is collocated with a 2,000 watt transmitter both licenses are responsible. 5% of 2,000 watts is 0.05 x 2,000 or 200 watts which is your transmitter output with a 3dB gain antenna.

E0A05 (B)
What is one of the potential hazards of using microwaves in the amateur radio bands? **The high gain antennas commonly used can result in high exposure levels**

E0A06 (D)
Why are there separate electric (E) and magnetic (H) field MPE limits?
A. The body reacts to electromagnetic radiation from both the E and H fields
B. Ground reflections and scattering make the field impedance vary with location
C. E field and H field radiation intensity peaks can occur at different locations
D. All of these choices are correct

E0A07 (B)
How may dangerous levels of carbon monoxide from an emergency generator be detected?
Only with a carbon monoxide detector.

E0A08 (C)
What does SAR measure? **The rate at which RF energy is absorbed by the body**
SAR (Specific Absorption Rate) is a measure of the rate at which energy is absorbed by the human body when exposed to a radio frequency (RF) electromagnetic field. The SAR varies with frequency.

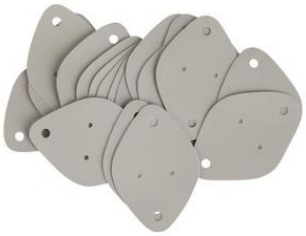

E0A09 (C)
Which insulating material commonly used as a thermal conductor for some types of electronic devices is extremely toxic if broken or crushed and the particles are accidentally inhaled? **Beryllium Oxide**

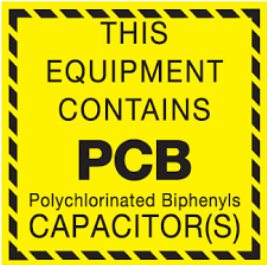

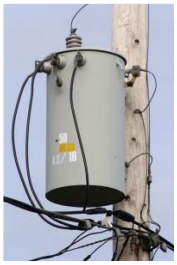

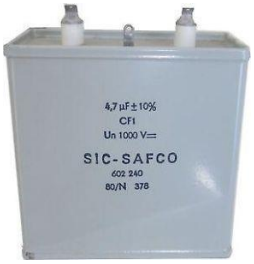

E0A10 (A)
What toxic material may be present in some electronic components such as high voltage capacitors and transformers? **Polychlorinated Biphenyls**

E0A11 (C)
Which of the following injuries can result from using high-power UHF or microwave transmitters?
Localized heating of the body from RF exposure in excess of the MPE limits

Reference materials

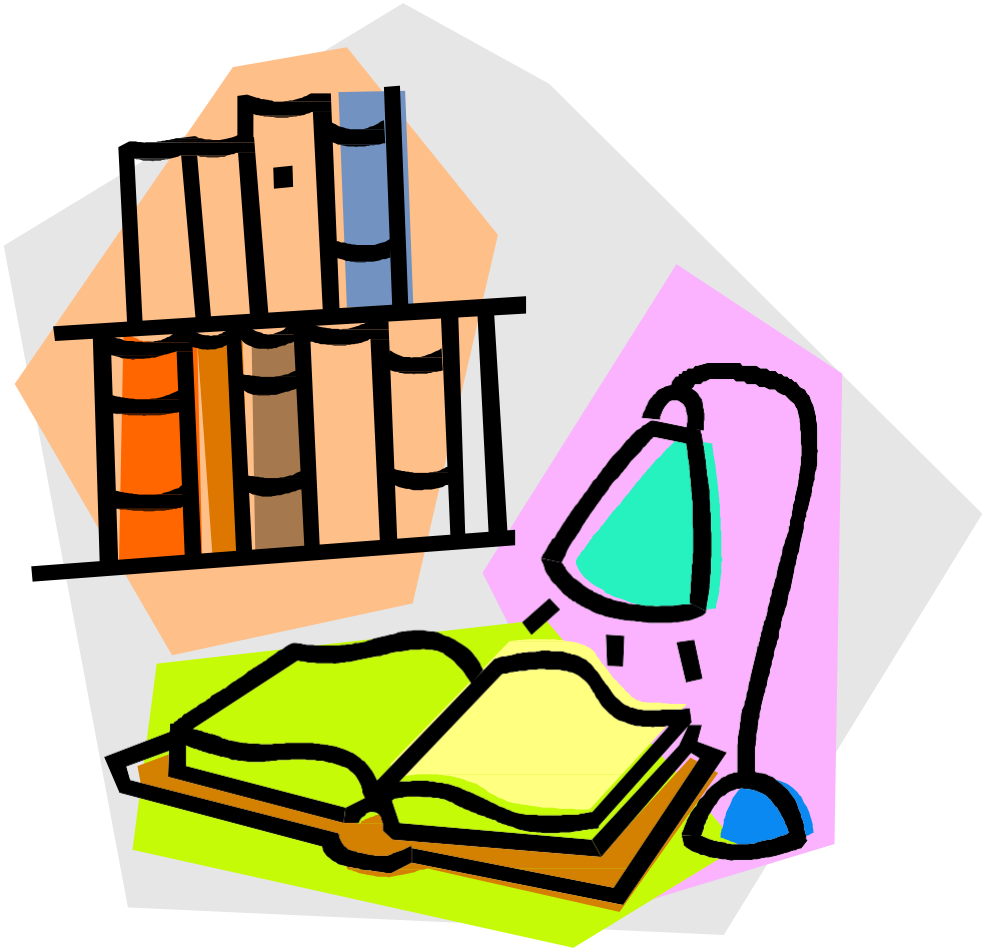

International System of Units (SI)—Metric Units

Prefix	Symbol	————Multiplication Factor———	
exe	E	10+18	1,000,000 000,000,000,000
peta	P	10+15	1,000 000,000,000,000
tera	T	10+12	1,000,000,000,000
giga	G	10+9	1,000,000,000
mega	M	10+6	1,000,000
kilo	k	10+3	1,000
hecto	h	10+2	100
deca	da	10+1	10
(unit)		10+0	1
deci	d	10-1	0.1
centi	c	10-2	0.01
milli	m	10-3	0.001
micro	µ	10-6	0.000001
nano	n	10-9	0.000000001
pico	p	10-12	0.000000000001
femto	f	10-15	0.000000000000001
atto	a	10-18	0.000000000000000001

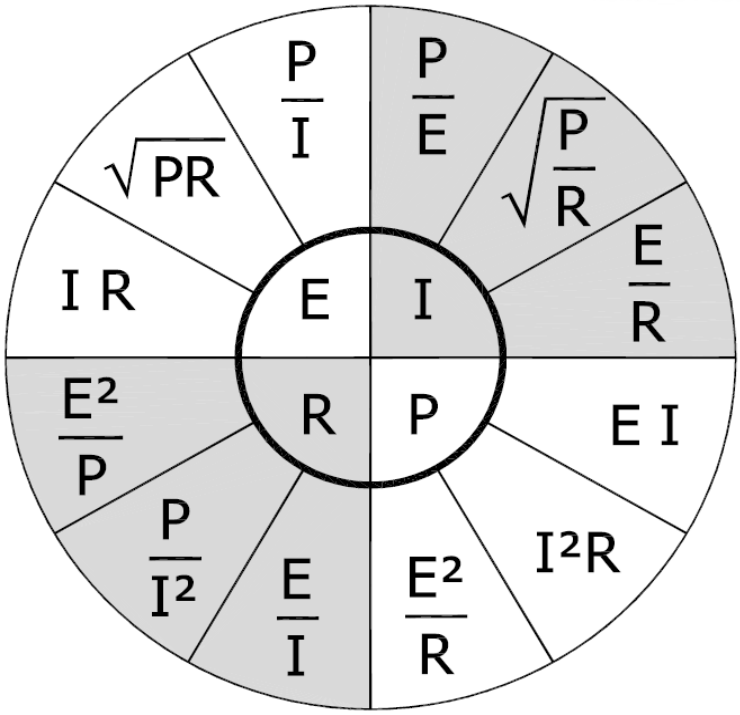

Ohms Law Circle

Scientific Notation to component values

Milli	m= .001 or	1x 10^-3
Micro	µ = .000,001 or	1x 10^-6
Nano	n= .000,000,001 or	1 x 10^-9
Pico	p= .000,000,000,001 or	1 x 10^-12
Fempto	f= .000,000,000,000,001 or	1 x 10^-15

Ohms Law

I=E/R	R=E/I	E=I * R	(Amperes -Volts-Ohms)
P=E * I	P= E^2 /R	I= P/E	(amperes-volts-ohms-watts)

Series connected Resistors

$R = R1 + R2 + R3 + Rx$

Parallel connected Resistors

$$R = \frac{1}{\frac{1}{R1} + \frac{1}{R2} + \frac{1}{R3} + \ldots \frac{1}{Rx}}$$

Series inductors

Total Inductance = $L1 + L2 + L3 + Lx$

Parallel inductors

$$L = \frac{1}{\frac{1}{L1} + \frac{1}{L2} + \frac{1}{L3} + \ldots \frac{1}{Lx}}$$

Capicators in parallel

$C = C1 + C2 + C3 + Cx$

Capacitors in series

$$C = \frac{1}{\frac{1}{C1} + \frac{1}{C2} + \frac{1}{C3} + \ldots \frac{1}{Cx}}$$

Common Q signals

QRB	***How far are you from my station?***
QRK	***What is the readability of my signal?***
QRL	***Are you busy? / Is this frequency in use?***
QRM	***Are you being interfered with?***
QRP	***Shall I decrease power?***
QRV	***Are you ready?***
QTH	***What is you location?***
QTR	***What is the correct time?***
QSK	***Full break in telegraphy***
QRQ	***Send Faster***
QRS	***Send slower***
QRV	***I am ready to receive***
QRZ	***Who is calling me?***
QSL	***Can you acknowledge receipt?***
QSY	***Shall I change to another frequency?***

A complete list of Q signals can be found at http://bclingan.org/mainpage_000012.htm

Effective Radiated Power

Let's take an example with the following characteristics:

Power output from radio = **50 watts**
Feed line loss = **- 4dB**
Duplexer loss = **-2 dB**
Circulator loss = **- 1dB**
Antenna Gain =+ **4 dB**

We calculate the overall ERP as follows:

ERP=Transmitter Power Out = +((-4)+(-2)+(- 1)+(+4)) = 50 - 3 dB or 25 watts

Transmitter Power Measurements

The PEP power output for a transmitter with an observed 30 volt peak envelope voltage (as seen on an oscilloscope) would be 9 watts. To determent the PEP power we take the peak voltage and multiply it by >707 to get the Peak RMS voltage then using the Peak RMS voltage we calculate power using the equation P(watts) = V(RMS)² / R (load)

PEP (watts) = [V(peak) x .707]² / Load Resistance

PEP (watts) = [V(peak) x .707]² / 50 = (21.2)²/ 50 = 449 / 50 = 9

Amplifier efficiency

Amplifier efficiency is the ratio of power divided by power input times 100%.

Efficiency = P(out) / P(input) x 100

A typical 1500 Watt PEP class B amplifier will require 2500 watts of DC input power (assume 60% efficiency). A typical class A amplifier will be typically 25 to 35% efficient.

P(input) = P(output) / Efficiently = 1500 Watts/.60 = 2500Watts

Return loss / VSWR/ mismatch loss / Reflection Coefficient comparison

Return Loss (dB)	VSWR	Reflection Coef-ficient	Mismatch Loss (dB)	Return Loss (dB)	VSWR	Reflection Coefficient	Mismatch Loss (dB)
1	17.39	0.89	6.87	21	1.20	0.09	0.03
2	8.72	0.79	4.33	22	1.17	0.08	0.03
3	5.85	0.71	3.02	23	1.15	0.07	0.02
4	4.42	0.63	2.20	24	1.13	0.06	0.02
5	3.57	0.56	1.65	25	1.12	0.06	0.01
6	3.01	0.50	1.26	26	1.11	0.05	0.01
7	2.61	0.45	0.97	27	1.09	0.04	0.01
8	2.32	0.40	0.75	28	1.08	0.04	0.01
9	2.10	0.35	0.58	29	1.07	0.04	0.01
10	1.92	0.32	0.46	30	1.07	0.03	0.00
11	1.78	0.28	0.36	31	1.06	0.03	0.00
12	1.67	0.25	0.28	32	1.05	0.03	0.00
13	1.58	0.22	0.22	33	1.05	0.02	0.00
14	1.50	0.20	0.18	34	1.04	0.02	0.00
15	1.43	0.18	0.14	35	1.04	0.02	0.00
16	1.38	0.16	0.11	36	1.03	0.02	0.00
17	1.33	0.14	0.09	37	1.03	0.01	0.00
18	1.29	0.13	0.07	38	1.03	0.01	0.00
19	1.25	0.11	0.06	39	1.02	0.01	0.00
20	1.22	0.10	0.04	40	1.02	0.01	0.00

The Smith Chart

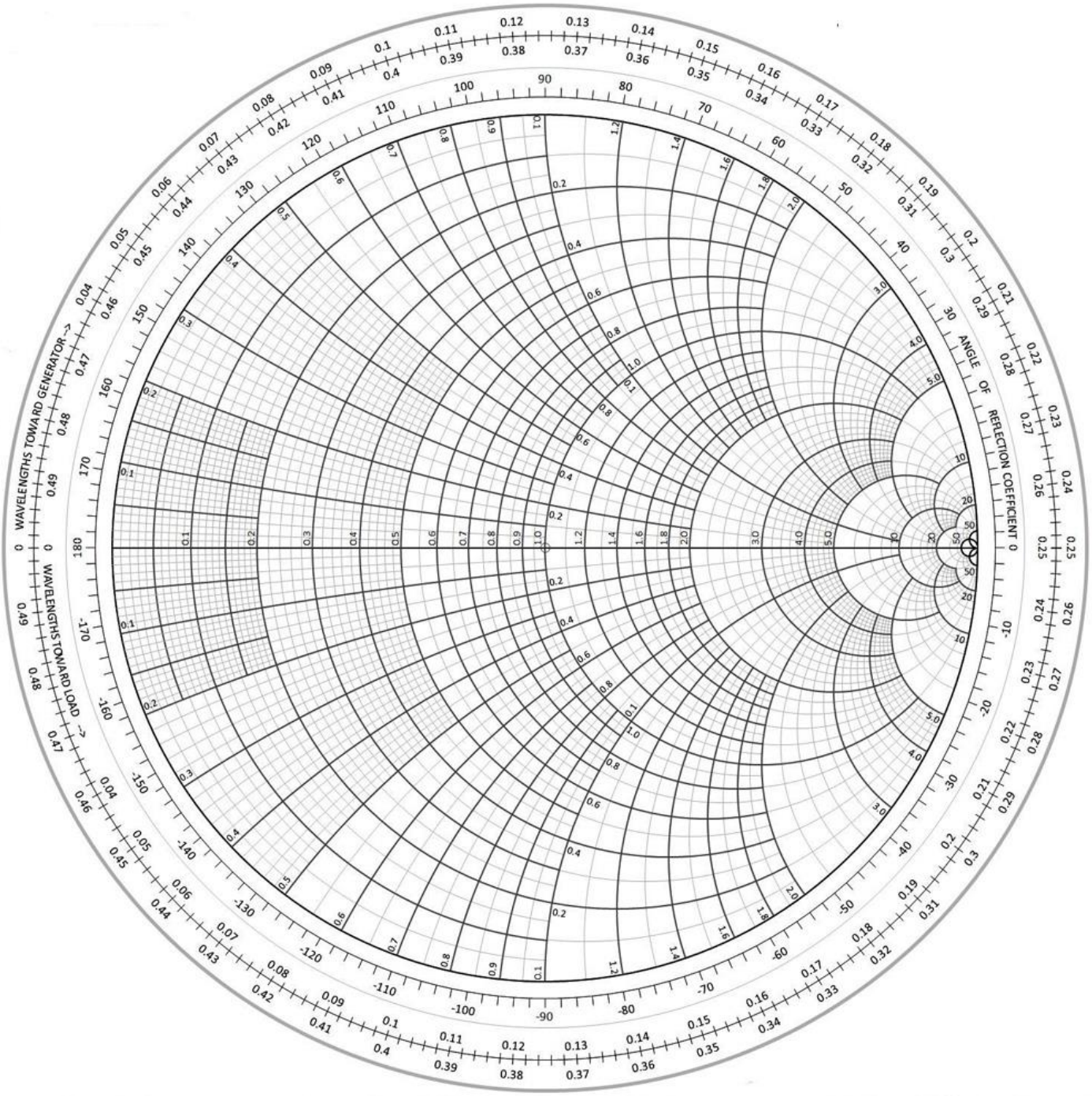